Name: _____

Sheet 3

Cheap or Expensive?

A) Identify and check the cheapest item in each set.

1)

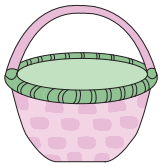
$11.75

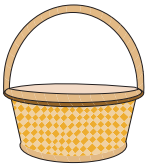
$12.80

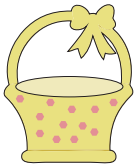
$14.65

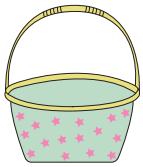
$11.95

2)

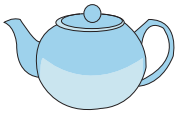
$29.90

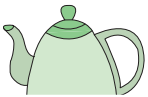

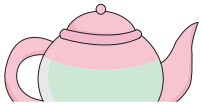

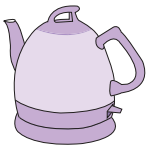
$20.85

3)

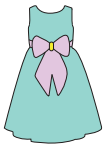
$57.15

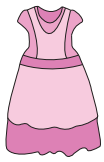
$59.20

B) Identify and che

1)

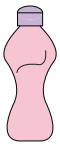
$8.95

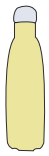
$9.90

2)

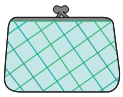
$19.55

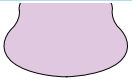
$19.70

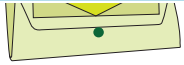
$19.90

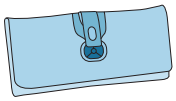
$19.85

3)

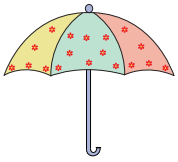
$30.90

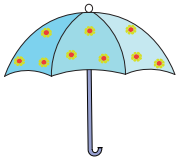
$34.55

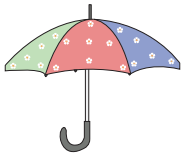
$32.25

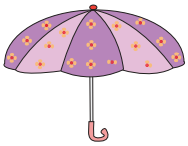
$33.45

PREVIEW

Gain complete access to the largest collection of worksheets in all subjects!

Members, please log in to download this worksheet.

Not a member? Please sign up to gain complete access.

www.mathworksheets4kids.com

Name: _____

Answer key

Sheet 3

Cheap or Expensive?

A) Identify and check the cheapest item in each set.

1)

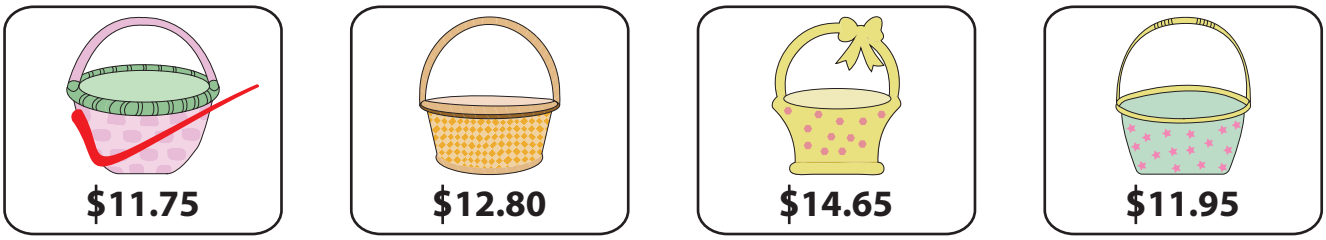

2)

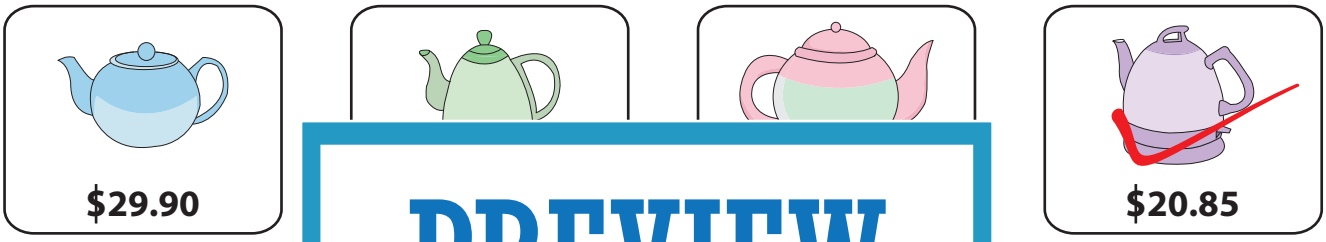

3)

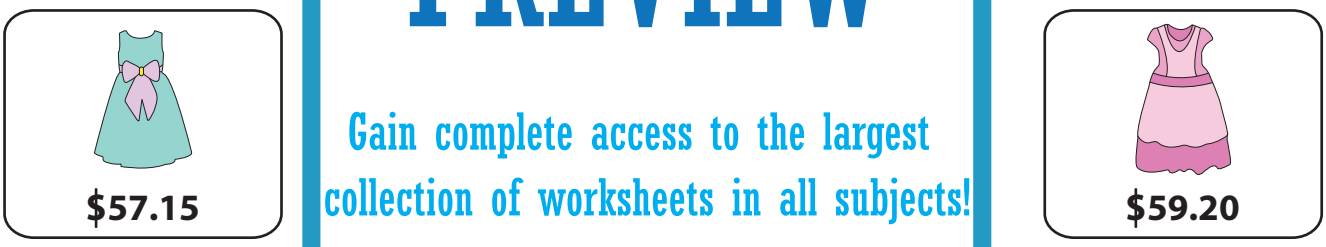

B) Identify and che

1)

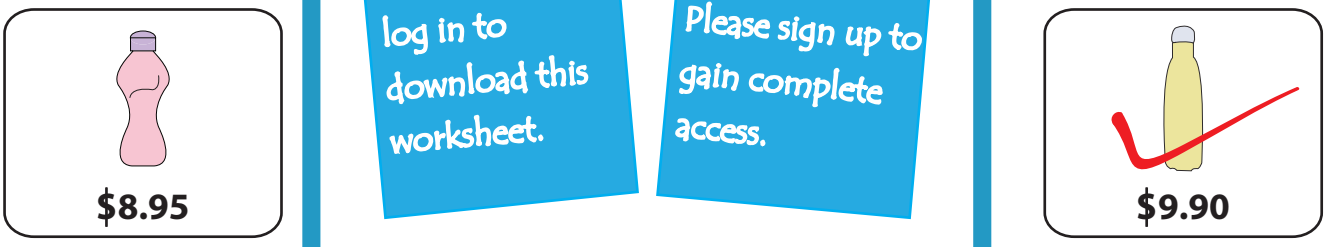

2)

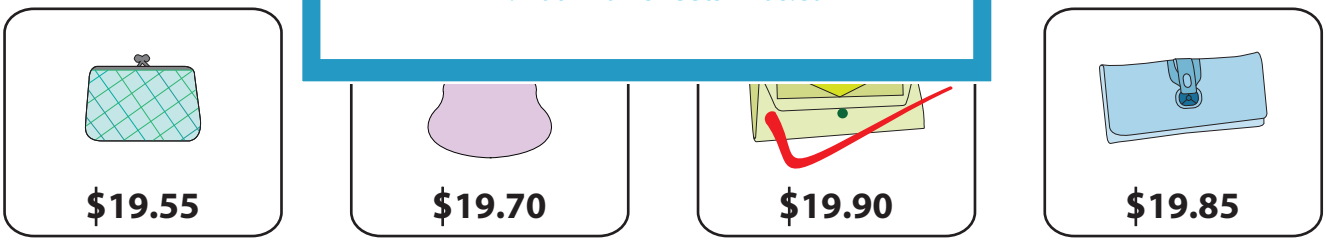

3)

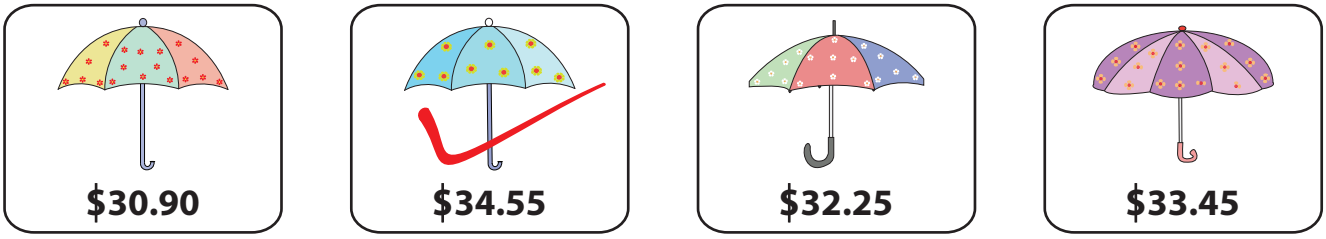

PREVIEW

Gain complete access to the largest collection of worksheets in all subjects!

Members, please log in to download this worksheet.

Not a member? Please sign up to gain complete access.

www.mathworksheets4kids.com