Name: _____

Who has More?

Sheet 1

How much money does each child have in her/his pouch? Use < or > symbols to figure out who has more?

1)

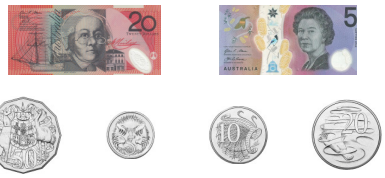

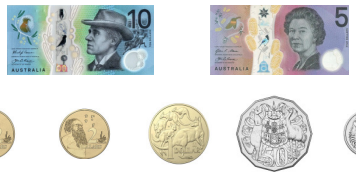

Sharon has $ _____

_____

Jane has $ _____

2)

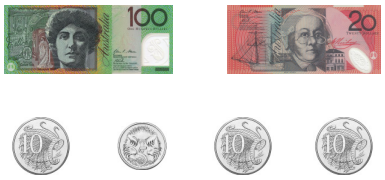

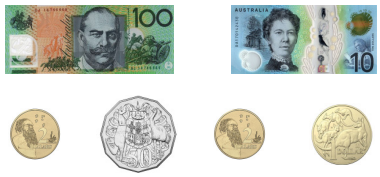

Irene has $ _____

_____

Ruth has $ _____

3)

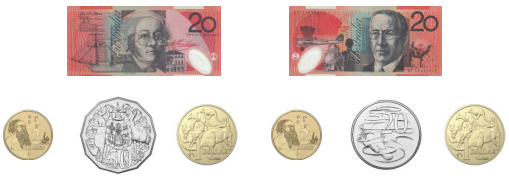

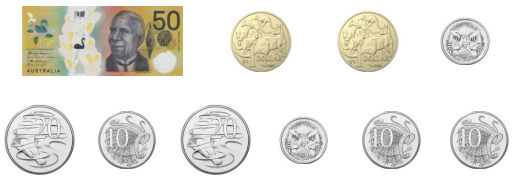

Zack has $ _____

_____

John has $ _____

4)

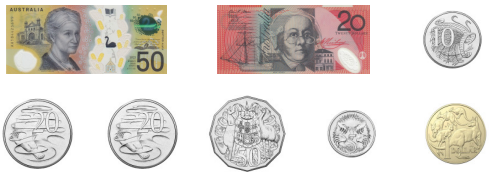

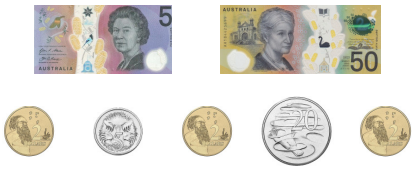

Lucy has $ _____

_____

Henry has $ _____

5)

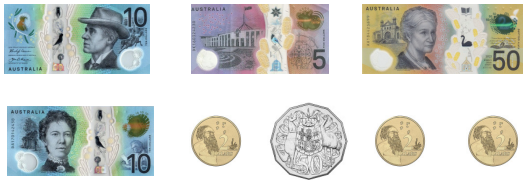

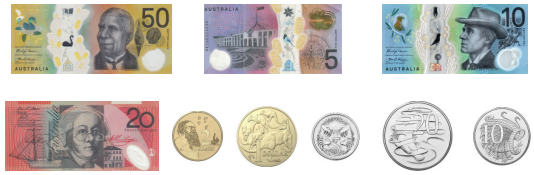

Jenna has $ _____

_____

Carol has $ _____

Name: _____

Answer key

Who has More?

Sheet 1

How much money does each child have in her/his pouch? Use < or > symbols to figure out who has more?

1)

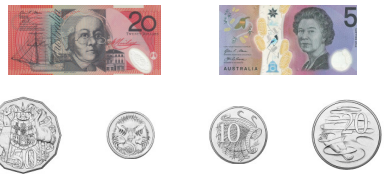

Sharon has $ 25.85

>

Sharon

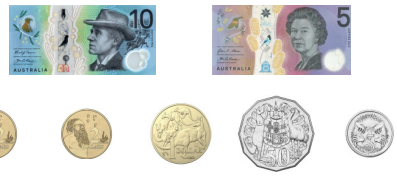

Jane has $ 20.55

2)

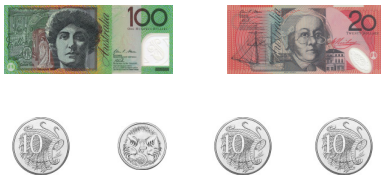

Irene has $ 120.35

>

Irene

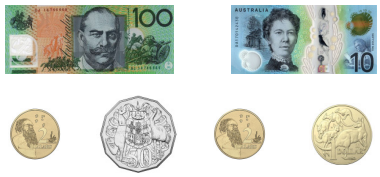

Ruth has $ 115.50

3)

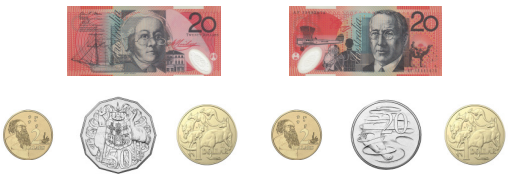

Zack has $ 46.70

<

John

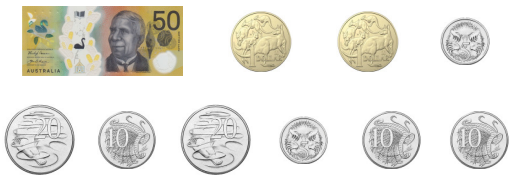

John has $ 52.80

4)

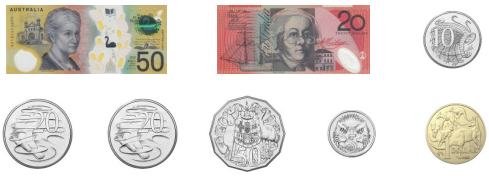

Lucy has $ 72.05

>

Lucy

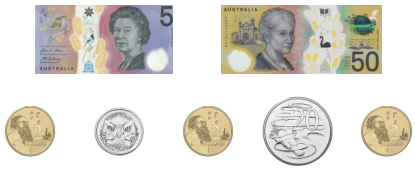

Henry has $ 61.25

5)

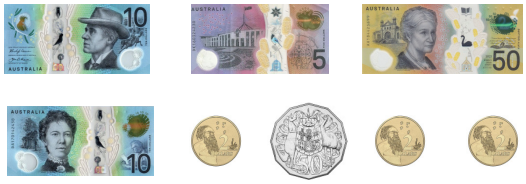

Jenna has $ 81.50

<

Carol

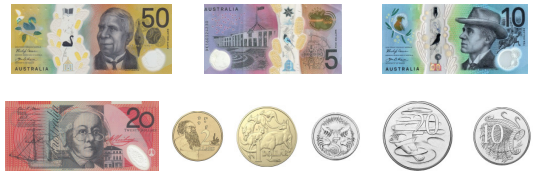

Carol has $ 88.35