Name : _____

Comparing Coins

Sheet 2

Count the coins in each pouch. Use <, > or = symbols to compare the money.

1) 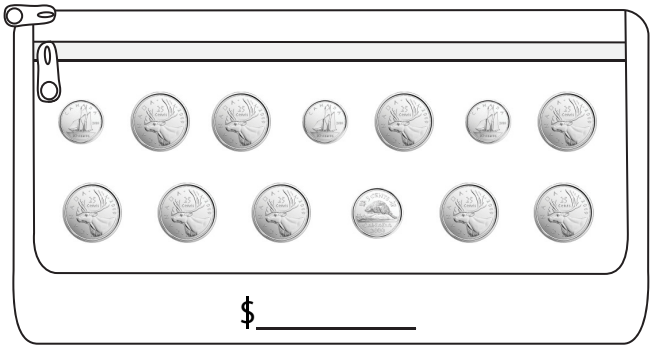 ◯ 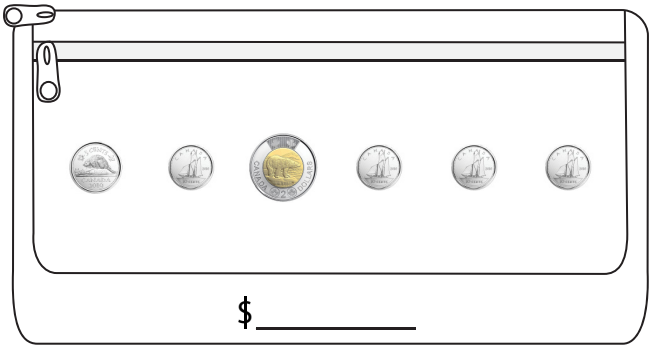

$ _____ $ _____

2) 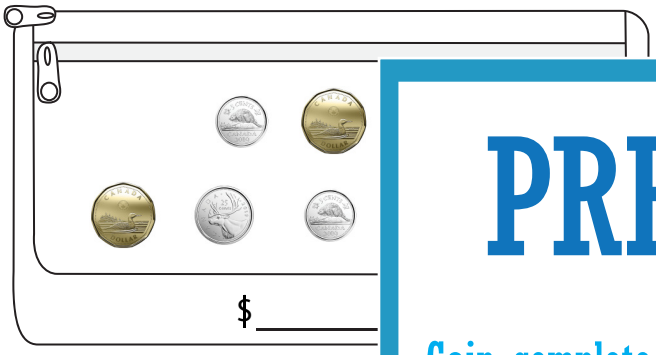 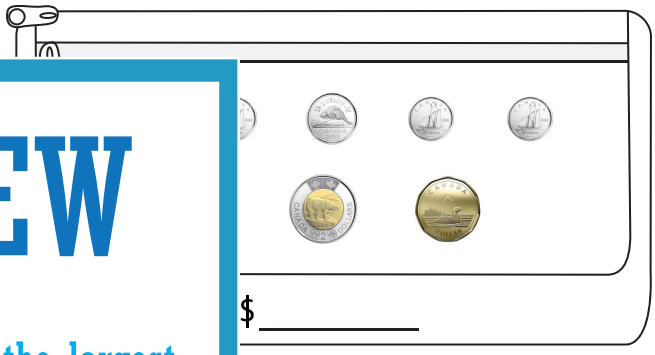

$ _____ $ _____

3) 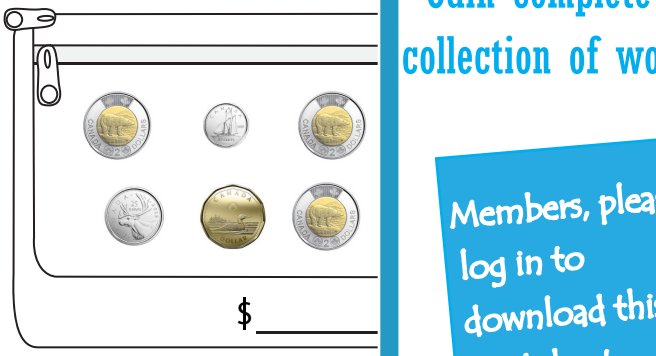 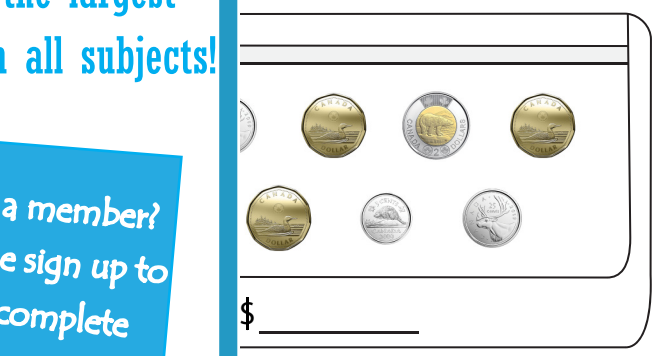

$ _____ $ _____

4) 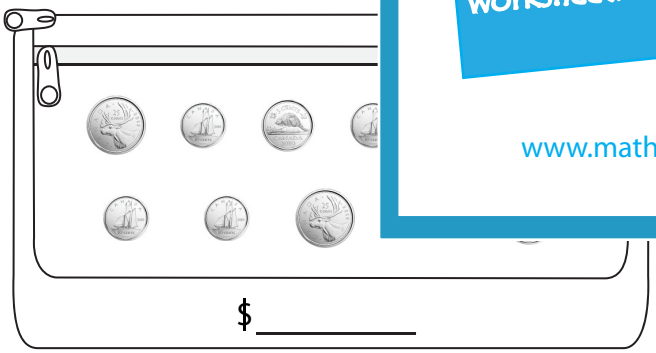 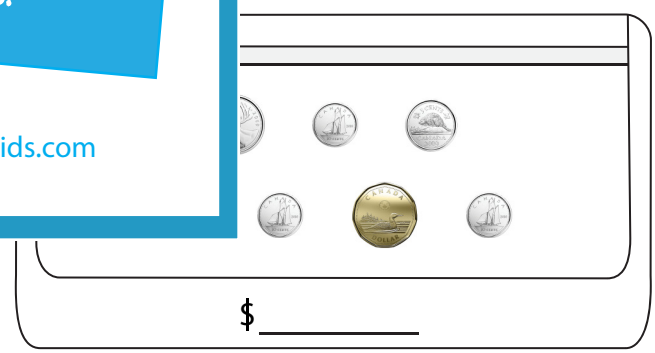

$ _____ $ _____

5) 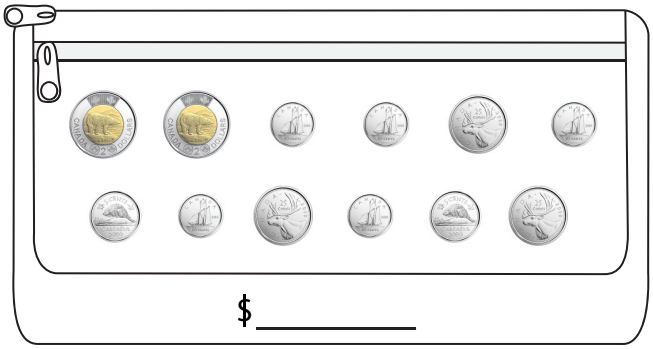 ◯ 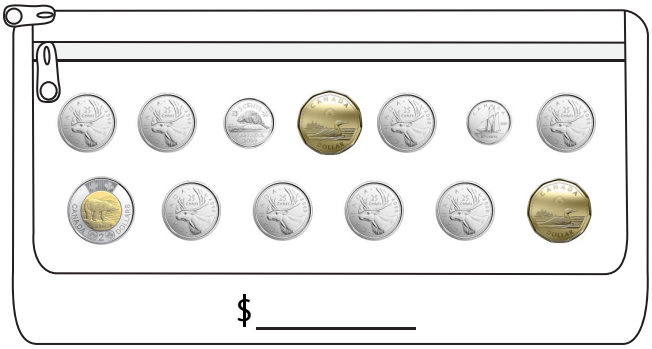

$ _____ $ _____

PREVIEW

Gain complete access to the largest collection of worksheets in all subjects!

Members, please log in to download this worksheet.

Not a member? Please sign up to gain complete access.

www.mathworksheets4kids.com

Name : _____

Answer key

Comparing Coins

Sheet 2

Count the coins in each pouch. Use <, > or = symbols to compare the money.

1) 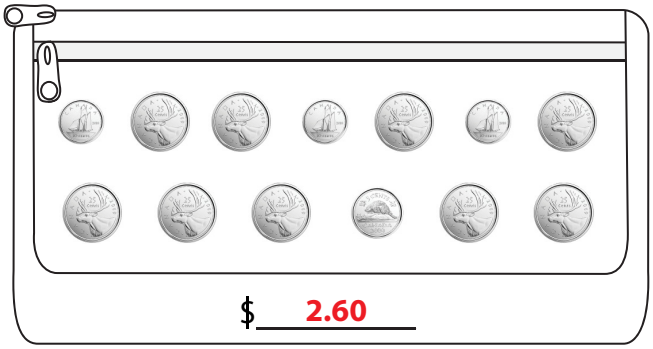

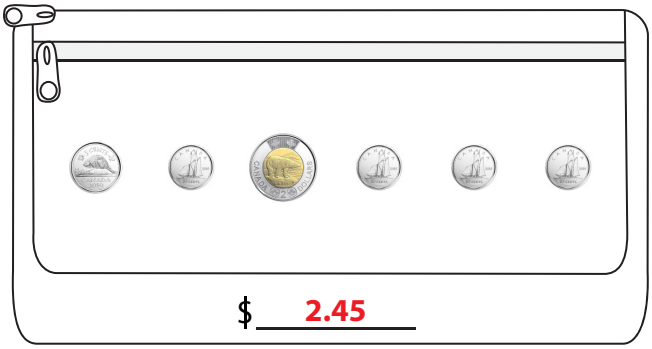

$ 2.60

>

$ 2.45

2) 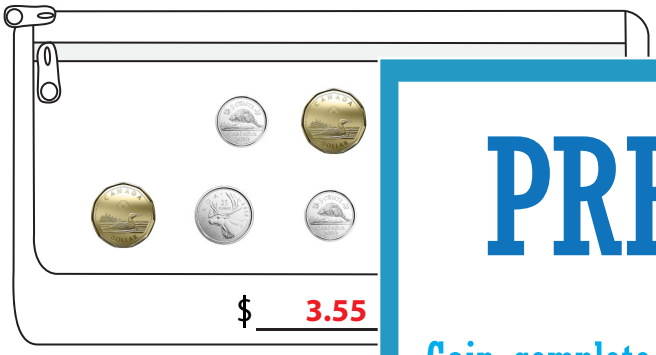

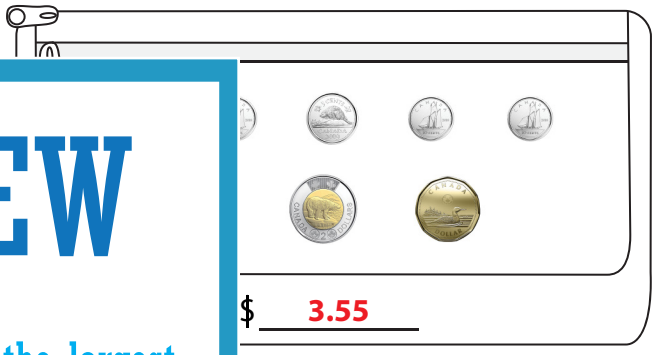

$ 3.55

$ 3.55

3) 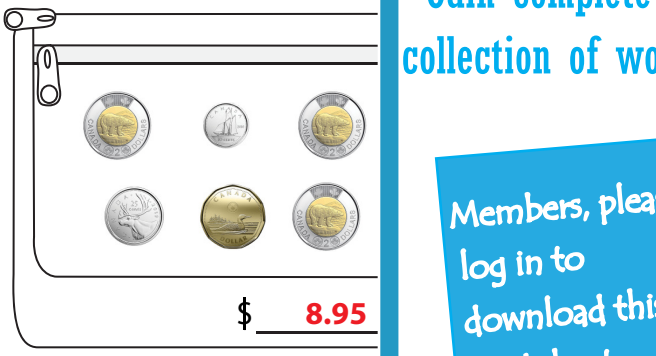

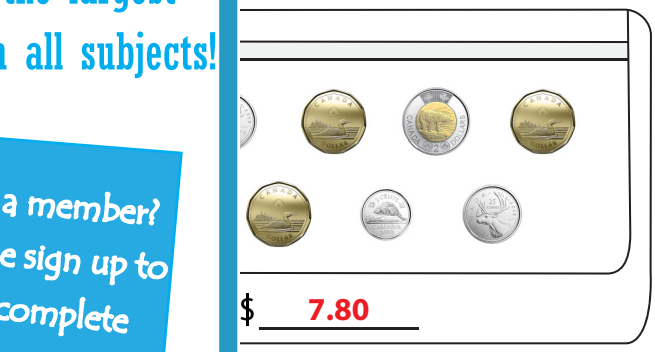

$ 8.95

$ 7.80

4) 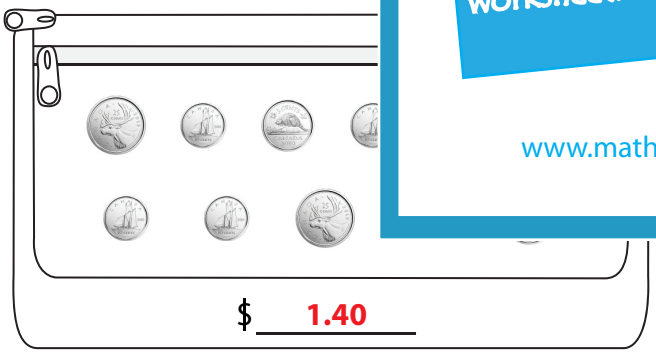

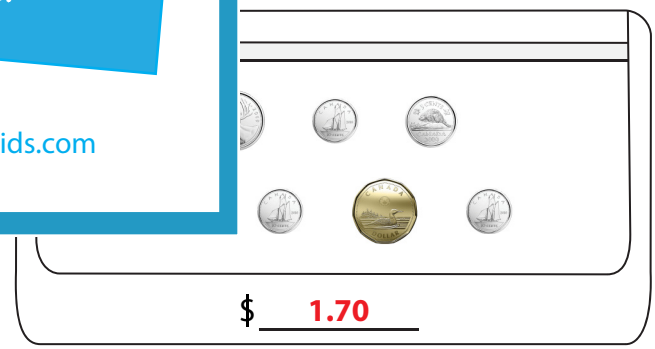

$ 1.40

$ 1.70

5) 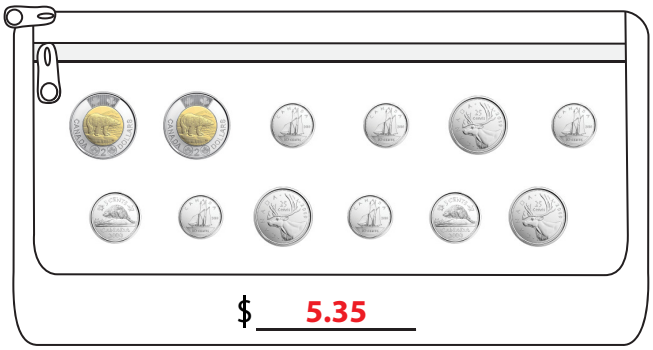

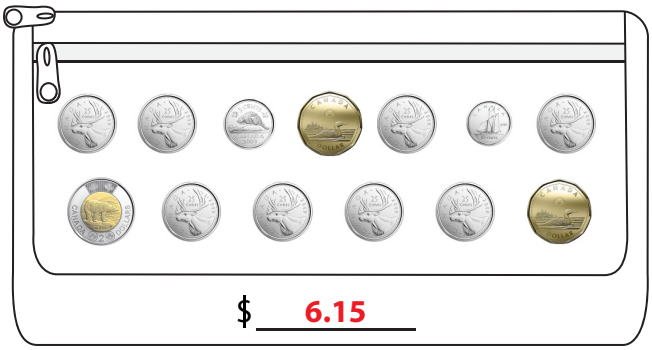

$ 5.35

<

$ 6.15

PREVIEW

Gain complete access to the largest collection of worksheets in all subjects!

Members, please log in to download this worksheet.

Not a member? Please sign up to gain complete access.

www.mathworksheets4kids.com