Name : _____

Cheap or Expensive?

Sheet 3

A) Identify and check the cheapest item in each set.

1)

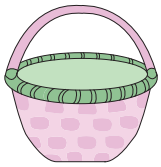
£15.64

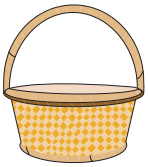
£19.57

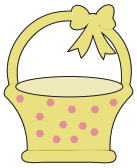
£18.25

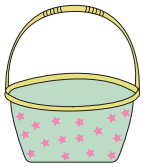
£16.72

2)

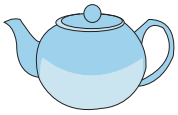
£24.88

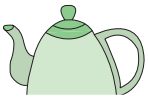

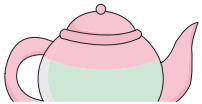

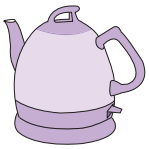
£20.26

3)

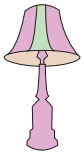
£42.63

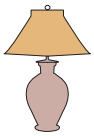
£41.27

B) Identify and che

1)

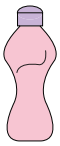
£6.26

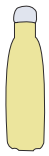
£8.04

2)

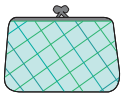
£14.93

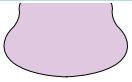
£15.05

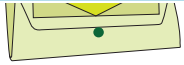
£16.34

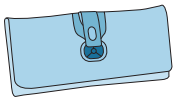
£12.99

3)

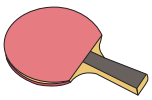
£35.28

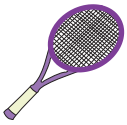
£37.71

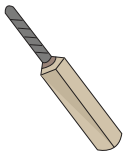
£37.40

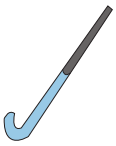
£30.65

PREVIEW

Gain complete access to the largest collection of worksheets in all subjects!

Members, please log in to download this worksheet.

Not a member? Please sign up to gain complete access.

www.mathworksheets4kids.com

Name : _____

Answer key

Cheap or Expensive?

Sheet 3

A) Identify and check the cheapest item in each set.

1)

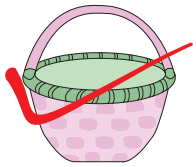
£15.64

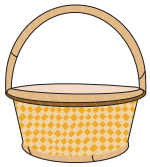
£19.57

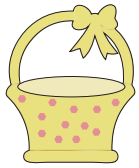
£18.25

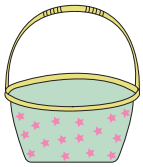
£16.72

2)

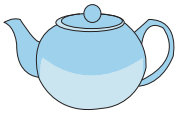
£24.88

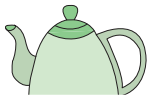

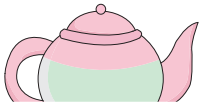

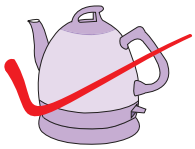
£20.26

3)

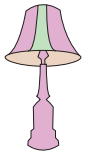
£42.63

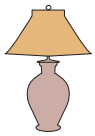
£41.27

B) Identify and che

1)

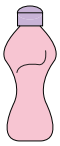
£6.26

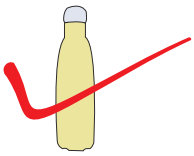
£8.04

2)

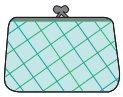
£14.93

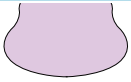
£15.05

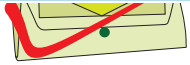
£16.34

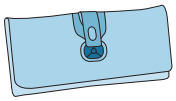
£12.99

3)

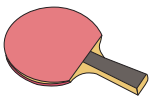
£35.28

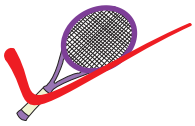
£37.71

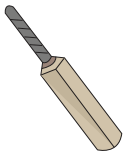
£37.40

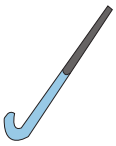
£30.65

PREVIEW

Gain complete access to the largest collection of worksheets in all subjects!

Members, please log in to download this worksheet.

Not a member? Please sign up to gain complete access.

www.mathworksheets4kids.com