Name: _____

Comparing Coins

Sheet 3

Count the coins in each pouch. Use <, > or = symbols to compare the money.

1)

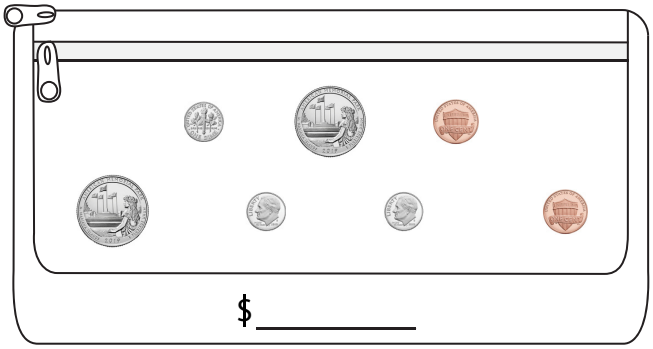

$ _____

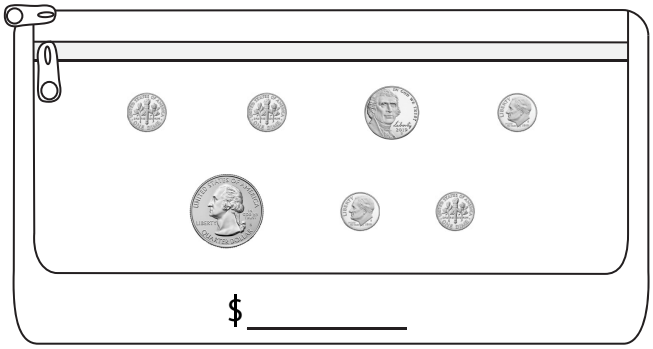

$ _____

2)

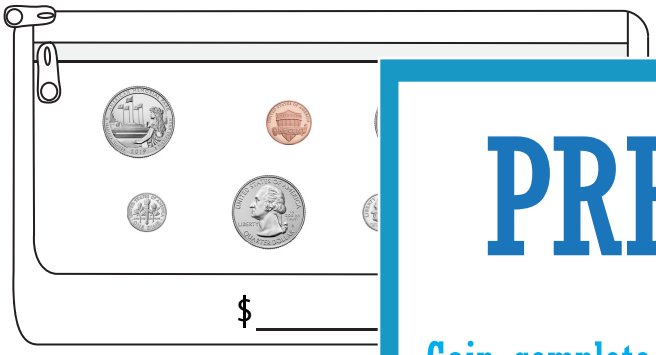

$ _____

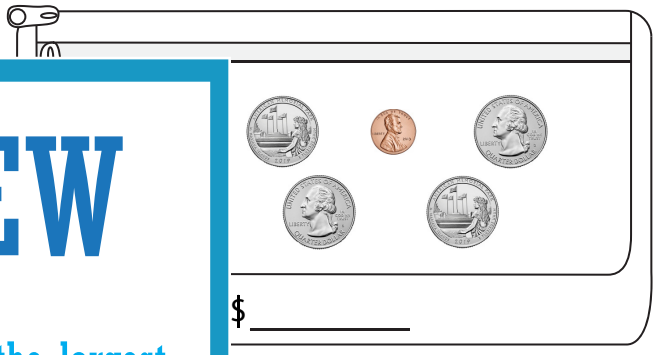

$ _____

3)

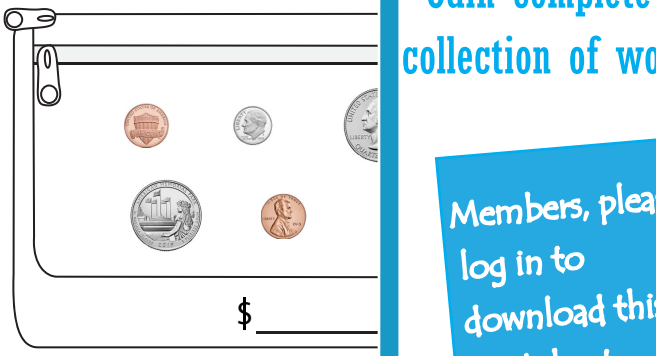

$ _____

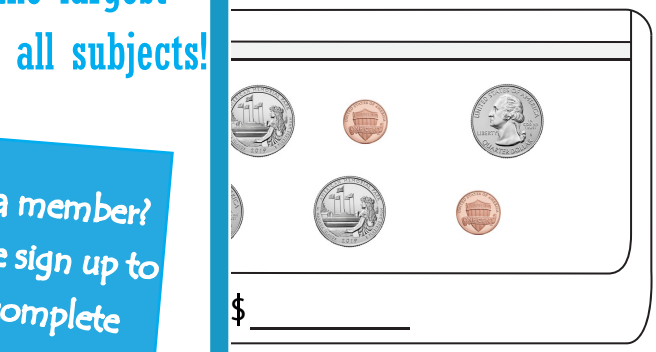

$ _____

4)

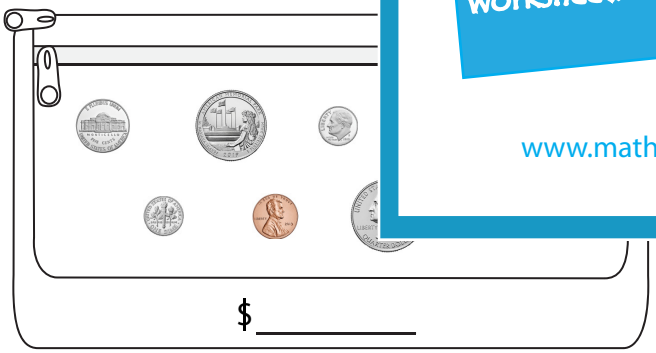

$ _____

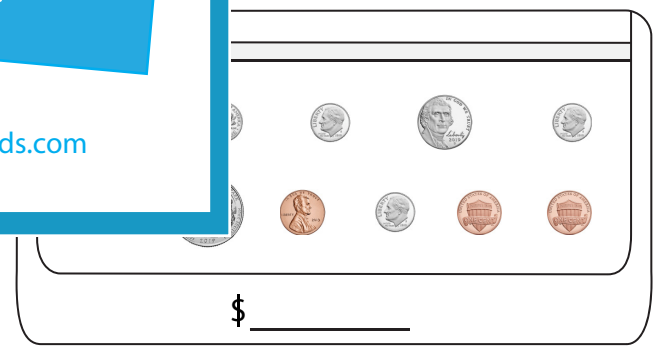

$ _____

5)

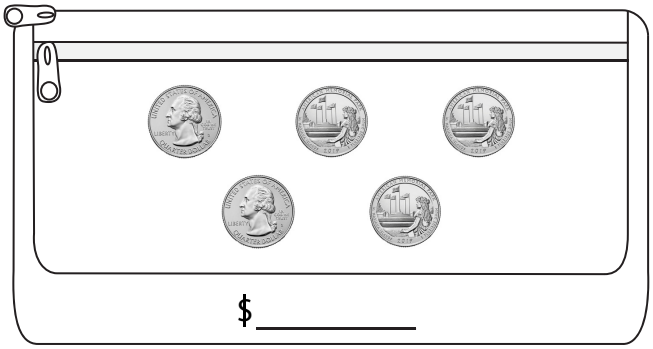

$ _____

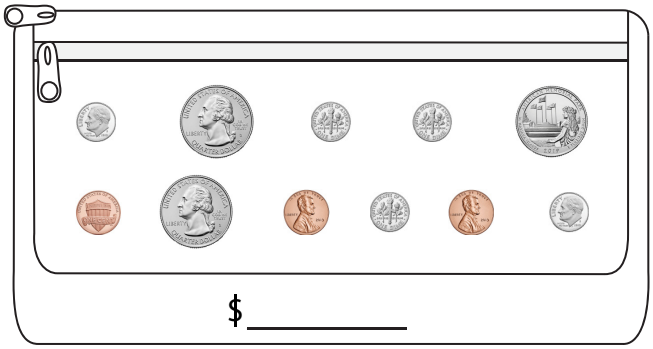

$ _____

PREVIEW

Gain complete access to the largest collection of worksheets in all subjects!

Members, please log in to download this worksheet.

Not a member? Please sign up to gain complete access.

www.mathworksheets4kids.com

Name: _____

Answer Key

Comparing Coins

Sheet 3

Count the coins in each pouch. Use <, > or = symbols to compare the money.

1) 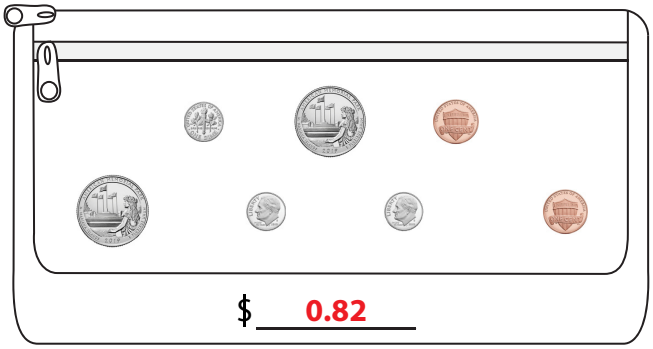

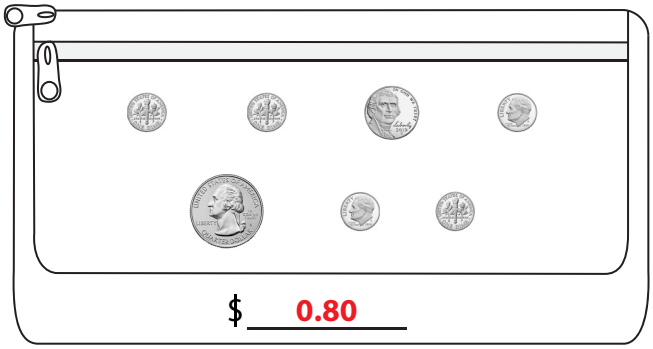

$ 0.82

>

$ 0.80

2) 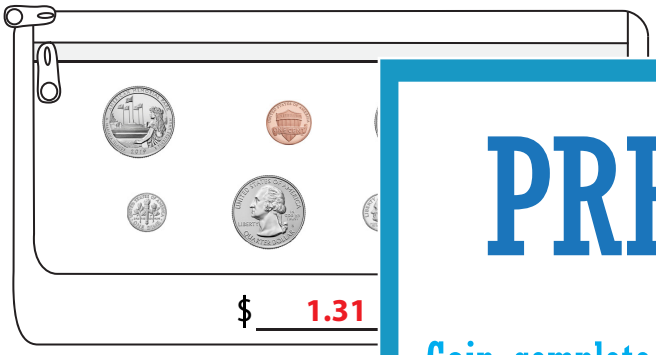

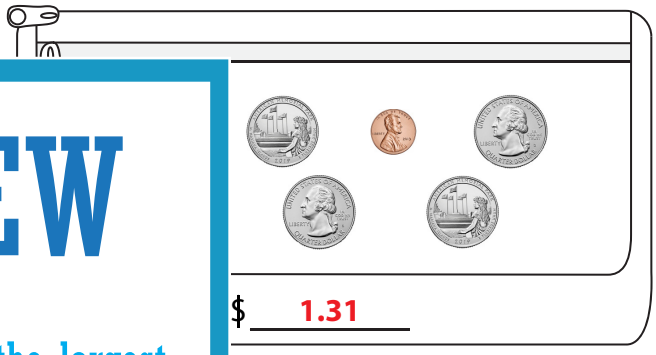

$ 1.31

$ 1.31

3) 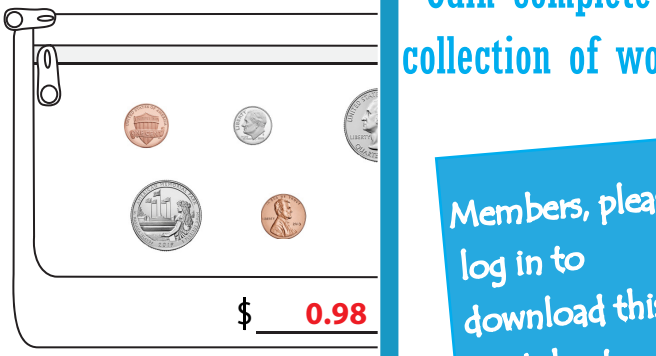

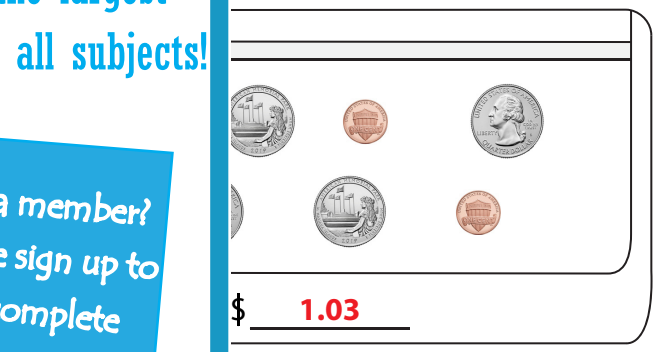

$ 0.98

$ 1.03

4) 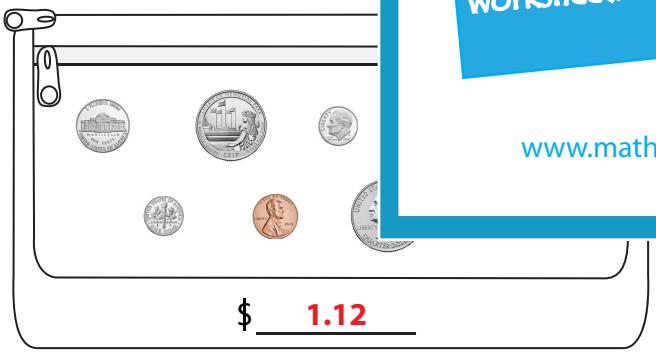

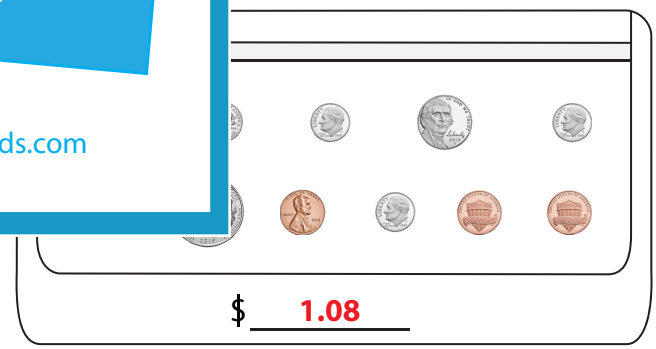

$ 1.12

$ 1.08

5) 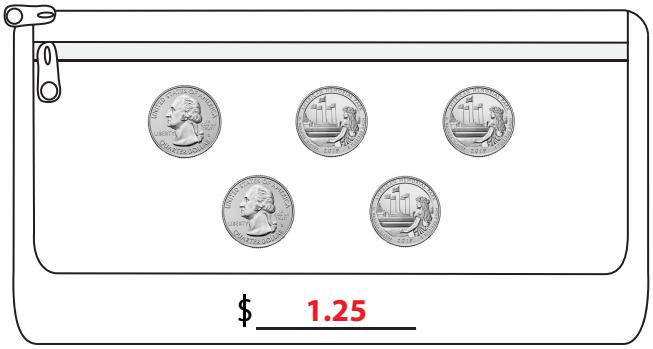

$ 1.25

<

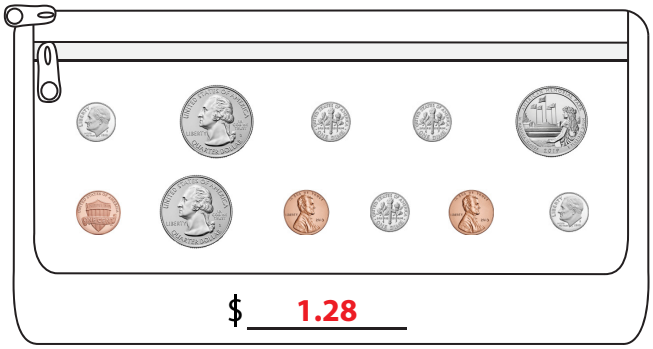

$ 1.28

PREVIEW

Gain complete access to the largest collection of worksheets in all subjects!

Members, please log in to download this worksheet.

Not a member? Please sign up to gain complete access.

www.mathworksheets4kids.com