Name : _____ Score : _____

Buying Items

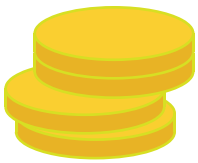

Coins: S1

Use fewest number of coins to buy each item.

	Items	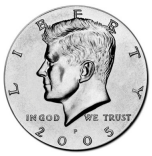	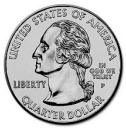	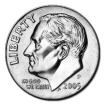	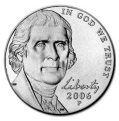	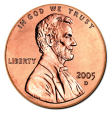
1)	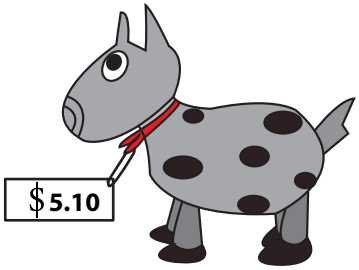					
2)	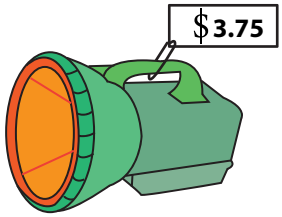					
3)	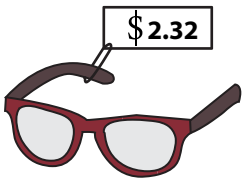					
4)	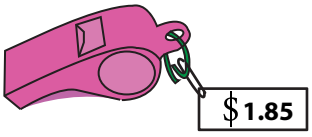					
5)	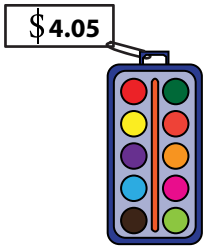					

Name : _____ Score : _____

Answer key

Buying Items

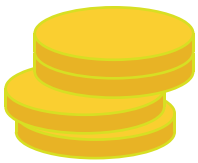

Coins: S1

Use fewest number of coins to buy each item.

	Items	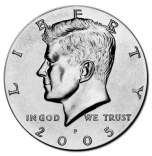	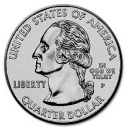	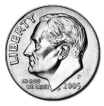	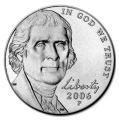	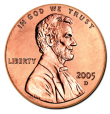
1)	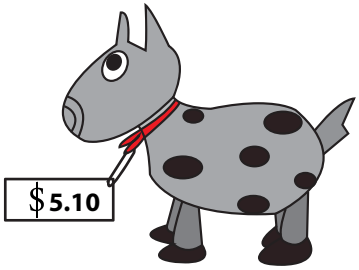	10		1		
2)	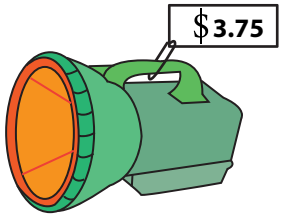	7	1			
3)	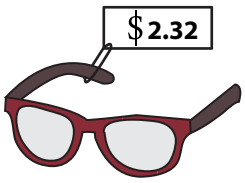	4	1		1	2
4)	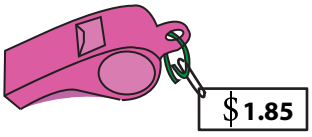	3	1	1		
5)	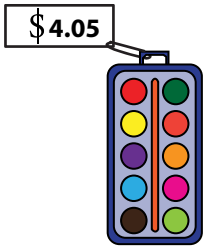	8			1	