Name : _____ Score : _____

# Buying Items

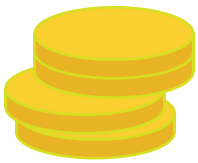

Coins: S2

Use fewest number of coins to buy each item.

| Items | 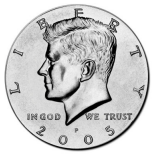 | 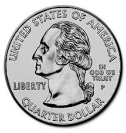 | 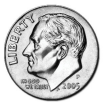 | 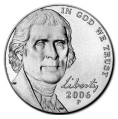 | 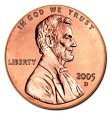 |
|---|---|---|---|---|---|
| 1) 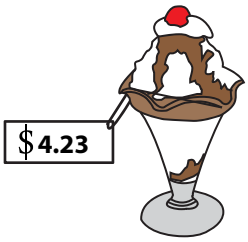  | | | | | |
| 2) 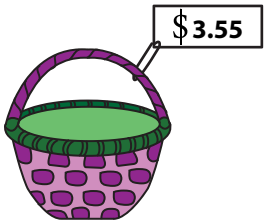  | | | | | |
| 3) 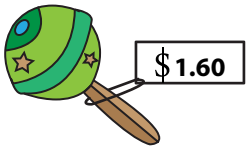  | | | | | |
| 4) 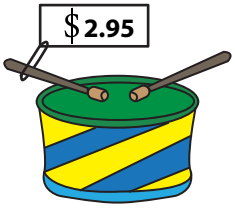  | | | | | |
| 5) 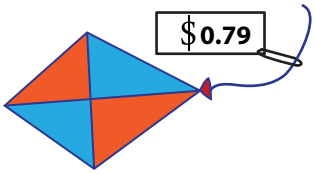  | | | | | |

PREVIEW

Access the largest collection of worksheets for just $19.95 per year!

Members, please log in to download this worksheet.

Log in

Not a member? Please sign up to gain complete access.

Sign up

www.mathworksheets4kids.com

Name : _____ Score : _____

**Answer key**

# Buying Items

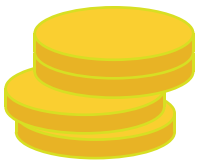

Coins: S2

Use fewest number of coins to buy each item.

| | Items | 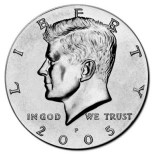 | 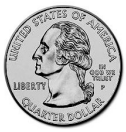 | 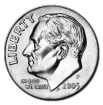 | 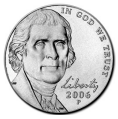 | 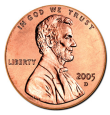 |
|---|---|---|---|---|---|---|
| 1) | 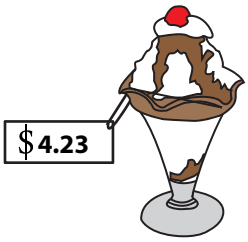  | | | | | 3 |
| 2) | 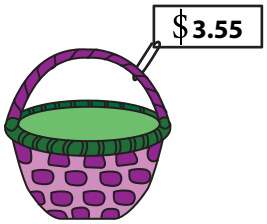  | | | | 1 | |
| 3) | 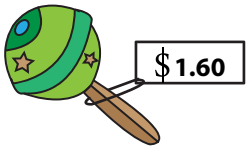  | | | | | |
| 4) | 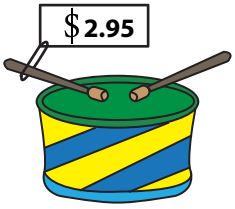  | 5 | 1 | 2 | | |
| 5) | 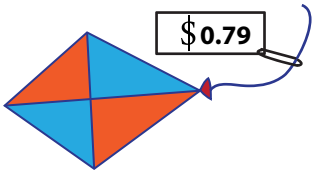  | 1 | 1 | | | 4 |


PREVIEW

Access the largest collection of worksheets for just **$19.95** per year!

Members, please log in to download this worksheet.

Log in

Not a member? Please sign up to gain complete access.

Sign up

www.mathworksheets4kids.com