Name : _____

Sheet 3

Buying with Notes and Coins

Buy each item using as few notes and coins as possible.

1) 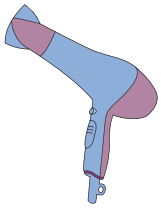

$35.30

2) 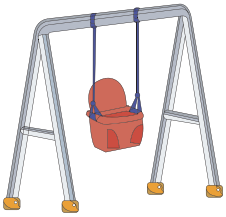

$167.60

3) 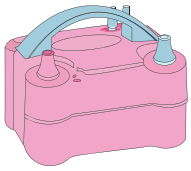

$46.55

4) 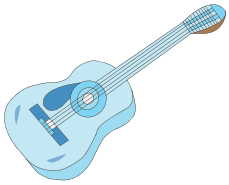

$76.40

5) 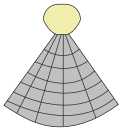

$31.35

PREVIEW

Gain complete access to the largest collection of worksheets in all subjects!

Members, please log in to download this worksheet.

Not a member? Please sign up to gain complete access.

www.mathworksheets4kids.com