Name : _____

Figure out the Change!

Sheet 1

1) Rachel has 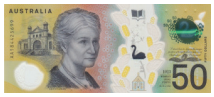 . She buys a 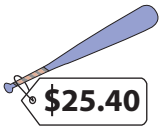

and a 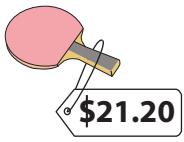

. How much change does she get?

_____

2) Mary has 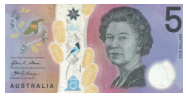 . She buys a 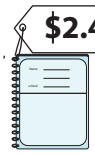

and a 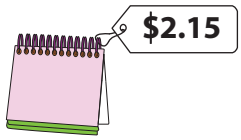

. What is her change?

_____

3) Roy has 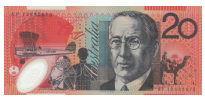 . He buys a 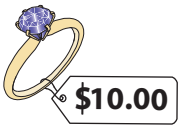

and an 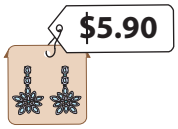

. What is his change?

_____

4) Jack has 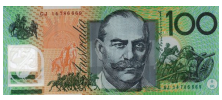 . He buys a 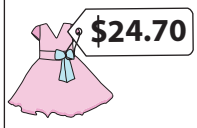

, a 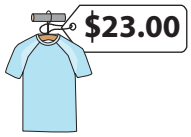

and a 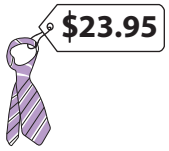

.

How much change does he get?

_____

5) Eric has 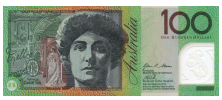 . He buys a 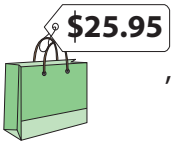

, a 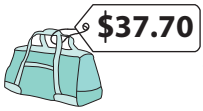

and a 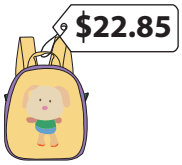

.

How much change does he get?

_____

6) Ruth has 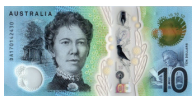 . She buys a 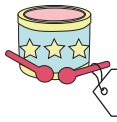

and a 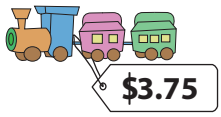

. What is her change?

_____

7) Ascot went to a pet store and bought a dog bed for $36.25 and a collar for $7.20. If he handed a fifty-dollar note to the cashier, how much money did Ascot receive in change?

_____

8) Paul has $20.00 in his wallet. He buys a keyboard for $12.00 and a mouse for $6.30 at an electronics store. How much money is left with him?

_____