Name : _____

Making Change

Sheet 1

Count the coins and write the change for each purchase.

1)	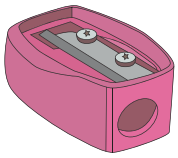 55c	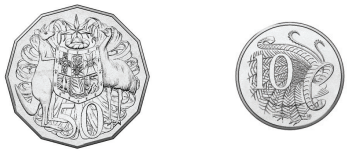	_____ c
2)	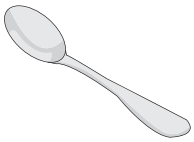 90c	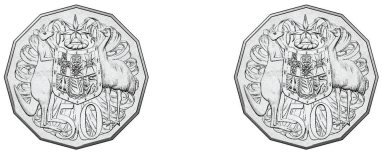	_____ c
3)	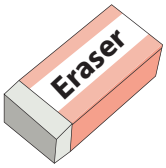 30c	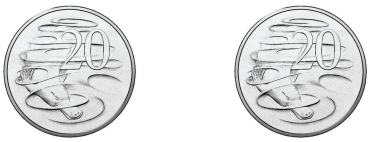	_____ c
4)	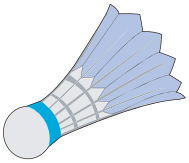 95c	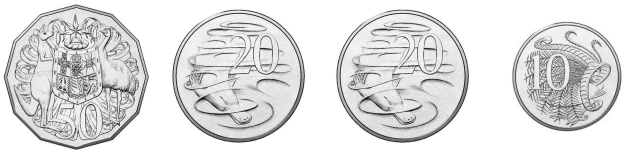	_____ c
5)	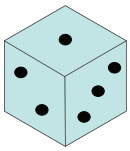 80c	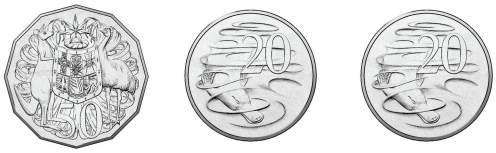	_____ c
6)	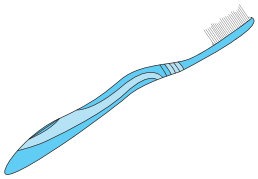 70c	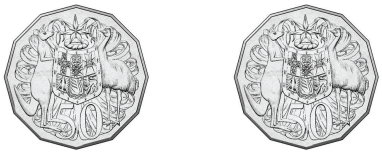	_____ c
7)	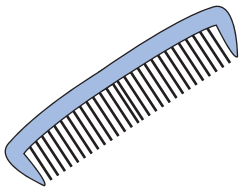 45c	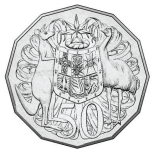	_____ c

Name : _____

Answer key

Making Change

Sheet 1

Count the coins and write the change for each purchase.

1)	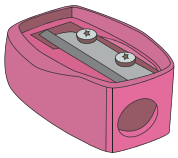 55c	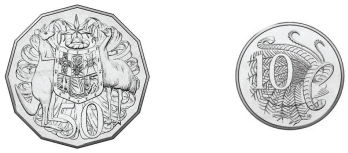	5 c
2)	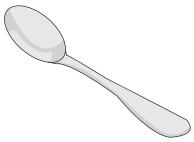 90c	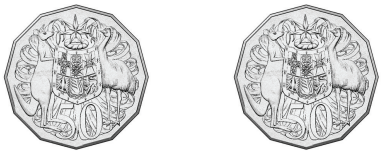	10 c
3)	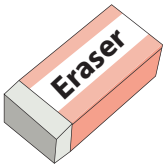 30c	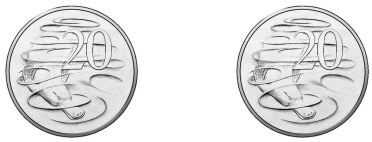	10 c
4)	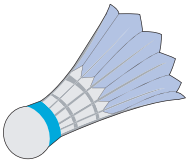 95c	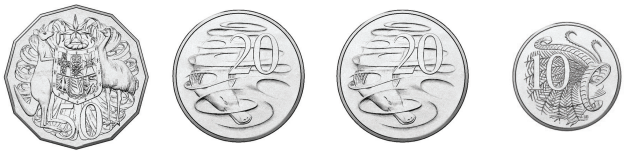	5 c
5)	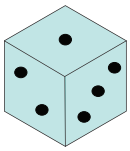 80c	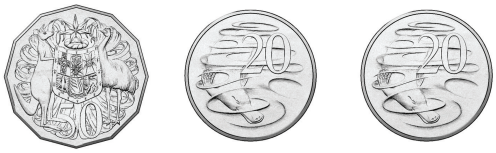	10 c
6)	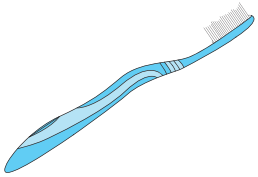 70c	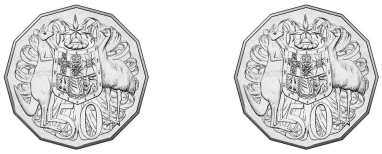	30 c
7)	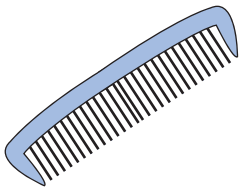 45c	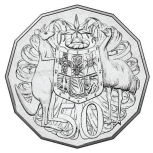	5 c