Name : _____

Sheet 1

What's Left?

Subtract the price of each item from the amount and write what's left.

	Amount		Price of the item		What's left?
1)	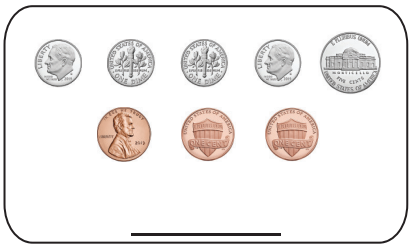 _____	–	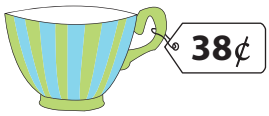	=	_____
2)	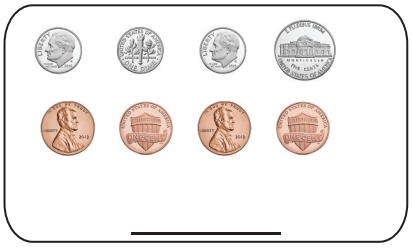 _____	–	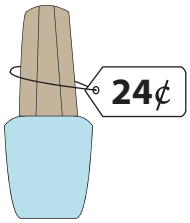	=	_____
3)	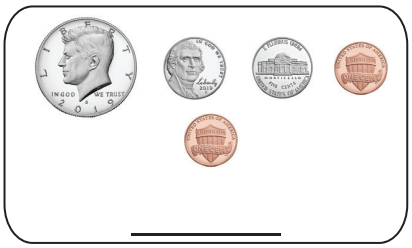 _____	–	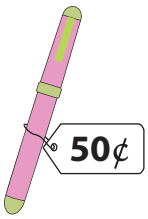	=	_____
4)	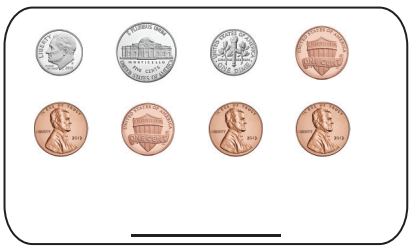 _____	–	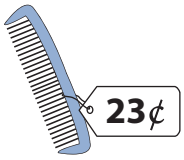	=	_____
5)	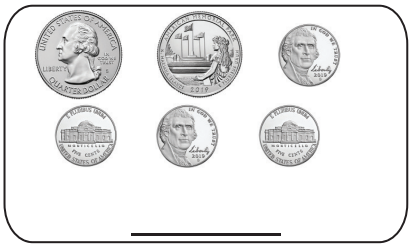 _____	–	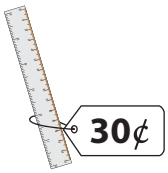	=	_____
6)	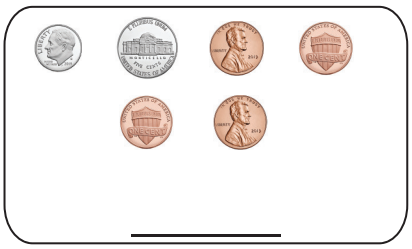 _____	–	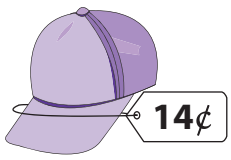	=	_____

Name : _____

Answer key

What's Left?

Sheet 1

Subtract the price of each item from the amount and write what's left.

	Amount		Price of the item		What's left?
1)	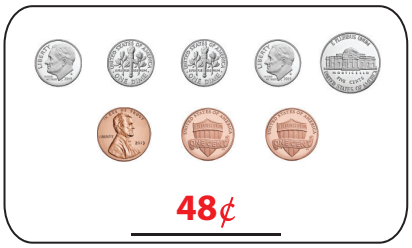 48¢	–	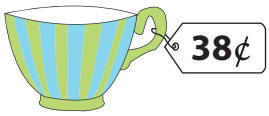 38¢	=	10¢
2)	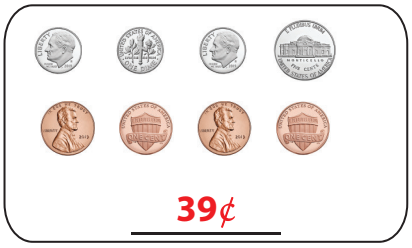 39¢	–	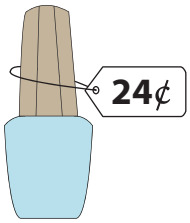 24¢	=	15¢
3)	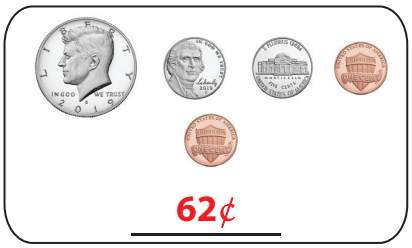 62¢	–	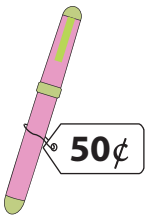 50¢	=	12¢
4)	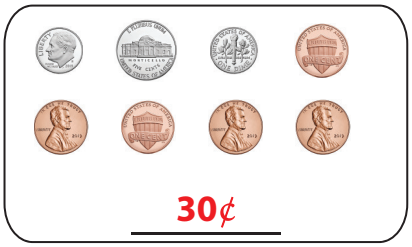 30¢	–	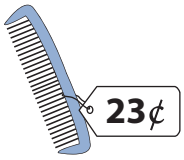 23¢	=	7¢
5)	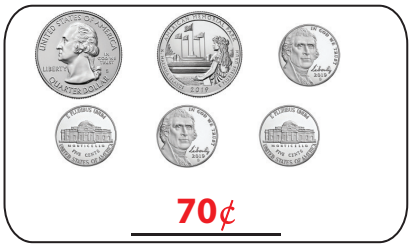 70¢	–	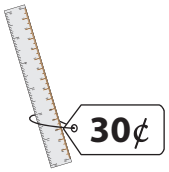 30¢	=	40¢
6)	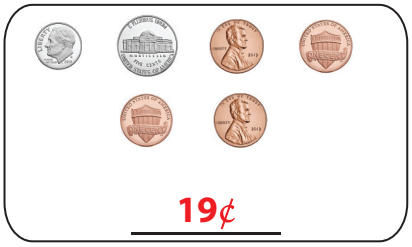 19¢	–	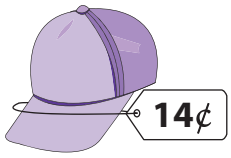 14¢	=	5¢