Name : _____

Sheet 1

Making the Right Choice

Store 1 and Store 2 offer same products at different prices. Compare the price and figure out how much Susan saved or lost.

Store 1	Store 2
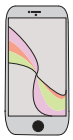 $69.99 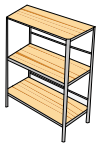 $28.75 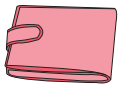 $8.46 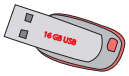 $5.00	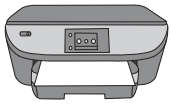 $42.98 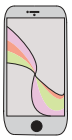 $69.91 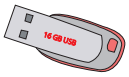 $5.75 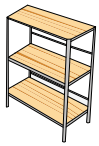 $28.90

Item			Amount Lost
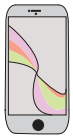			
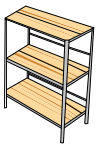			
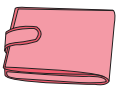			
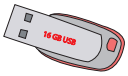	1		
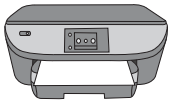	2		

PREVIEW

Gain complete access to the largest collection of worksheets in all subjects!

Members, please log in to download this worksheet.

Not a member? Please sign up to gain complete access.

www.mathworksheets4kids.com

Name : _____

Answer key

Sheet 1

Making the Right Choice

Store 1 and Store 2 offer same products at different prices. Compare the price and figure out how much Susan saved or lost.

Store 1	Store 2
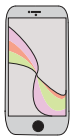 $69.99 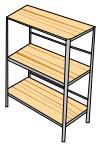 $28.75 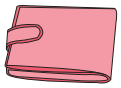 $8.46	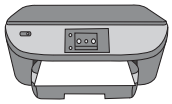 $42.98 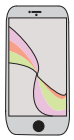 $69.91 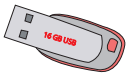 $5.75
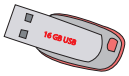 $5.00	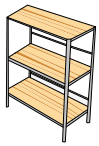 $28.90

PREVIEW

Gain complete access to the largest collection of worksheets in all subjects!

Members, please log in to download this worksheet.

Not a member? Please sign up to gain complete access.

www.mathworksheets4kids.com

Item			Amount Lost
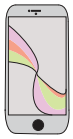			-
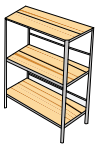			$0.15
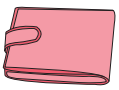			$1.32
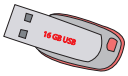	1	$0.75	-
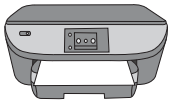	2	$1.09	-