Name : _____

Sheet 3

Making the Right Choice

Store 1 and Store 2 offer same products at different prices. Compare the price and figure out how much Logan saved or lost.

Store 1			Store 2		
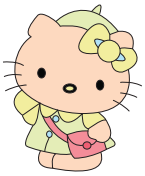 $10.80	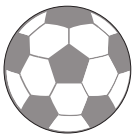 $18.35	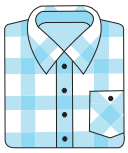 $34.01	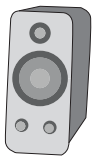 $54.62	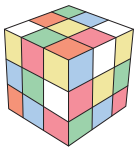 $8.37	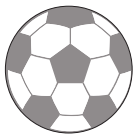 $18.83
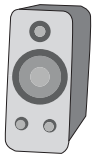 $54.26					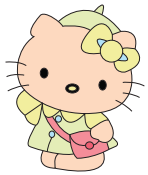 $11.95

Item			Amount Lost
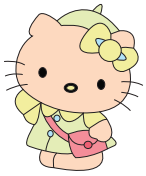			
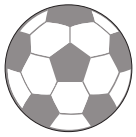			
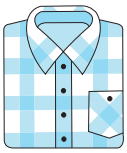			
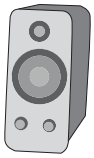	2		
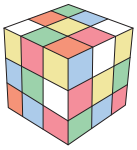	1		

PREVIEW

Gain complete access to the largest collection of worksheets in all subjects!

Members, please log in to download this worksheet.

Not a member? Please sign up to gain complete access.

www.mathworksheets4kids.com

Name : _____

Answer key

Sheet 3

Making the Right Choice

Store 1 and Store 2 offer same products at different prices. Compare the price and figure out how much Logan saved or lost.

Store 1	Store 2
$10.80, $18.35, $34.01, $54.26	$54.62, $8.37, $18.83, $11.95

PREVIEW

Gain complete access to the largest collection of worksheets in all subjects!

Members, please log in to download this worksheet.

Not a member? Please sign up to gain complete access.

www.mathworksheets4kids.com

Item			Amount Lost
			$1.15
			-
			-
	2	-	$0.36
	1	-	$0.13