Name : _____

Counting to 10

Sheet 1

Count the number of objects in each set, and circle the correct number.

1)

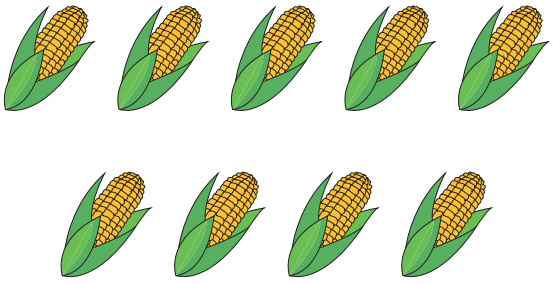

6 7 8 9 10

2)

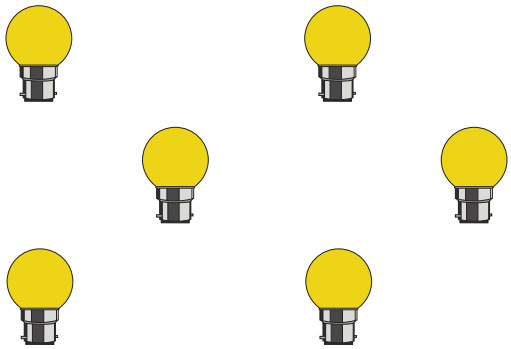

5 6 7 8 9

3)

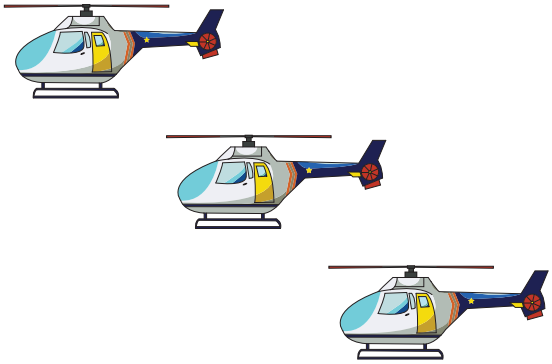

1 2 3 4 5

4)

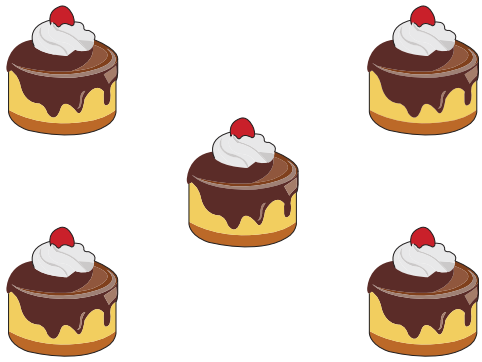

5 6 7 8 9

5)

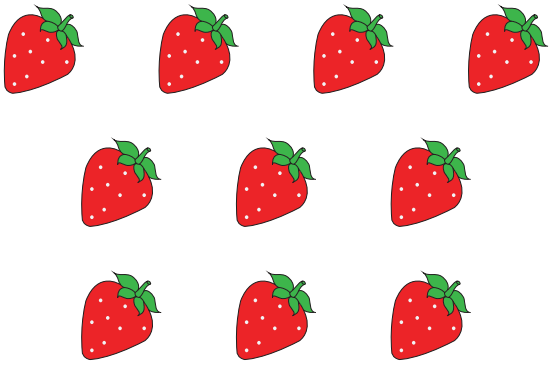

6 7 8 9 10

6)

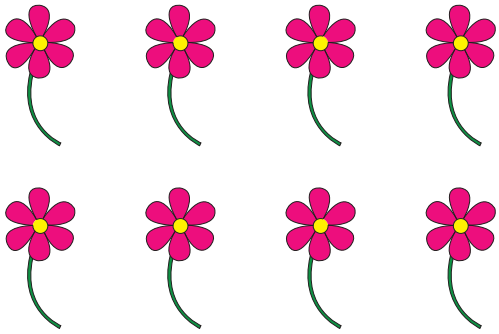

6 7 8 9 10

Name : _____

Answer Key

Counting to 10

Sheet 1

Count the number of objects in each set, and circle the correct number.

1)

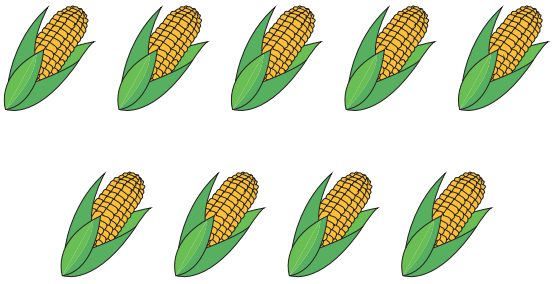

6 7 8 9 10

2)

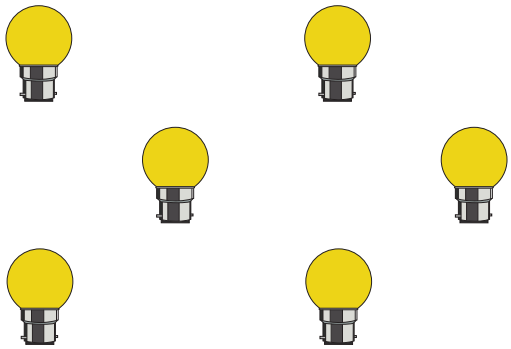

5 6 7 8 9

3)

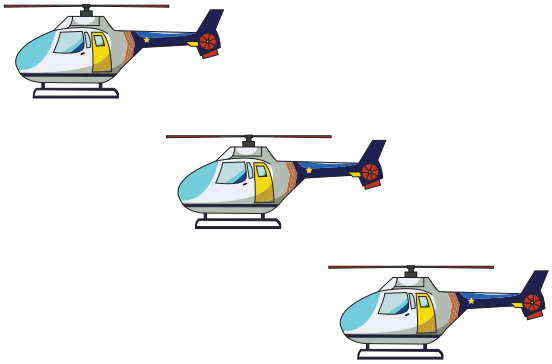

1 2 3 4 5

4)

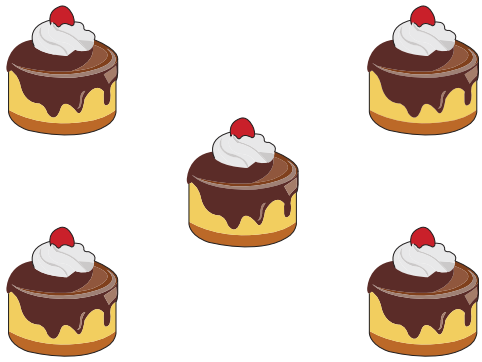

5 6 7 8 9

5)

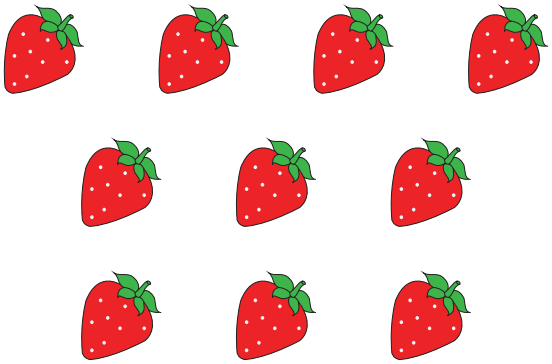

6 7 8 9 10

6)

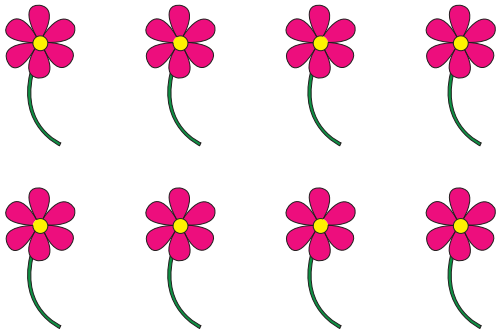

6 7 8 9 10