Name : _____

Counting to 10 - Ten Frames

Sheet 3

Write how many counters are there in each ten frame.

1)

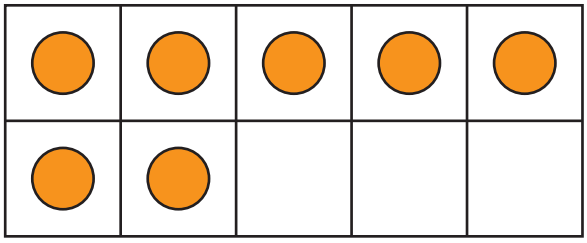

_____

2)

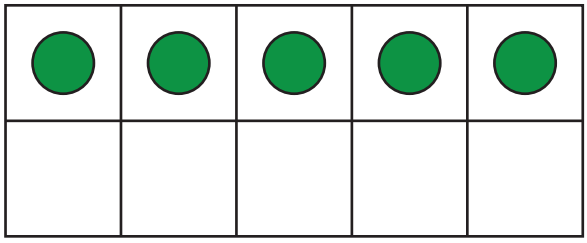

_____

3)

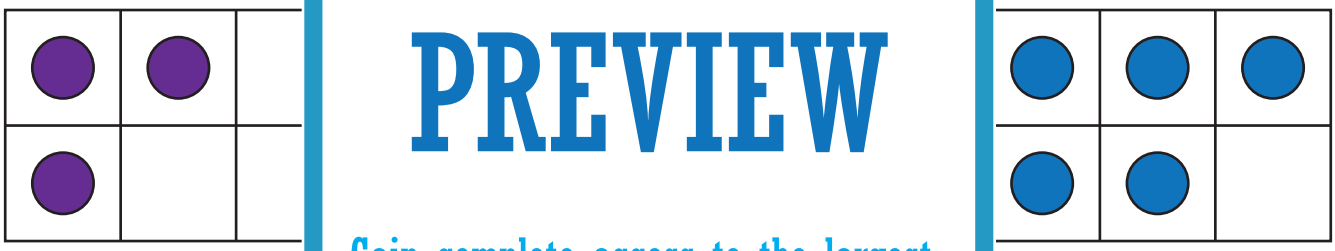

_____

5)

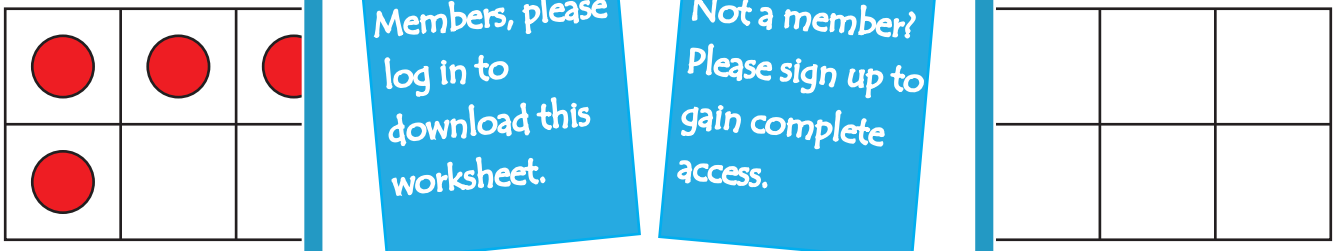

_____

7)

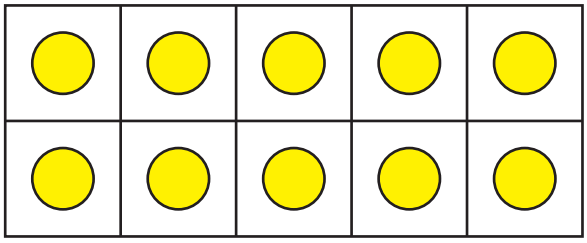

_____

8)

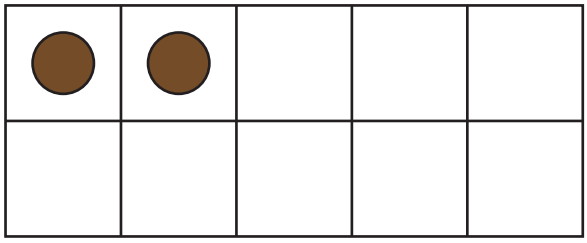

_____

PREVIEW

Gain complete access to the largest collection of worksheets in all subjects!

Members, please log in to download this worksheet.

Not a member? Please sign up to gain complete access.

www.mathworksheets4kids.com

Name : _____ **Answer Key**

Counting to 10 - Ten Frames

Sheet 3

Write how many counters are there in each ten frame.

1) 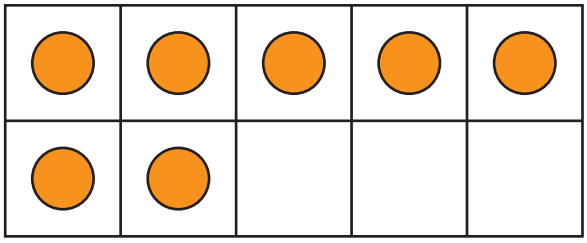

7

2) 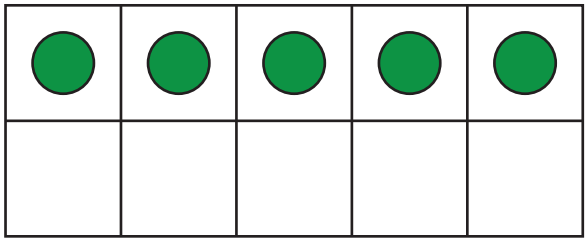

5

3) 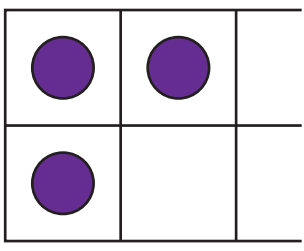

3

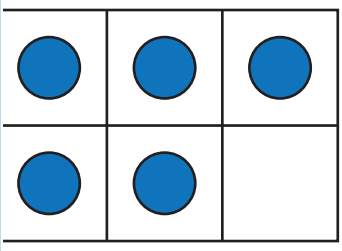

9

5) 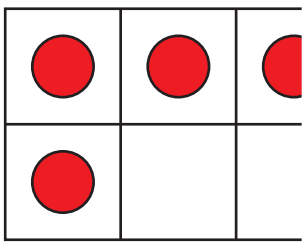

6

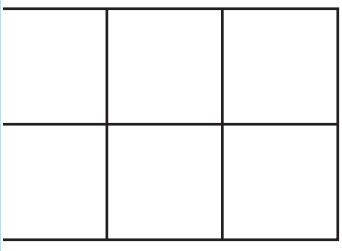

4

7) 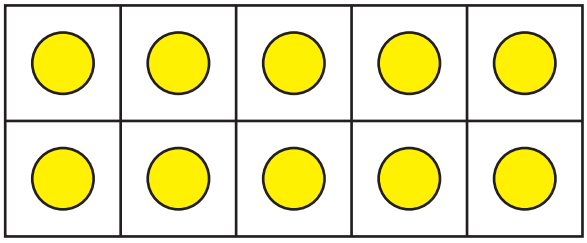

10

8) 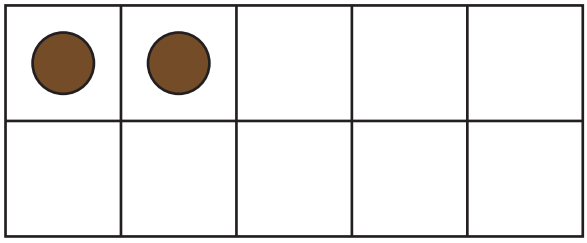

2

PREVIEW

Gain complete access to the largest collection of worksheets in all subjects!

Members, please log in to download this worksheet.

Not a member? Please sign up to gain complete access.

www.mathworksheets4kids.com