Name : _____

Counting to 20 at the Party

Sheet 1

1)

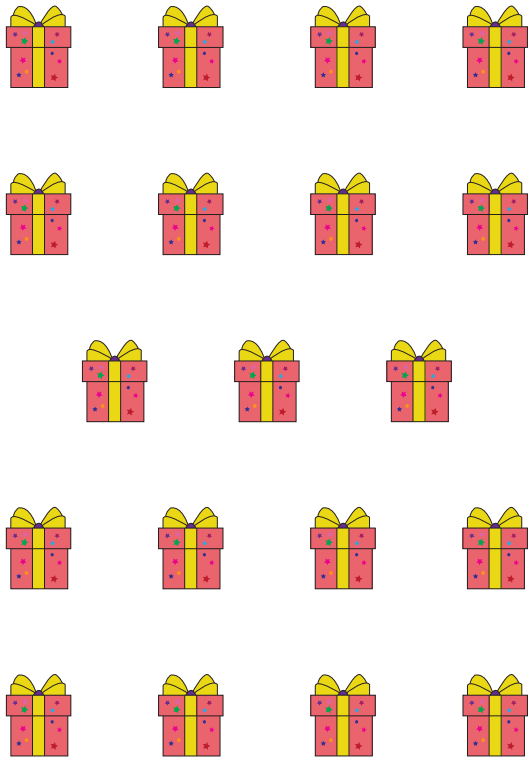

Circle 17 gifts.

2)

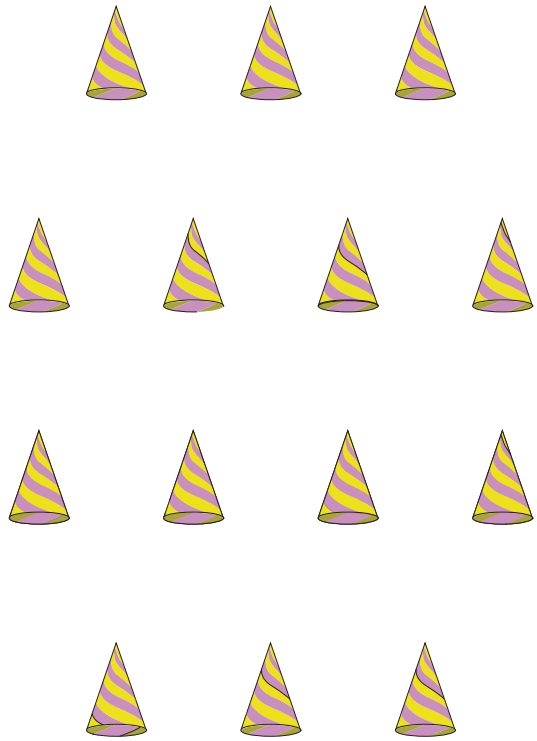

Circle 12 party hats.

3)

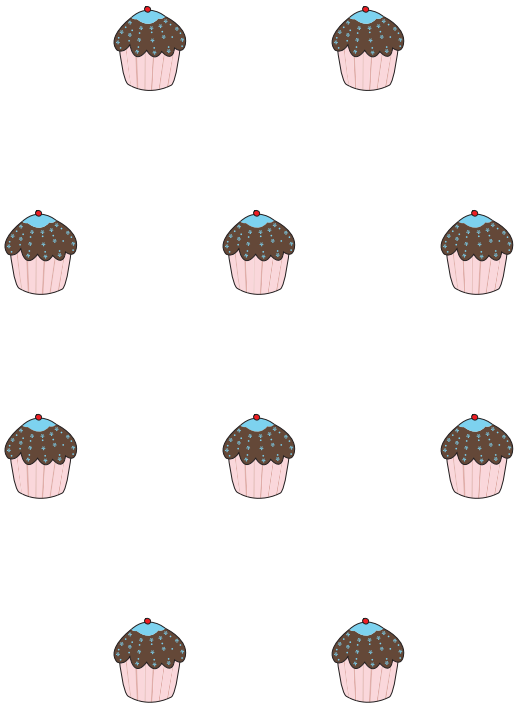

Circle 9 cupcakes.

4)

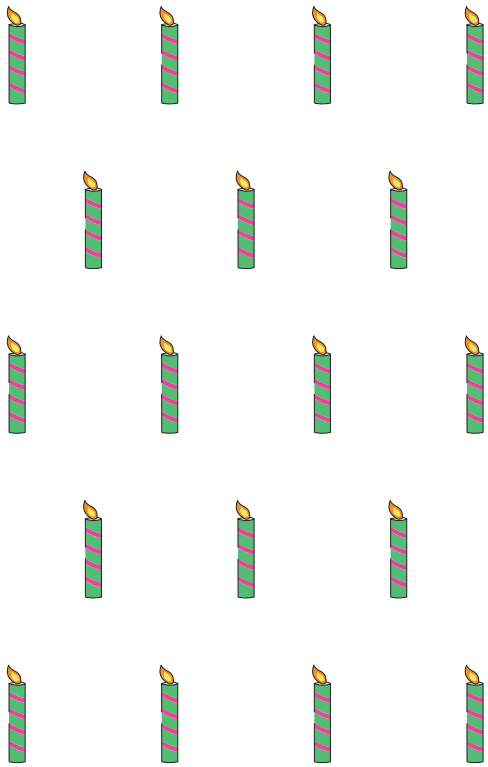

Circle 15 candles.

Name : _____

Answer Key

Counting to 20 at the Party

Sheet 1

1)

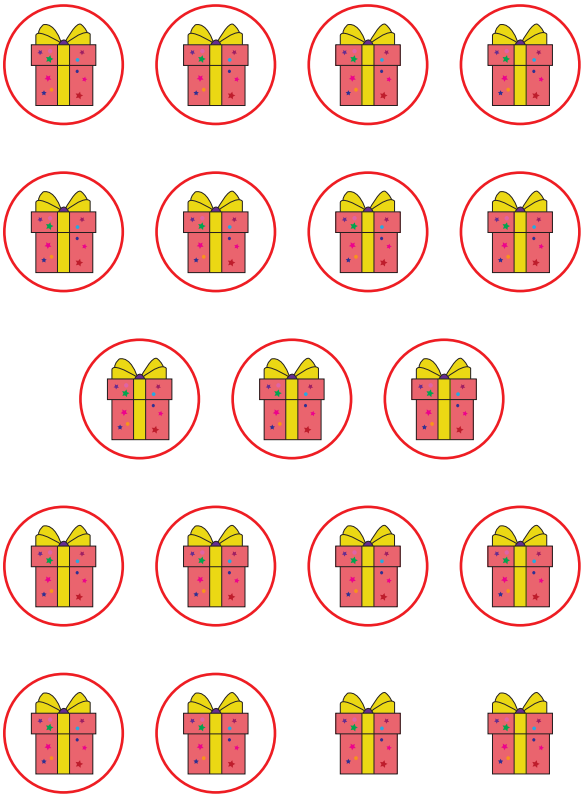

Circle 17 gifts.

2)

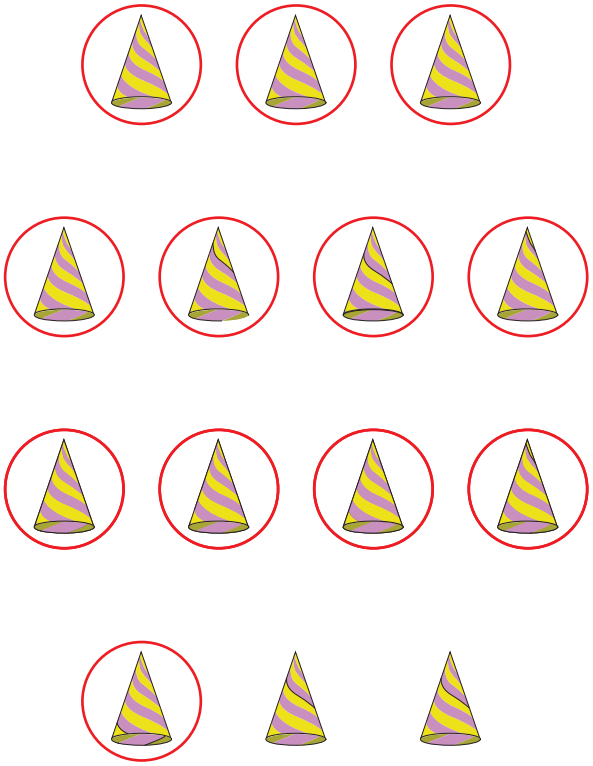

Circle 12 party hats.

3)

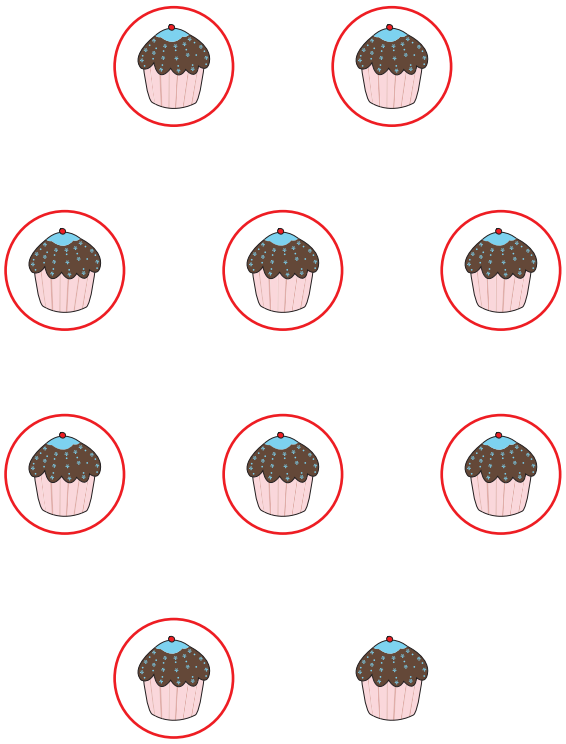

Circle 9 cupcakes.

4)

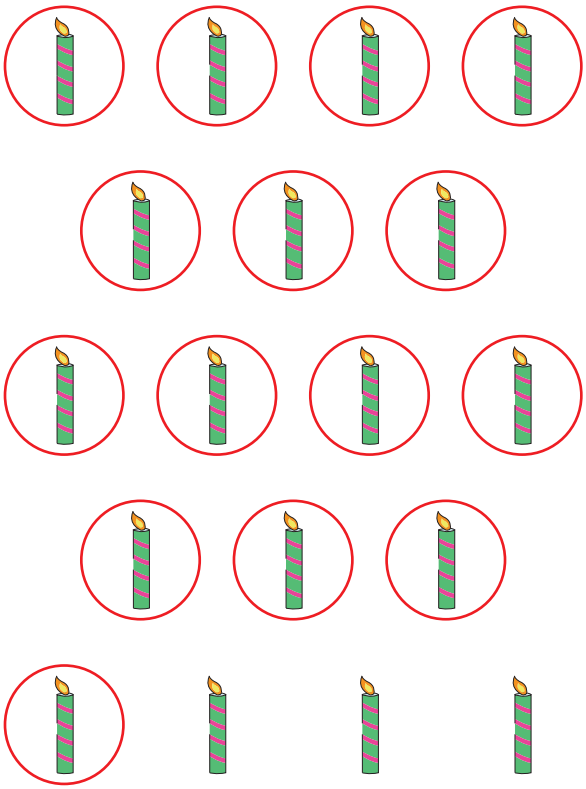

Circle 15 candles.