Name : _____

Count and Compare

Sheet 3

1)

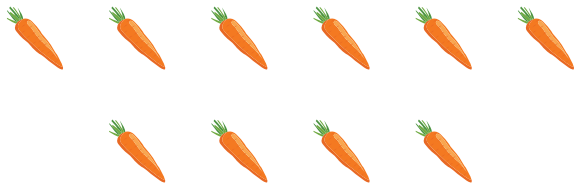

How many 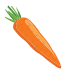 ? _____

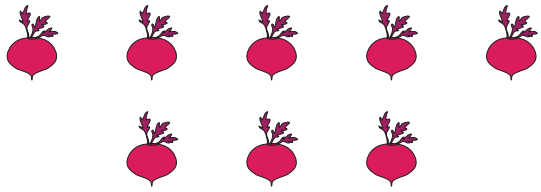

How many 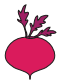 ? _____

Which of these are more?

☐ 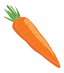

☐ 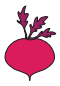

2)

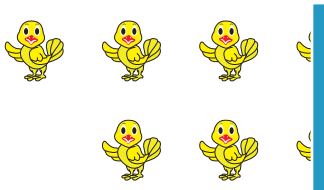

How many 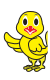

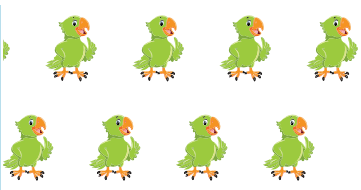

Which c

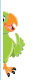 ? _____

☐ 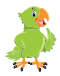

3)

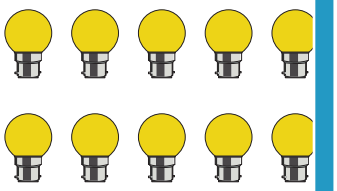

How many 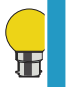

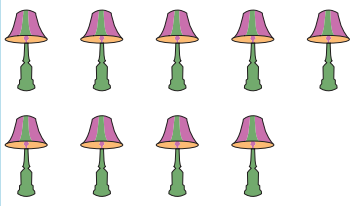

Which c

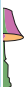 ? _____

☐ 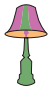

4)

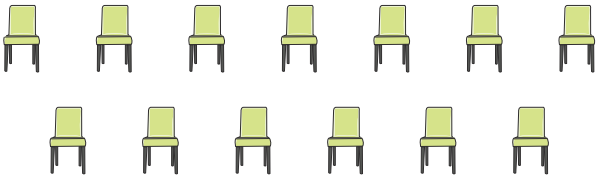

How many 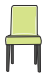 ? _____

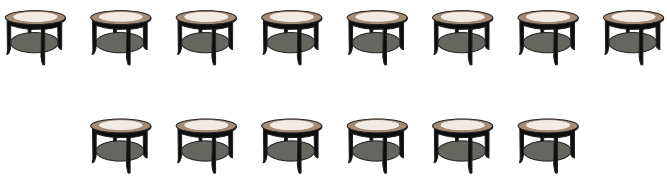

How many 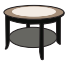 ? _____

Which of these are fewer?

☐ 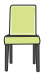

☐ 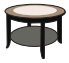

PREVIEW

Gain complete access to the largest collection of worksheets in all subjects!

Members, please log in to download this worksheet.

Not a member? Please sign up to gain complete access.

www.mathworksheets4kids.com

Name : _____

Answer Key

Count and Compare

Sheet 3

1)

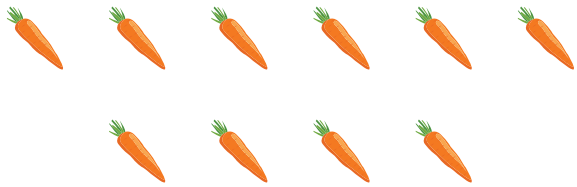

How many 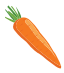 ? **10**

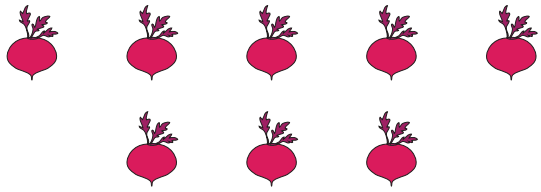

How many 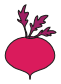 ? **8**

Which of these are more?

☑ 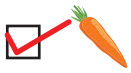 ☐ 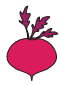

2)

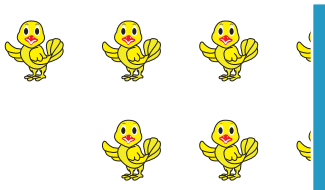

How many 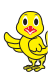

Which c

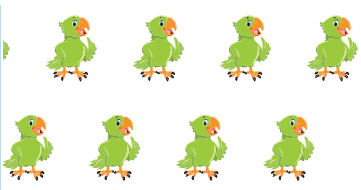

? **15**

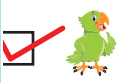

3)

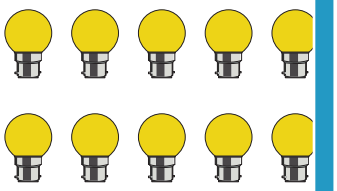

How many 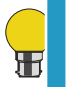

Which c

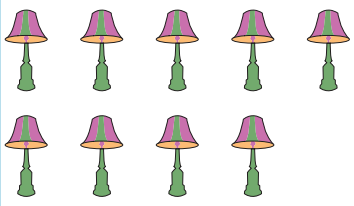

? **16**

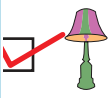

4)

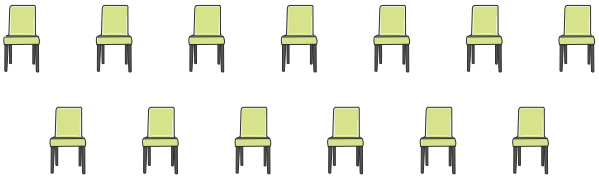

How many 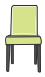 ? **13**

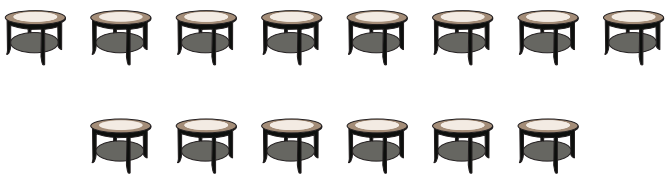

How many 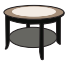 ? **14**

Which of these are fewer?

☑ 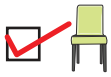 ☐ 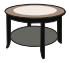

PREVIEW

Gain complete access to the largest collection of worksheets in all subjects!

Members, please log in to download this worksheet.

Not a member? Please sign up to gain complete access.

www.mathworksheets4kids.com