


Count and Compare



PREVIEW

Gain complete access to the largest collection of worksheets in all subjects!

Members, please log in to download this worksheet.

Not a member? Please sign up to gain complete access.

www.mathworksheets4kids.com

How many  ?

How many  ?

 ? _____

 ? _____


Which has the most number?    

Which are the fewest?    

How many more  are there than  ? _____

How many fewer  are there than  ? _____

Count and Compare



PREVIEW

Gain complete access to the largest collection of worksheets in all subjects!

Members, please log in to download this worksheet.

Not a member? Please sign up to gain complete access.

www.mathworksheets4kids.com





How many  ?

 ? 3

How many  ?

 ? 6

Which has the most number?    

Which are the fewest?    

How many more  are there than  ? 2

How many fewer  are there than  ? 2