Name : _____

Addition Sentence - Hundredths

No regrouping: S2

Tens	Ones	Tenths	Hundredths
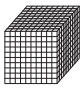	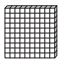		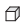

1)

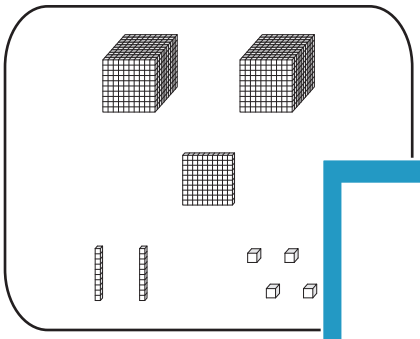

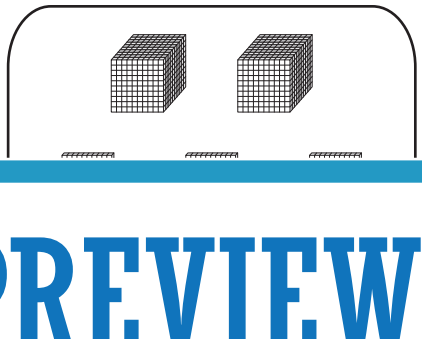

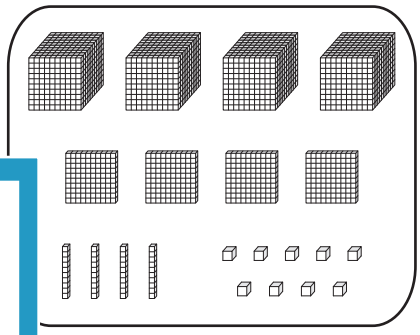

_____ _____

2)

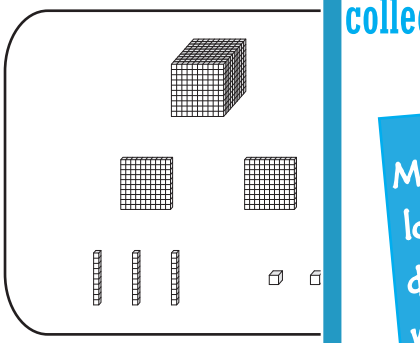

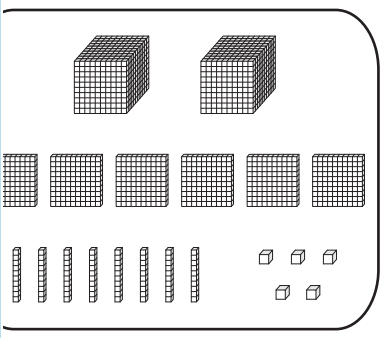

_____ _____

3)

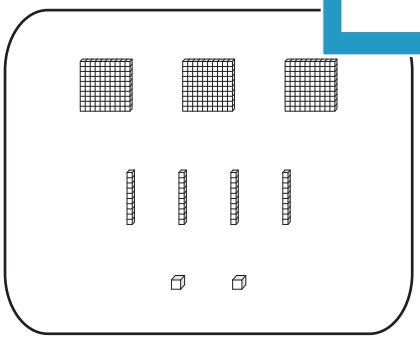

+

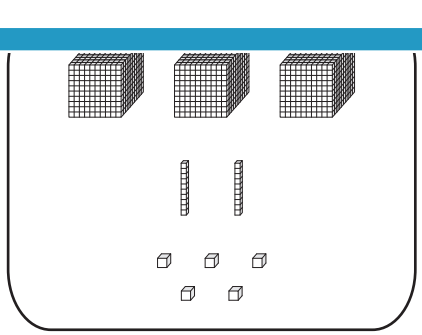

=

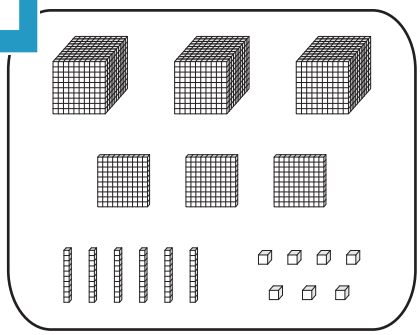

_____ + _____ = _____

PREVIEW

Gain complete access to the largest collection of worksheets in all subjects!

Members, please log in to download this worksheet.

Not a member? Please sign up to gain complete access.

www.mathworksheets4kids.com

Name : _____

Answer key

Addition Sentence - Hundredths

No regrouping: S2

Tens	Ones	Tenths	Hundredths
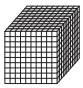	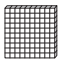		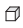

1)

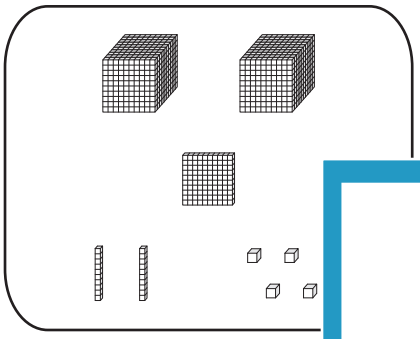

21.25

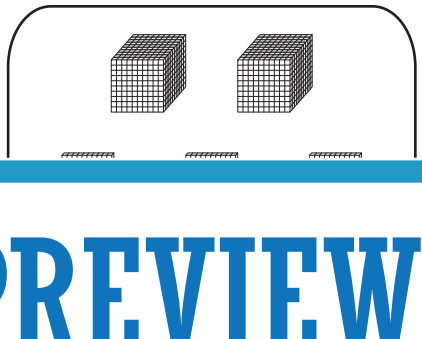

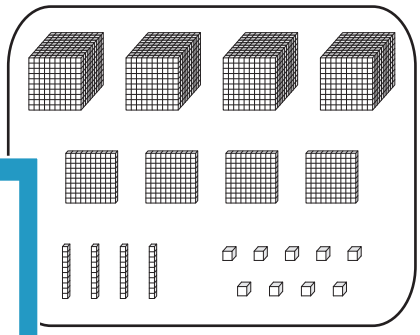

44.49

2)

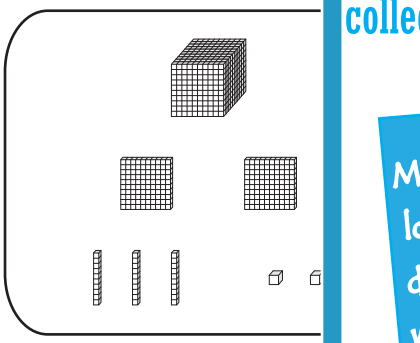

12.32

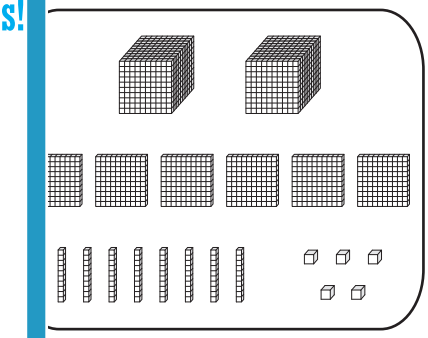

26.85

3)

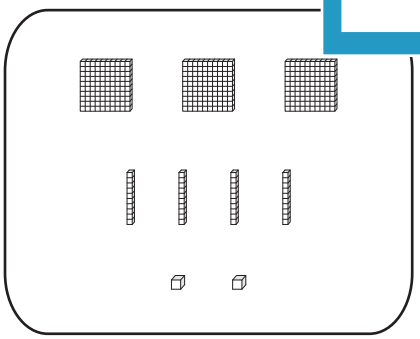

+

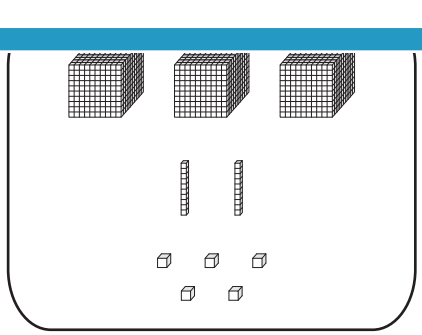

=

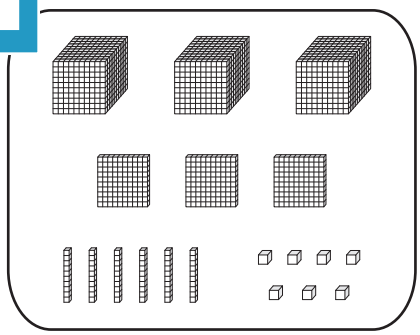

3.42 + 30.25 = 33.67

PREVIEW

Gain complete access to the largest collection of worksheets in all subjects!

Members, please log in to download this worksheet.

Not a member? Please sign up to gain complete access.

www.mathworksheets4kids.com