Name : _____

Addition Sentence - Hundredths

No regrouping: S3

Tens	Ones	Tenths	Hundredths

1)

2)

3)

+ =

_____ + _____ = _____

PREVIEW

Gain complete access to the largest collection of worksheets in all subjects!

Members, please log in to download this worksheet.

Not a member? Please sign up to gain complete access.

www.mathworksheets4kids.com

Name : _____

Answer key

Addition Sentence - Hundredths

No regrouping: S3

Tens	Ones	Tenths	Hundredths

1)

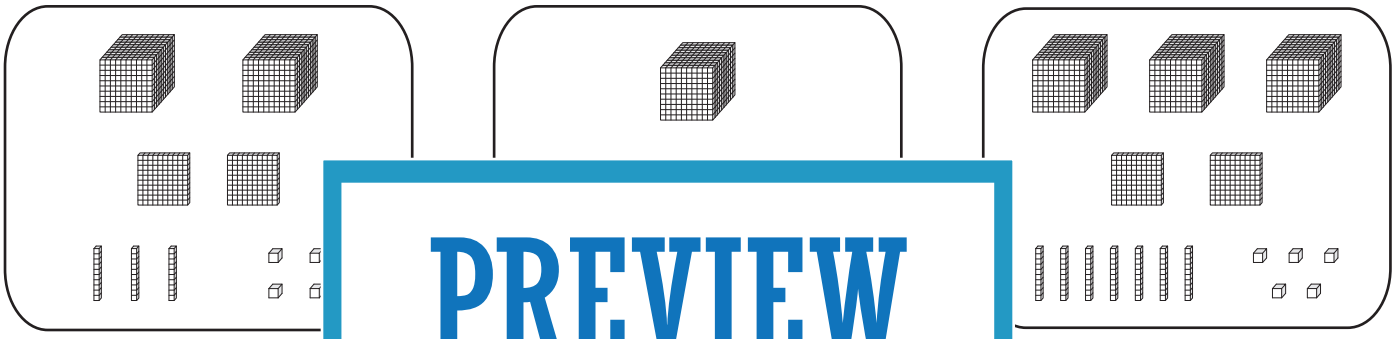

22.34 32.75

2)

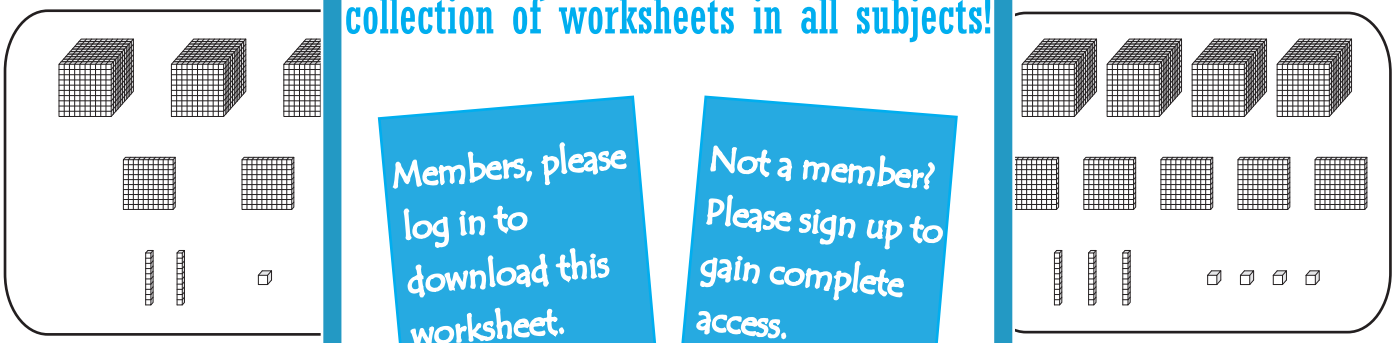

32.21 45.34

3)

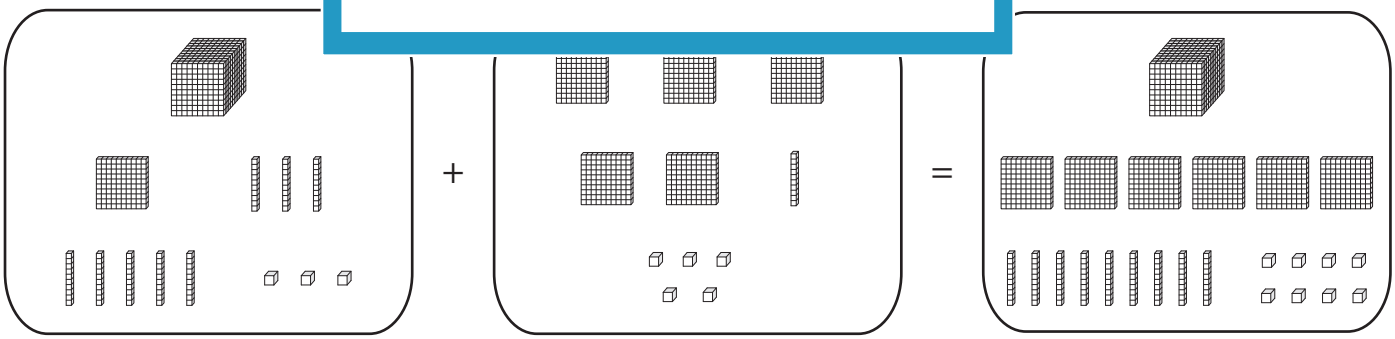

11.83 + 5.15 = 16.98

PREVIEW

Gain complete access to the largest collection of worksheets in all subjects!

Members, please log in to download this worksheet.

Not a member? Please sign up to gain complete access.

www.mathworksheets4kids.com