Name : _____

Addition Sentence - Tenths

No regrouping: S3

Tens	Ones	Tenths

1) 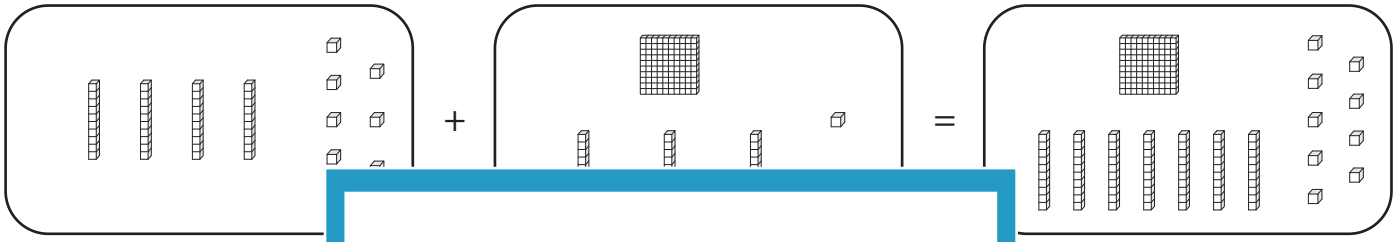 + =

_____ _____

2) 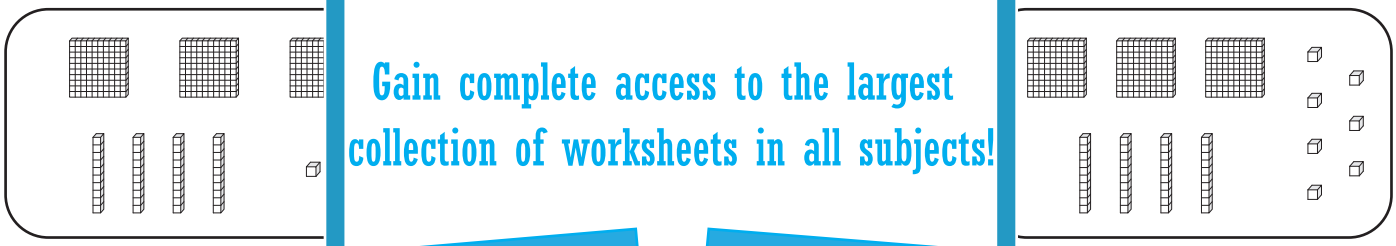

_____ _____

3) 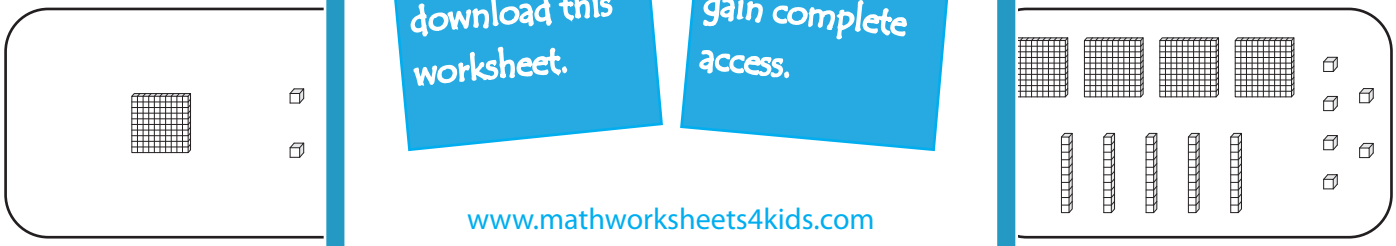

_____ _____ _____

4) 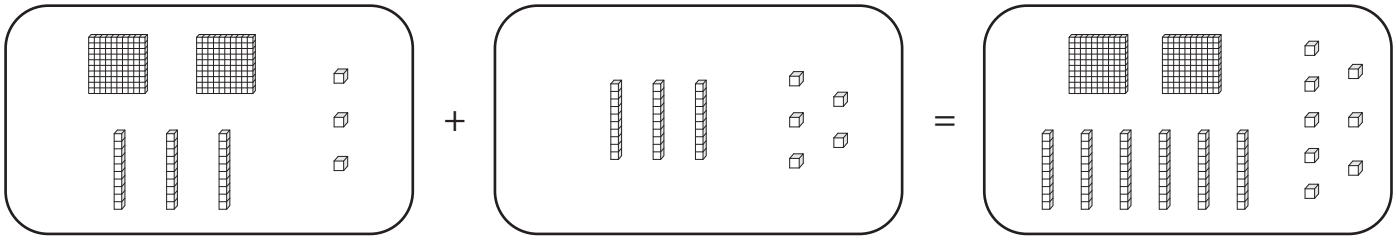 + =

_____ + _____ = _____

PREVIEW

Gain complete access to the largest collection of worksheets in all subjects!

Members, please log in to download this worksheet.

Not a member? Please sign up to gain complete access.

www.mathworksheets4kids.com

Name : _____

Answer key

Addition Sentence - Tenths

No regrouping: S3

Tens	Ones	Tenths

1) 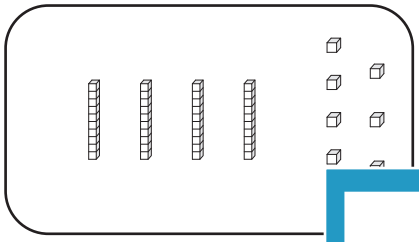 + 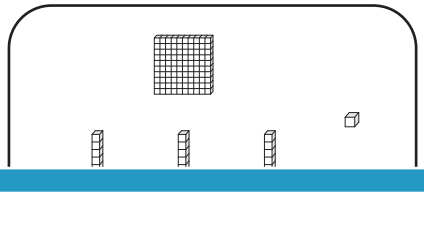 = 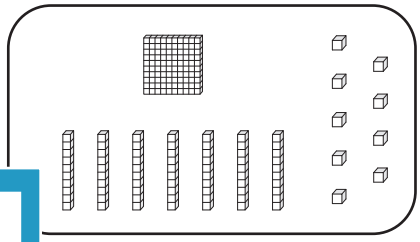

4.8 _____ 17.9 _____

2) 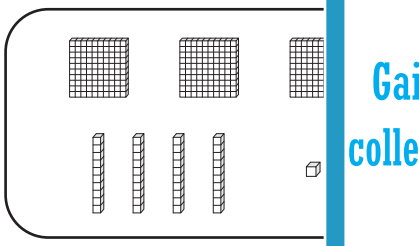 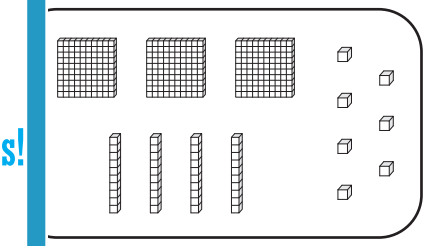

34.1 _____ 34.7 _____

3) 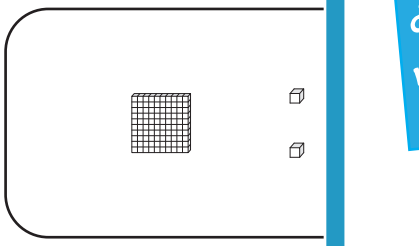 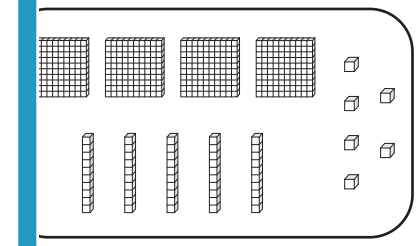

10.4 _____ 45.6 _____

4) 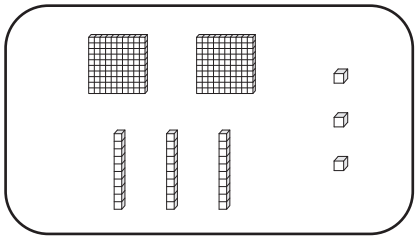 + 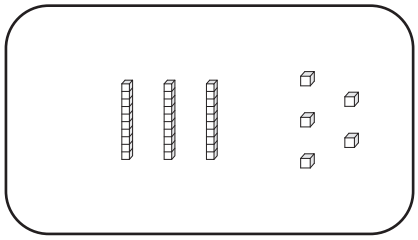 = 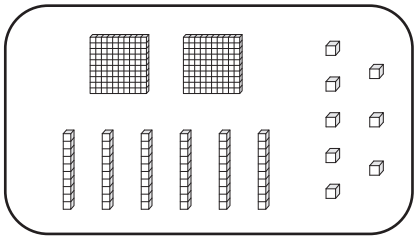

23.3 _____ + 3.5 _____ = 26.8 _____

PREVIEW

Gain complete access to the largest collection of worksheets in all subjects!

Members, please log in to download this worksheet.

Not a member? Please sign up to gain complete access.

www.mathworksheets4kids.com