Name : _____

Addition Sentence - Thousandths

No regrouping: S1

Ones	Tenths	Hundredths	Thousandths
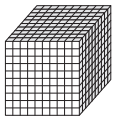	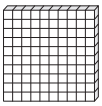	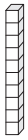	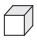

1)

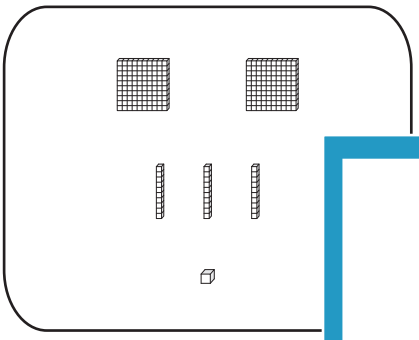

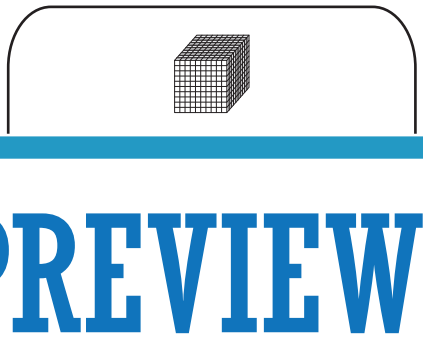

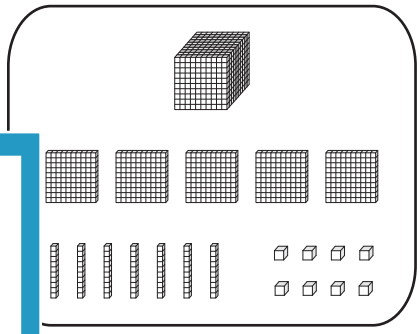

_____ _____

2)

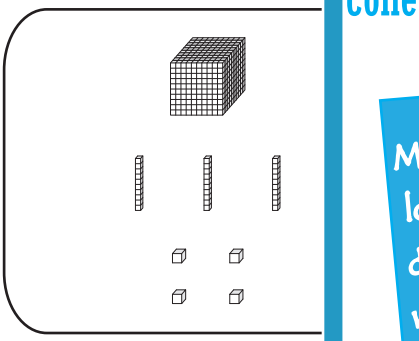

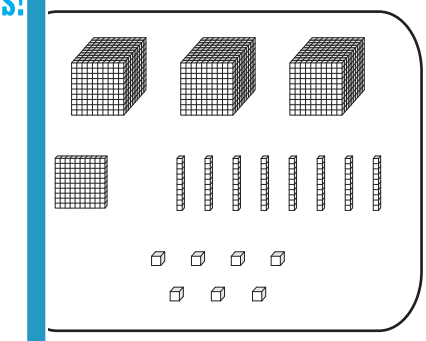

_____ _____

3)

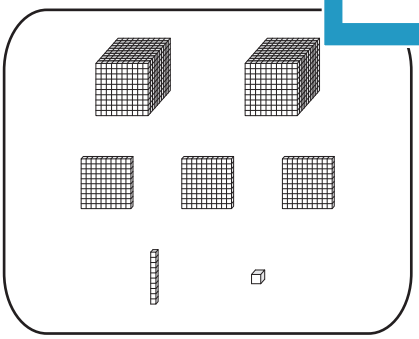

+

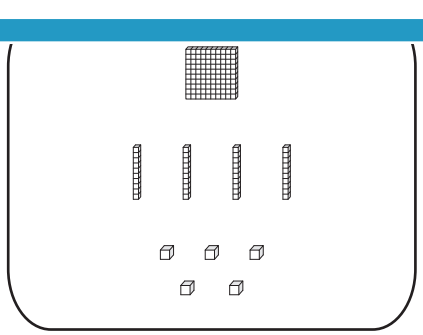

=

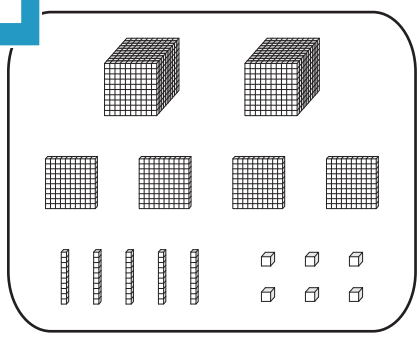

_____ + _____ = _____

PREVIEW

Gain complete access to the largest collection of worksheets in all subjects!

Members, please log in to download this worksheet.

Not a member? Please sign up to gain complete access.

www.mathworksheets4kids.com

Name : _____

Answer key

Addition Sentence - Thousandths

No regrouping: S1

Ones	Tenths	Hundredths	Thousandths
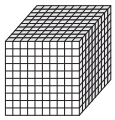	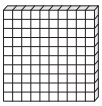	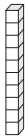	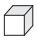

1)

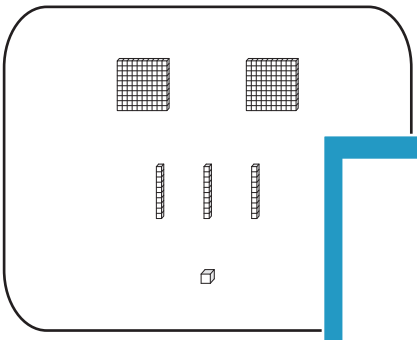

0.231

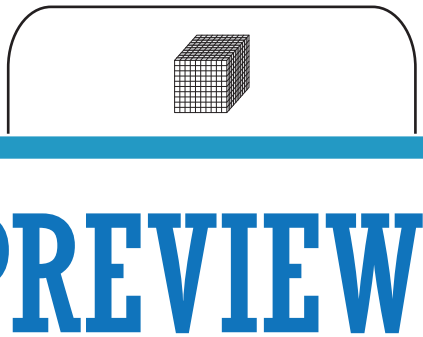

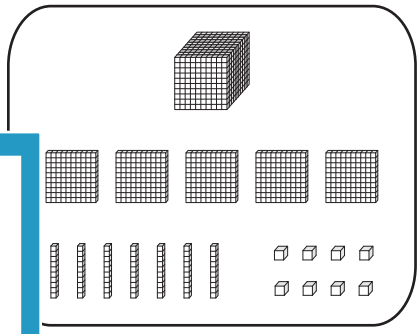

1.578

2)

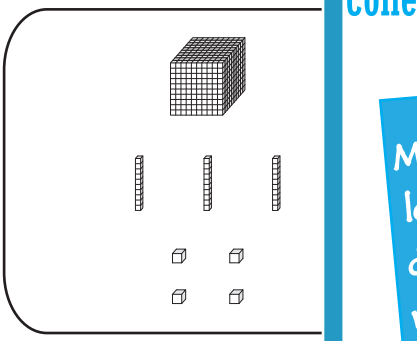

1.034

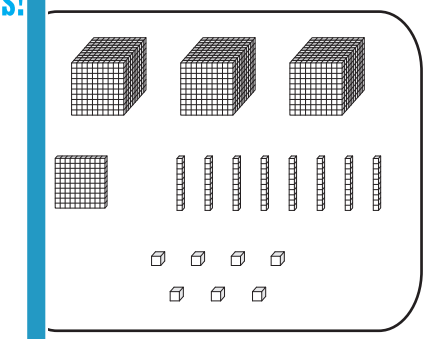

3.187

3)

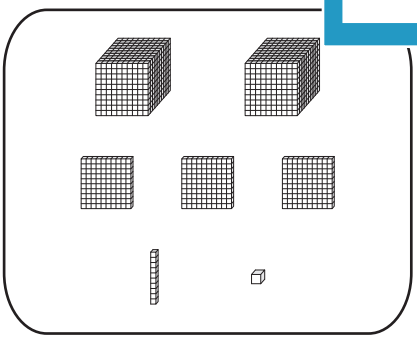

+

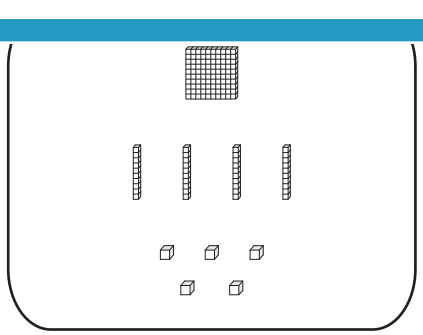

=

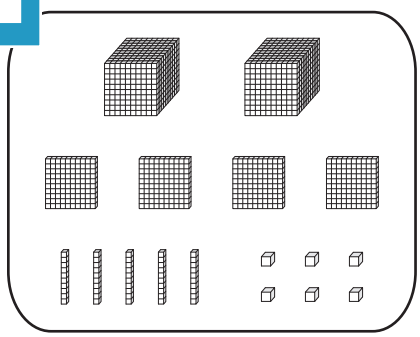

2.311 + 0.145 = 2.456

PREVIEW

Gain complete access to the largest collection of worksheets in all subjects!

Members, please log in to download this worksheet.

Not a member? Please sign up to gain complete access.

www.mathworksheets4kids.com