Name : _____

# Addition Sentence - Hundredths

Regrouping: S1

| Tens | Ones | Tenths | Hundredths |
|---|---|---|---|
| 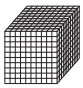 | 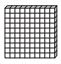 |  | 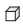 |

1)

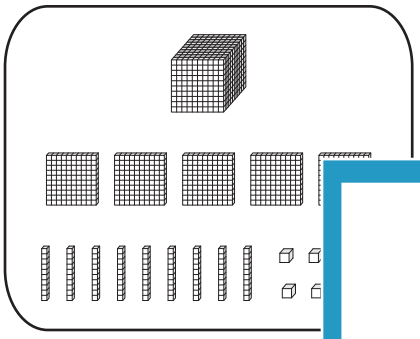

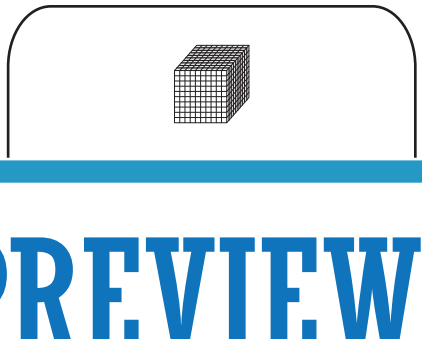

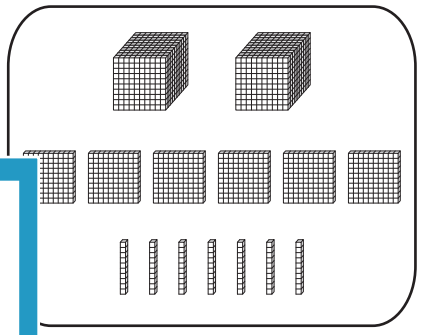

_____ _____

2)

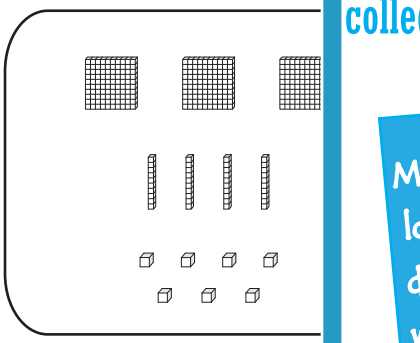

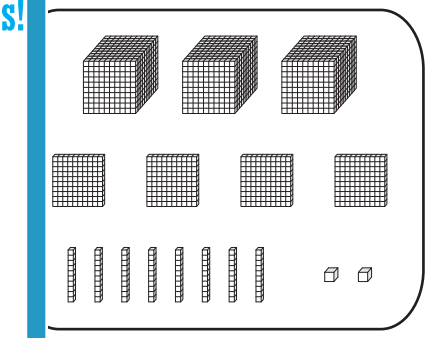

_____ _____

3)

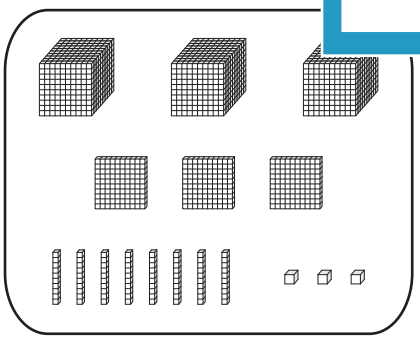

+

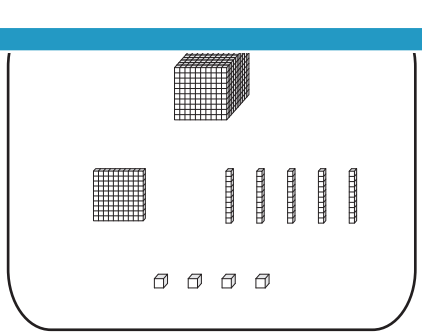

=

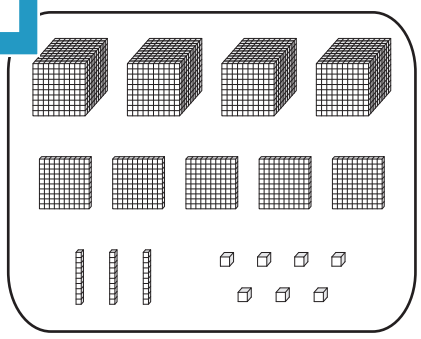

_____ + _____ = _____

PREVIEW

Gain complete access to the largest collection of worksheets in all subjects!

Members, please log in to download this worksheet.

Not a member? Please sign up to gain complete access.

www.mathworksheets4kids.com

Name : _____

**Answer key**

# Addition Sentence - Hundredths

Regrouping: S1

| Tens | Ones | Tenths | Hundredths |
|---|---|---|---|
| 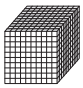 | 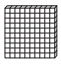 |  | 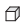 |

1)

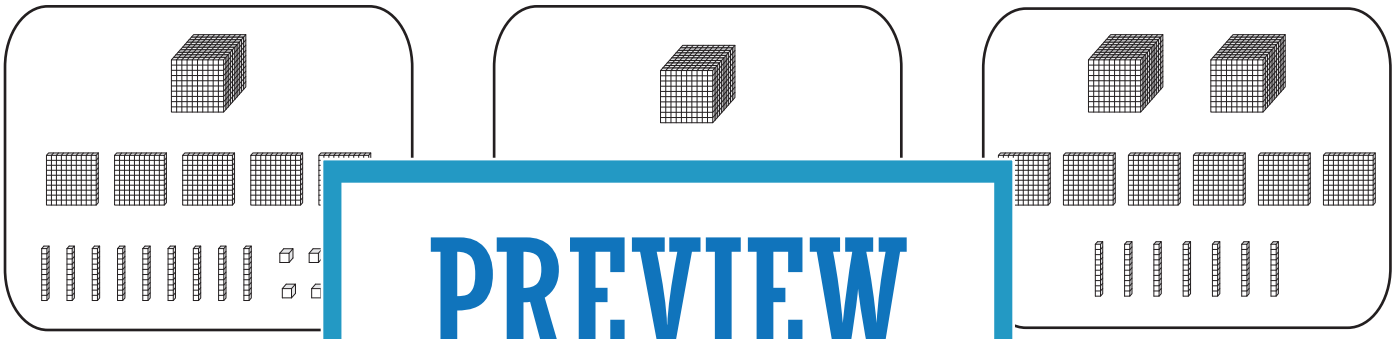

15.98 26.7

2)

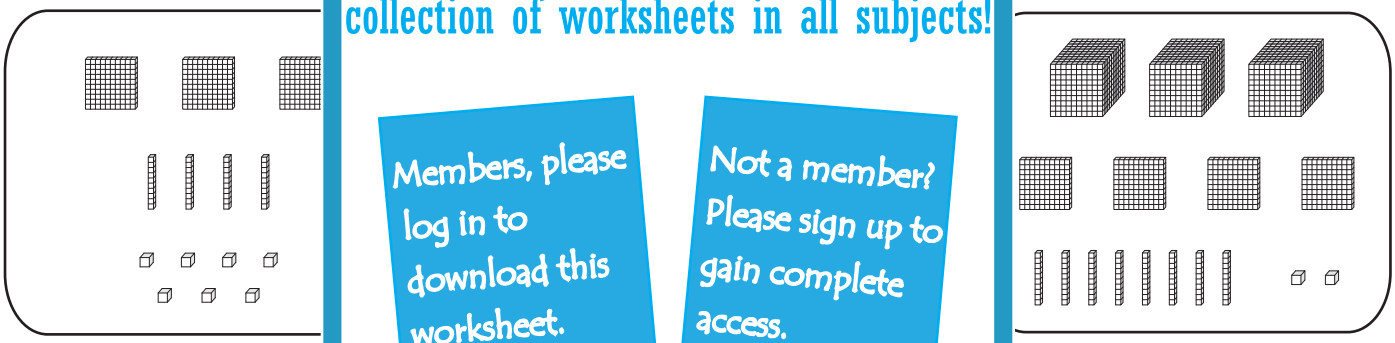

3.47 34.82

3)

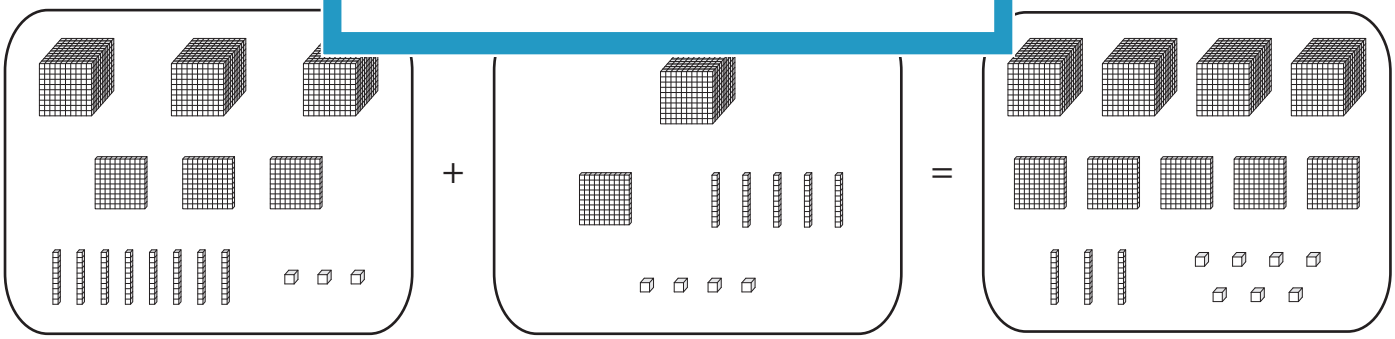

33.83 + 11.54 = 45.37

PREVIEW

Gain complete access to the largest collection of worksheets in all subjects!

Members, please log in to download this worksheet.

Not a member? Please sign up to gain complete access.

www.mathworksheets4kids.com