Name : _____

Addition Sentence - Hundredths

Regrouping: S3

Tens	Ones	Tenths	Hundredths
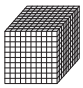	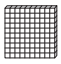		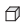

1)

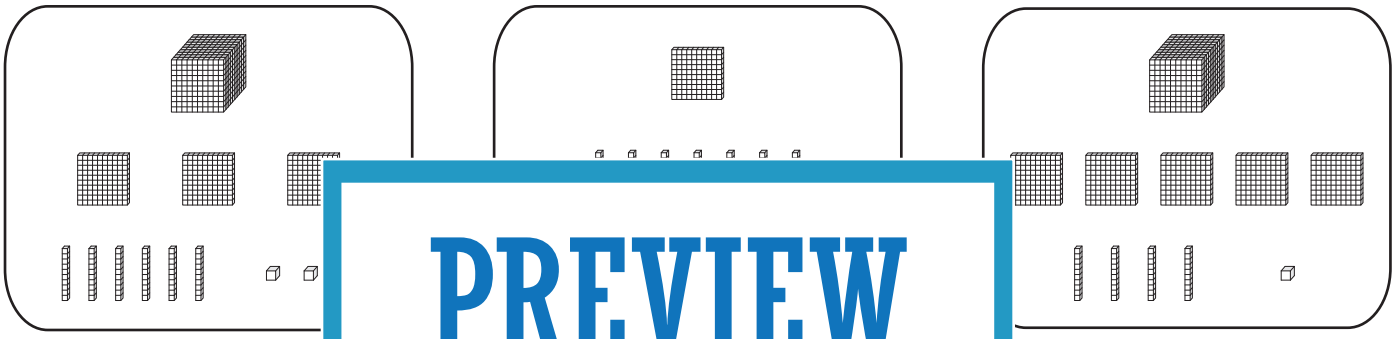

_____ _____

2)

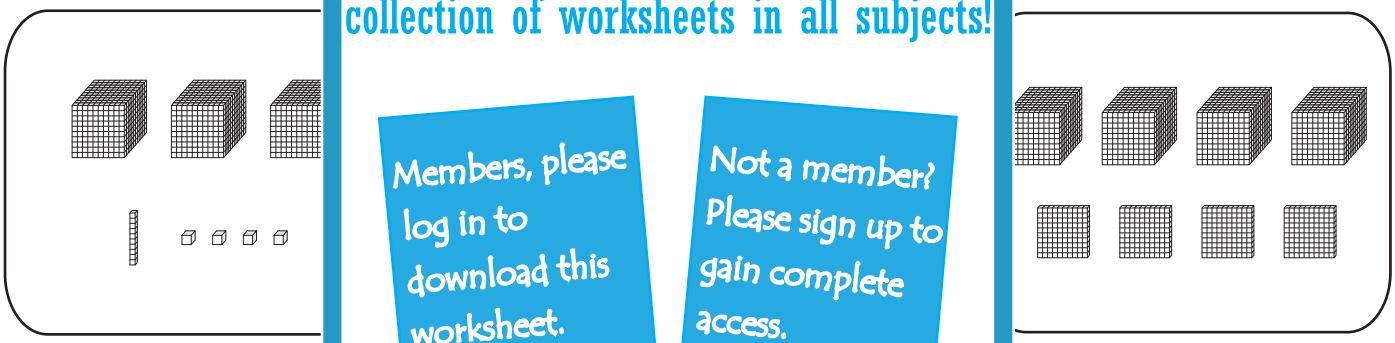

_____ _____

3)

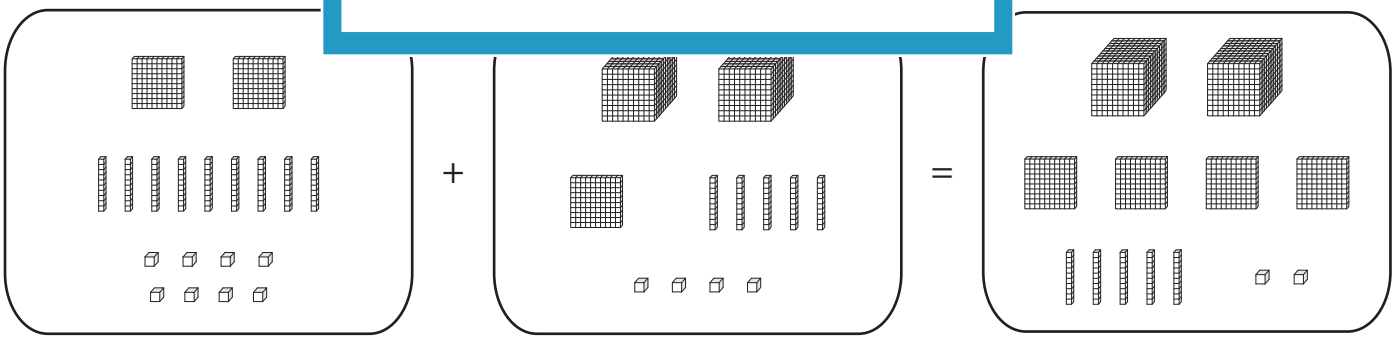

_____ + _____ = _____

PREVIEW

Gain complete access to the largest collection of worksheets in all subjects!

Members, please log in to download this worksheet.

Not a member? Please sign up to gain complete access.

www.mathworksheets4kids.com

Name : _____

Answer key

Addition Sentence - Hundredths

Regrouping: S3

Tens	Ones	Tenths	Hundredths
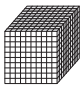	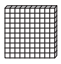		

1)

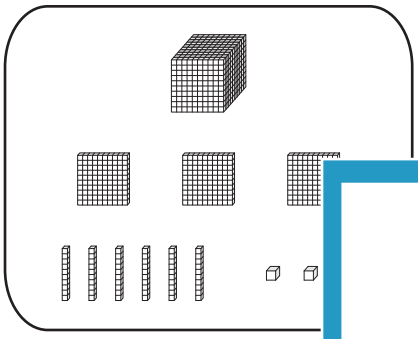

13.63

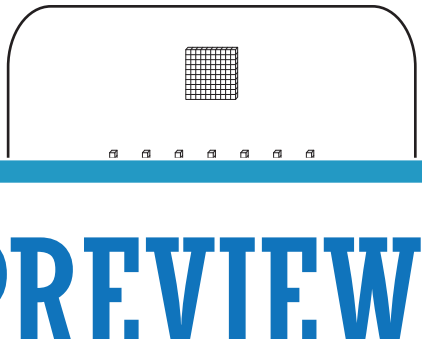

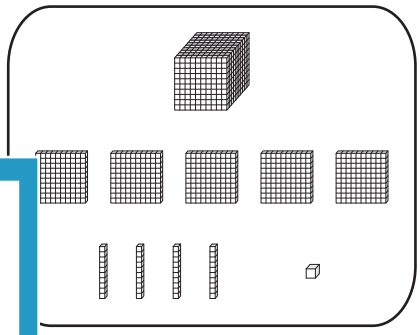

15.41

2)

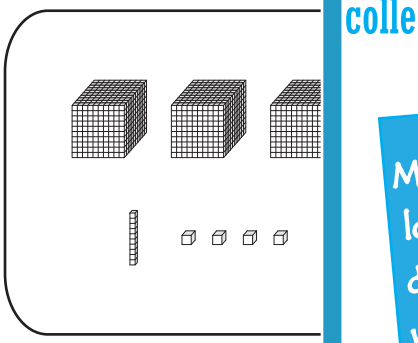

30.14

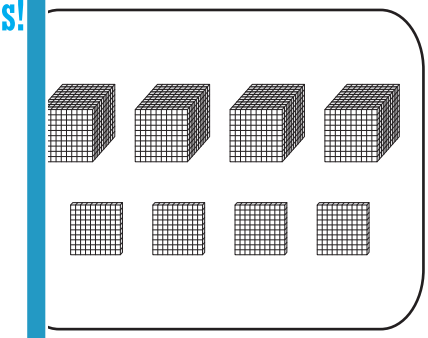

44

3)

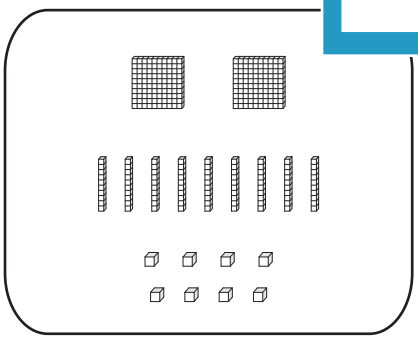

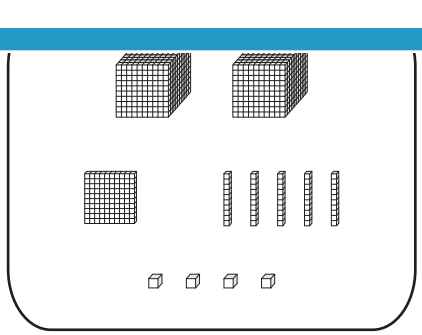

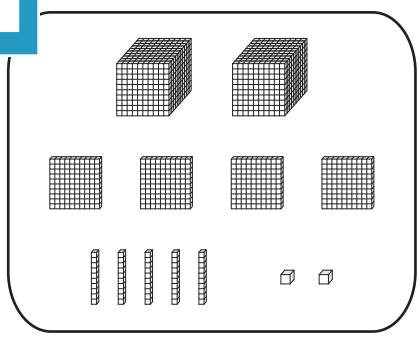

2.98

+

21.54

=

24.52

PREVIEW

Gain complete access to the largest collection of worksheets in all subjects!

Members, please log in to download this worksheet.

Not a member? Please sign up to gain complete access.

www.mathworksheets4kids.com