Name : _____

Addition Sentence - Tenths

Regrouping: S3

Tens	Ones	Tenths

1) + =

_____ _____

2)

_____ _____

3)

_____ _____ _____

4) + =

_____ + _____ = _____

PREVIEW

Gain complete access to the largest collection of worksheets in all subjects!

Members, please log in to download this worksheet.

Not a member? Please sign up to gain complete access.

www.mathworksheets4kids.com

Name : _____

Answer key

Addition Sentence - Tenths

Regrouping: S3

Tens	Ones	Tenths

1) 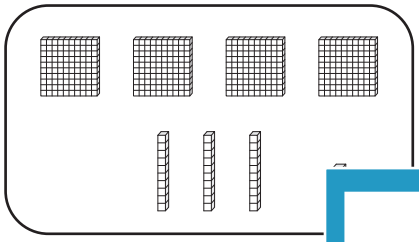 + 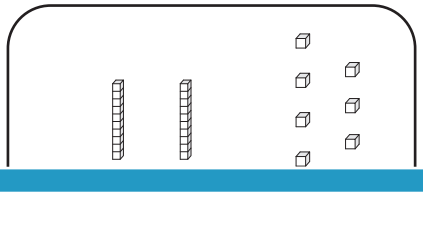 = 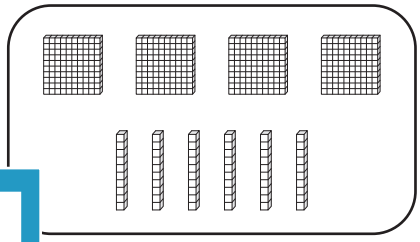

43.1 _____ 46 _____

2) 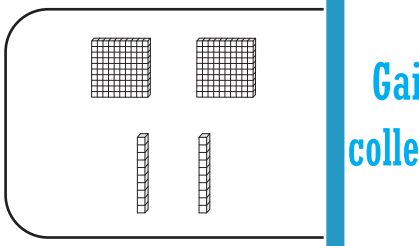 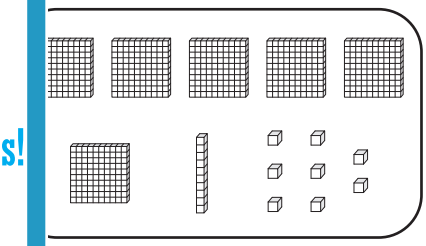

22.2 _____ 61.8 _____

3) 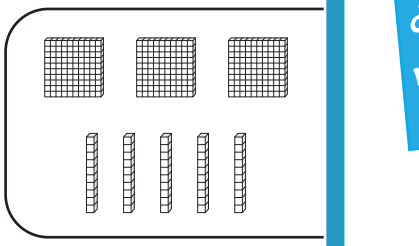 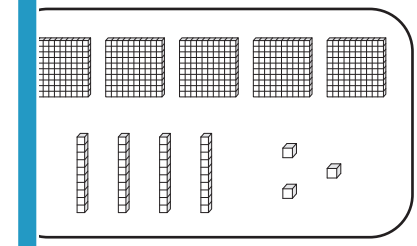

35.8 _____ 54.3 _____

4) 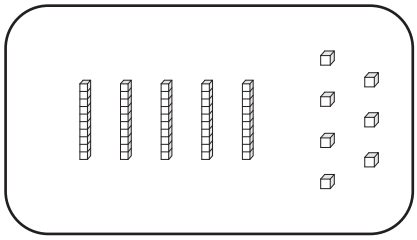 + 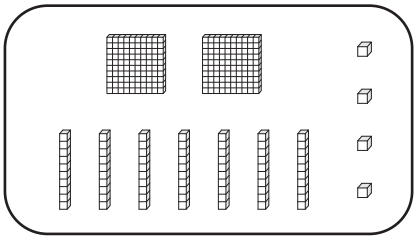 = 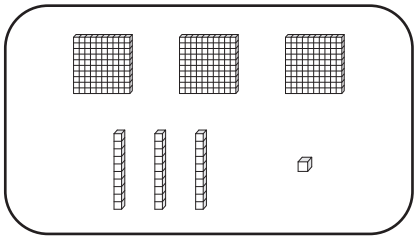

5.7 + 27.4 = 33.1

PREVIEW

Gain complete access to the largest collection of worksheets in all subjects!

Members, please log in to download this worksheet.

Not a member? Please sign up to gain complete access.

www.mathworksheets4kids.com