Name : _____

Addition Sentence - Thousandths

Regrouping: S1

Ones	Tenths	Hundredths	Thousandths
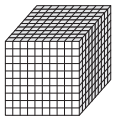	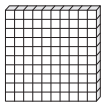	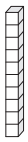	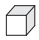

1)

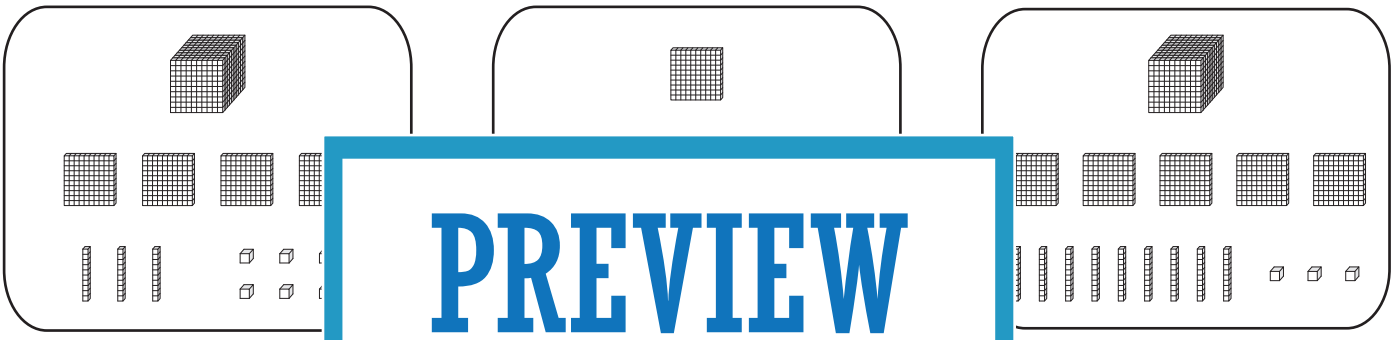

_____ _____

2)

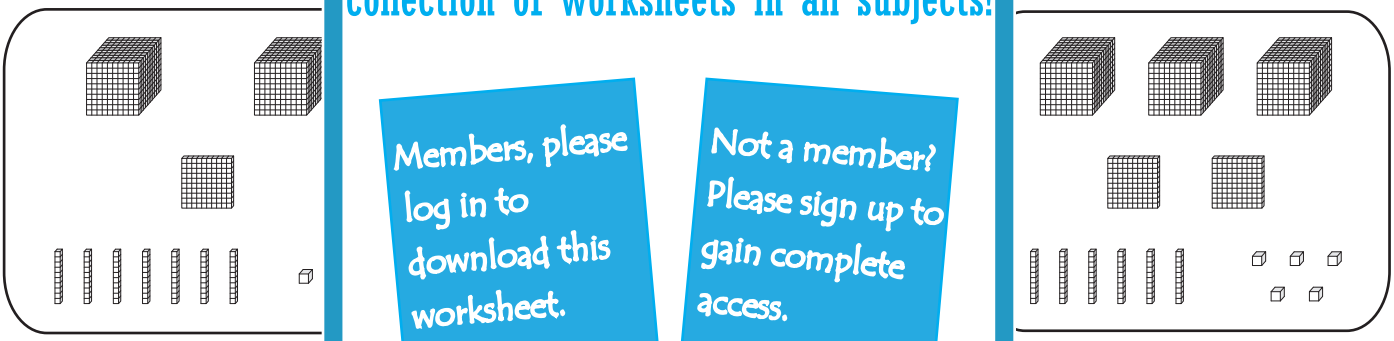

_____ _____

3)

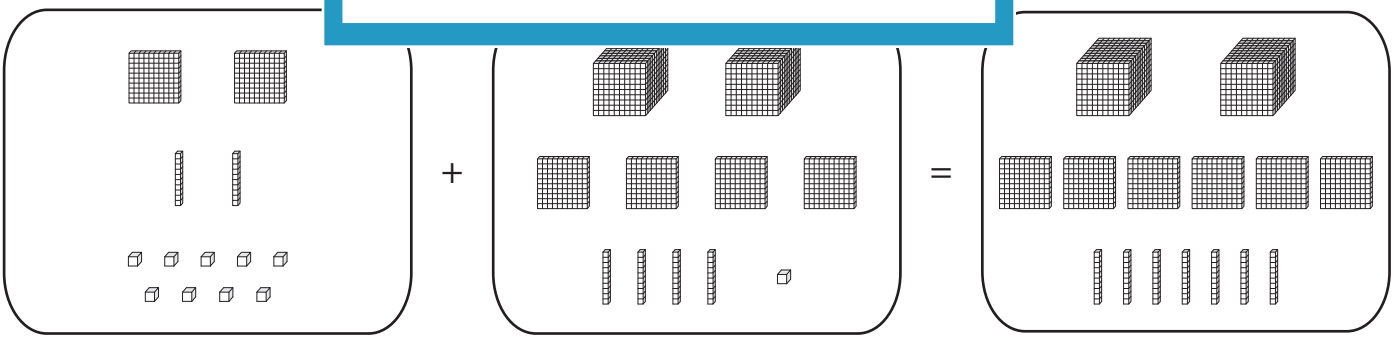

_____ + _____ = _____

PREVIEW

Gain complete access to the largest collection of worksheets in all subjects!

Members, please log in to download this worksheet.

Not a member? Please sign up to gain complete access.

www.mathworksheets4kids.com

Name : _____

Answer key

Addition Sentence - Thousandths

Regrouping: S1

Ones	Tenths	Hundredths	Thousandths
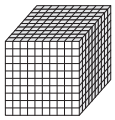	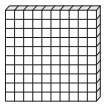	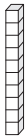	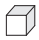

1) 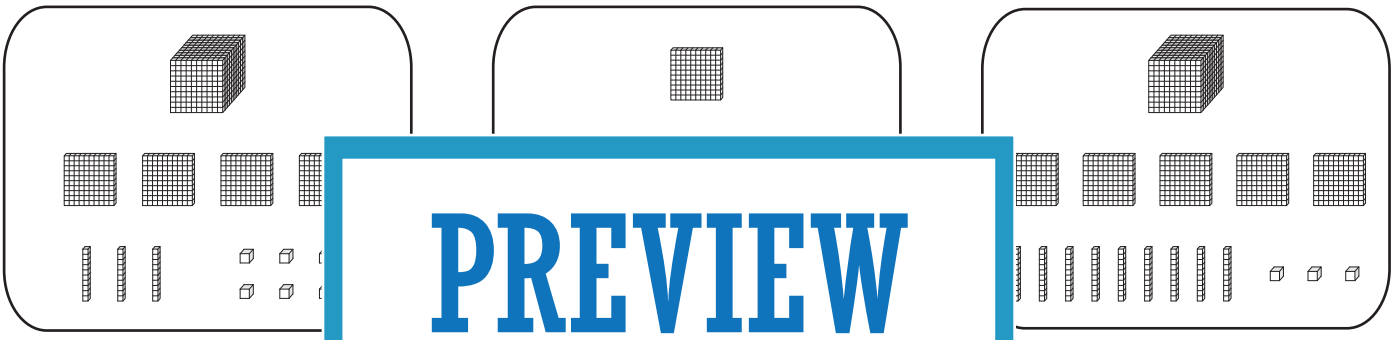

1.436 1.593

2) 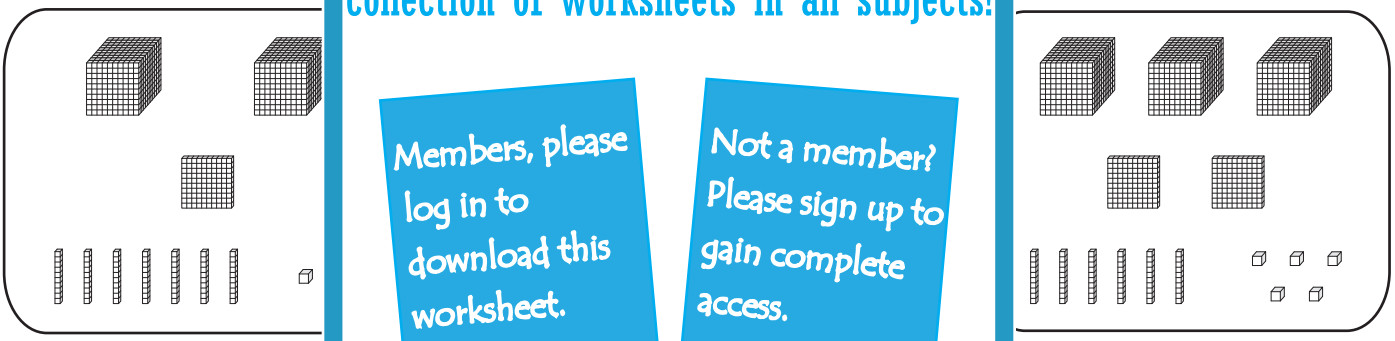

2.172 3.265

3) 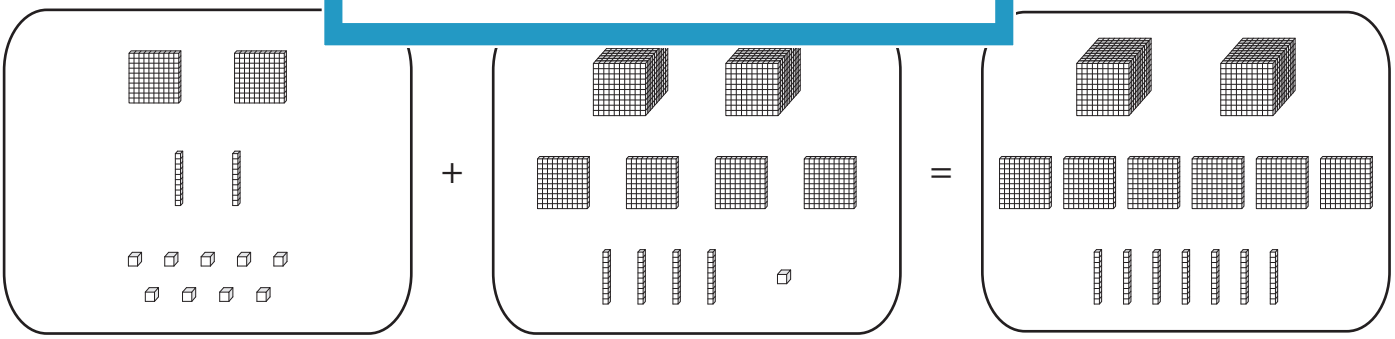

0.229 + 2.441 = 2.67

PREVIEW

Gain complete access to the largest collection of worksheets in all subjects!

Members, please log in to download this worksheet.

Not a member? Please sign up to gain complete access.

www.mathworksheets4kids.com