Name : _____

Addition Sentence - Thousandths

Regrouping: S2

Ones	Tenths	Hundredths	Thousandths
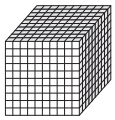	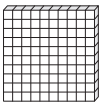	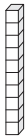	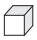

1)

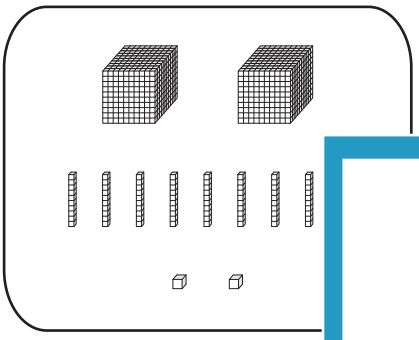

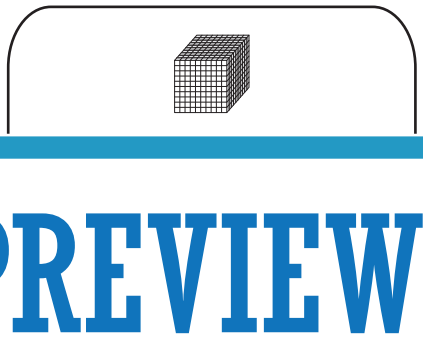

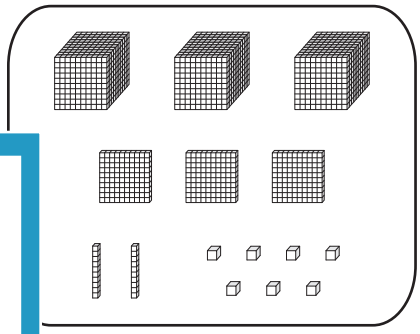

_____ _____

2)

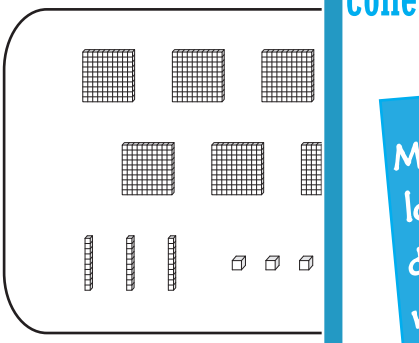

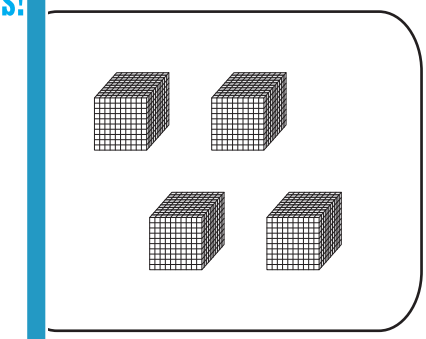

_____ _____

3)

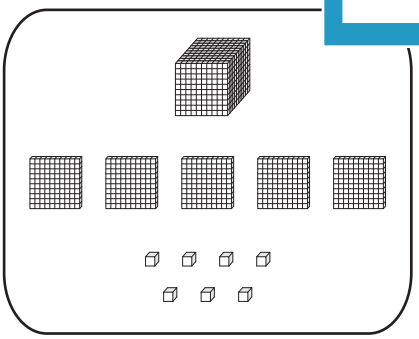

+

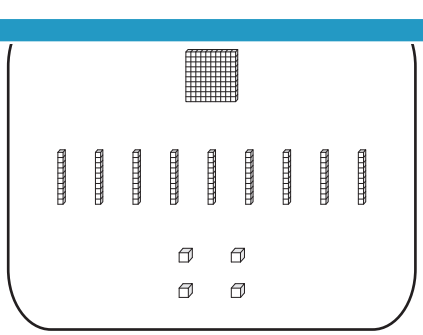

=

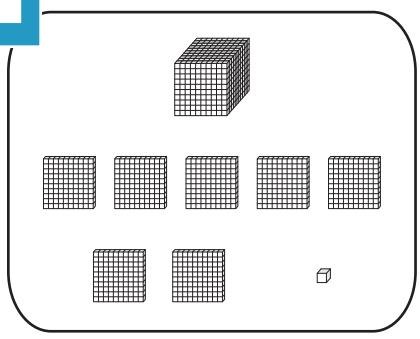

_____ + _____ = _____

PREVIEW

Gain complete access to the largest collection of worksheets in all subjects!

Members, please log in to download this worksheet.

Not a member? Please sign up to gain complete access.

www.mathworksheets4kids.com

Name : _____

Answer key

Addition Sentence - Thousandths

Regrouping: S2

Ones	Tenths	Hundredths	Thousandths
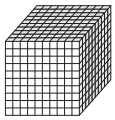	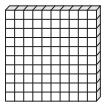	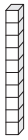	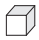

1) 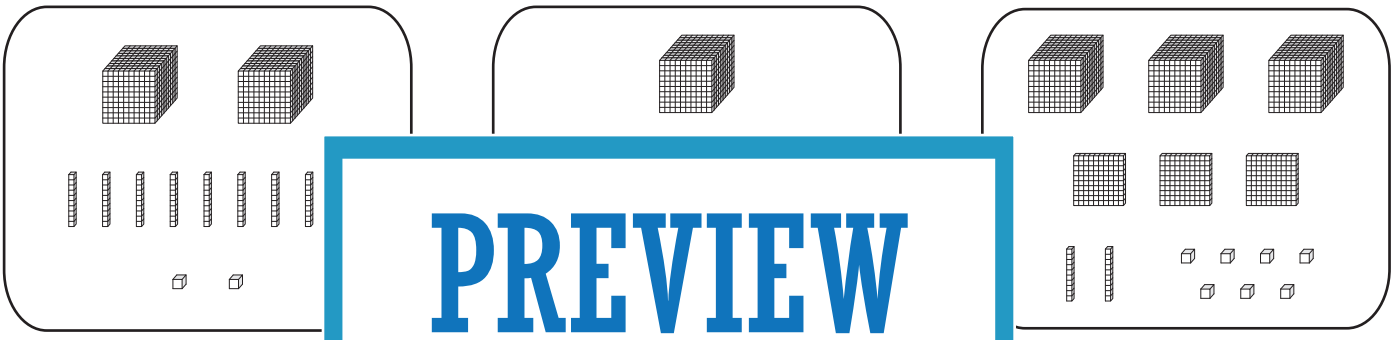

2.092 | 3.327

2) 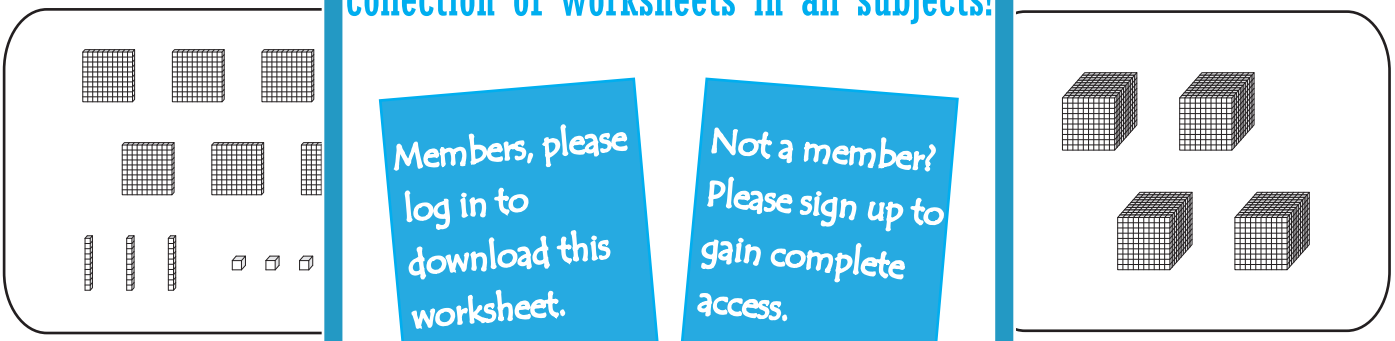

0.634 | 4

3) 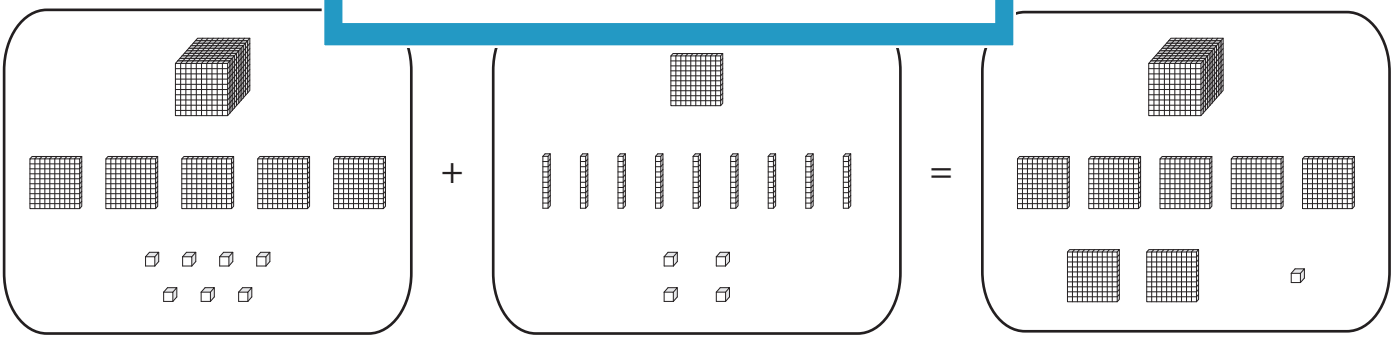

1.507 + 0.194 = 1.701

PREVIEW

Gain complete access to the largest collection of worksheets in all subjects!

Members, please log in to download this worksheet.

Not a member? Please sign up to gain complete access.

www.mathworksheets4kids.com