Name : _____

Decimal Addition - Hundredths

Regrouping: S1

Tens	Ones	Tenths	Hundredths
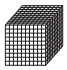	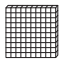		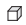

1) 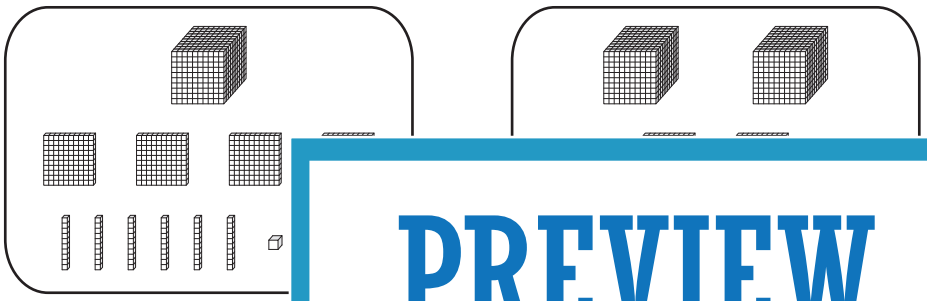 _____

2) 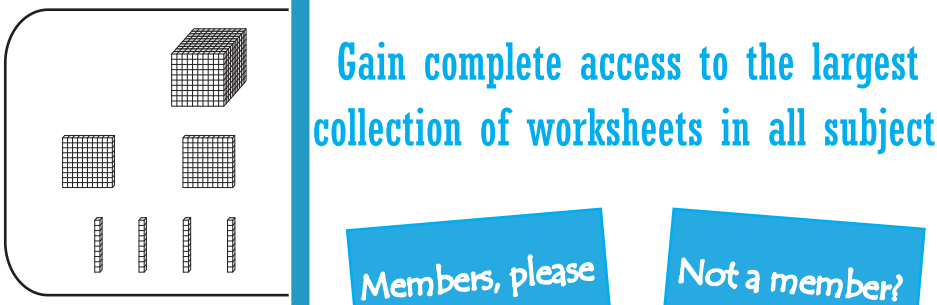 _____

3) 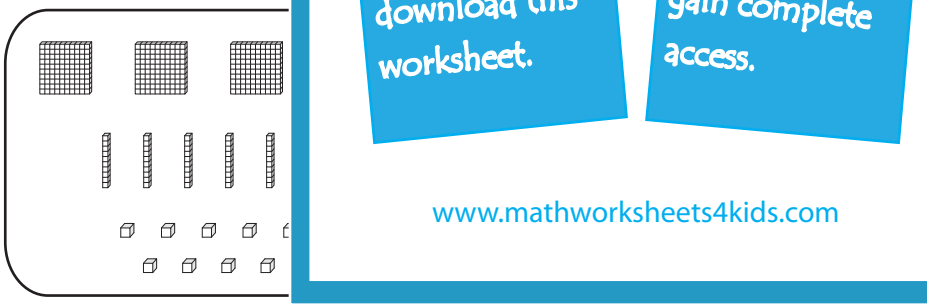 _____

4) 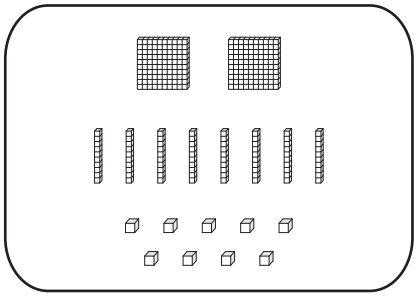 + 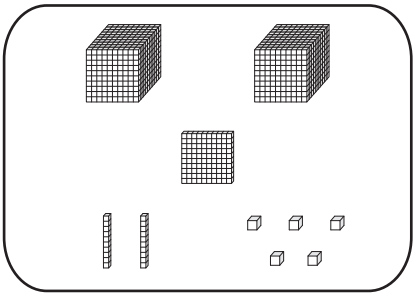 = _____

PREVIEW

Gain complete access to the largest collection of worksheets in all subjects!

Members, please log in to download this worksheet.

Not a member? Please sign up to gain complete access.

www.mathworksheets4kids.com

Name : _____

Answer key

Decimal Addition - Hundredths

Regrouping: S1

Tens	Ones	Tenths	Hundredths
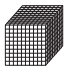	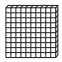		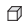

1) 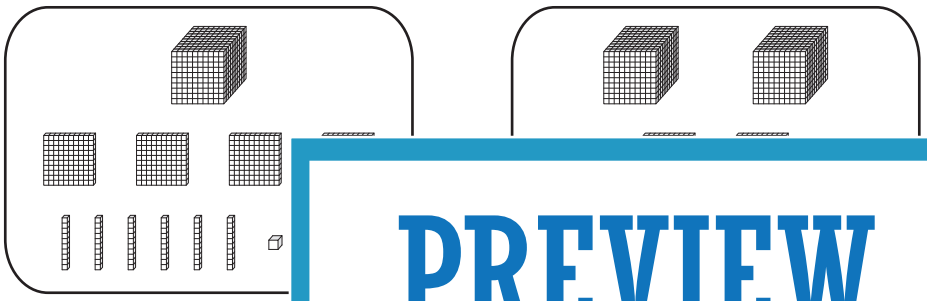 **37**

2) 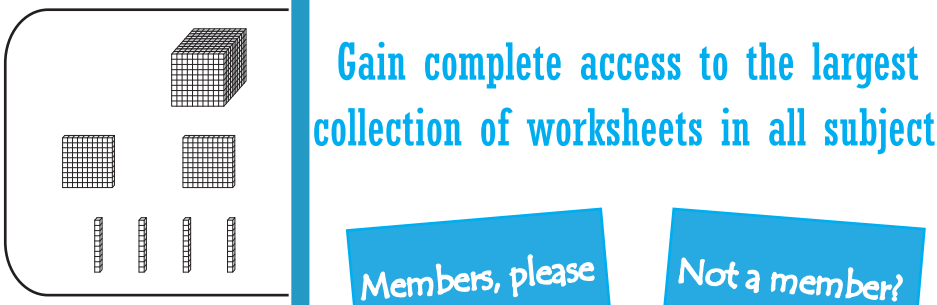 **15.35**

3) 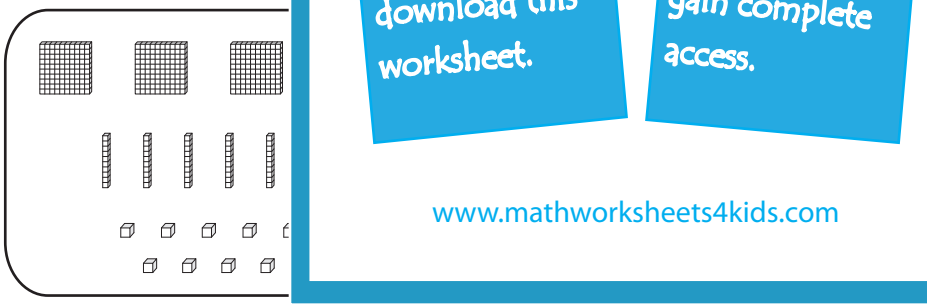 **8.46**

4) 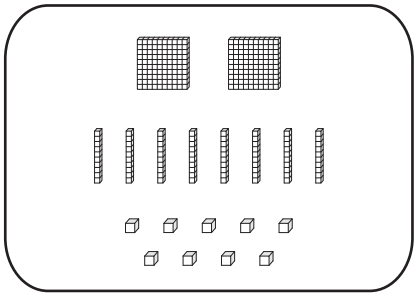 + 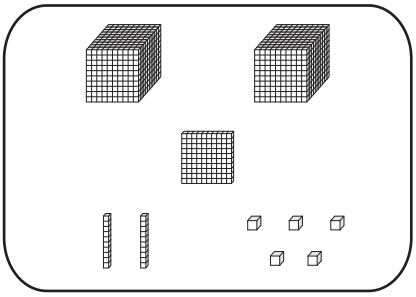 = **24.14**

PREVIEW

Gain complete access to the largest collection of worksheets in all subjects!

Members, please log in to download this worksheet.

Not a member? Please sign up to gain complete access.

www.mathworksheets4kids.com