Name : _____

Decimal Addition - Hundredths

Regrouping: S2

Tens	Ones	Tenths	Hundredths

1) _____

2) _____

3) _____

4) + = _____

PREVIEW

Gain complete access to the largest collection of worksheets in all subjects!

Members, please log in to download this worksheet.

Not a member? Please sign up to gain complete access.

www.mathworksheets4kids.com

Name : _____

Answer key

Decimal Addition - Hundredths

Regrouping: S2

Tens	Ones	Tenths	Hundredths

1) 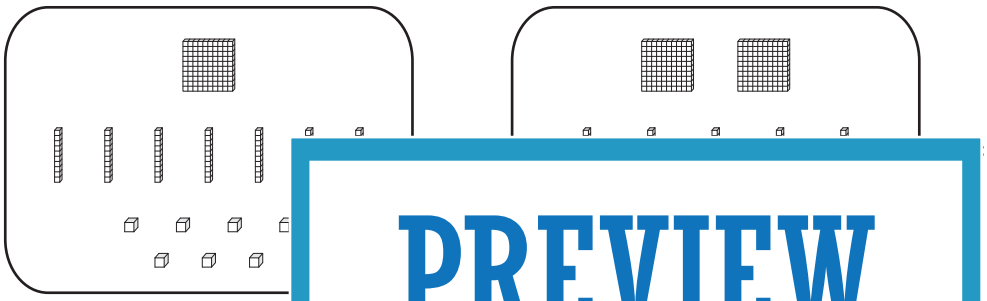 **4.32**

2) 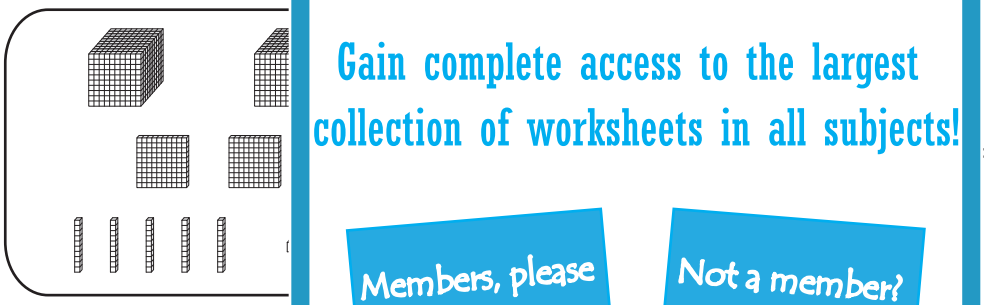 **33.26**

3) 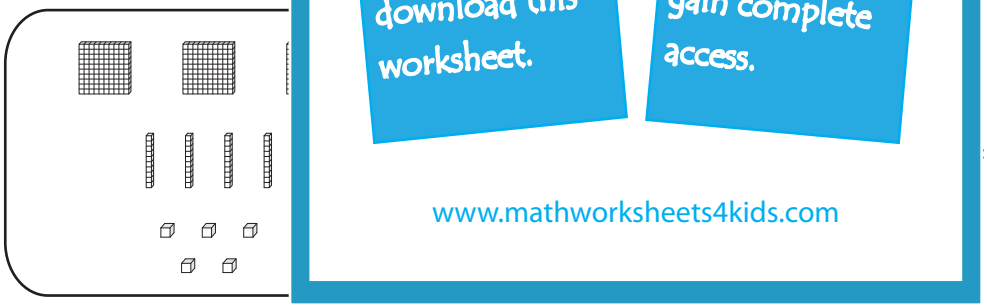 **26.52**

4) 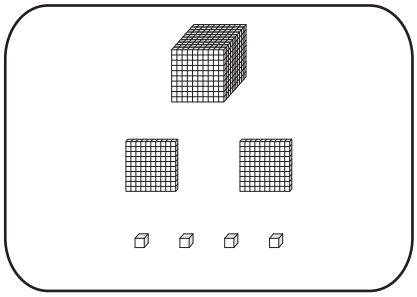 + 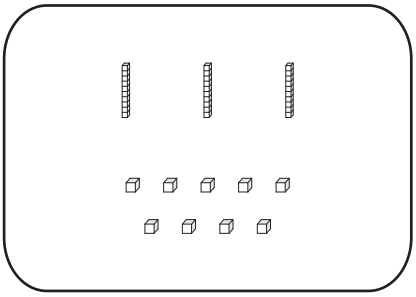 = **12.43**

PREVIEW

Gain complete access to the largest collection of worksheets in all subjects!

Members, please log in to download this worksheet.

Not a member? Please sign up to gain complete access.

www.mathworksheets4kids.com