Name : _____

Decimal Addition - Tenths

Regrouping: S3

Tens	Ones	Tenths

1) 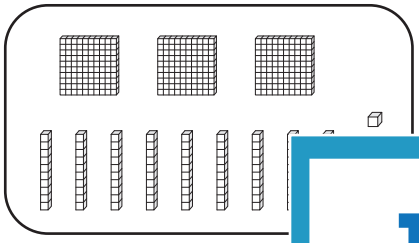 + 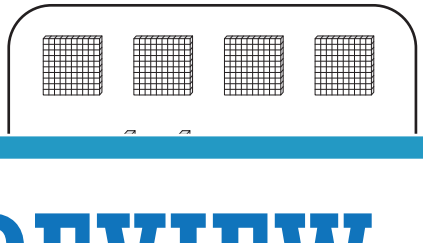 = _____

2) 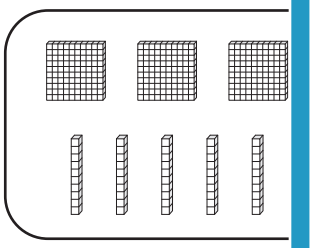 _____

3) 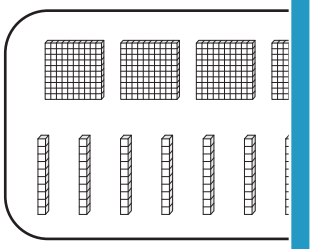 _____

4) 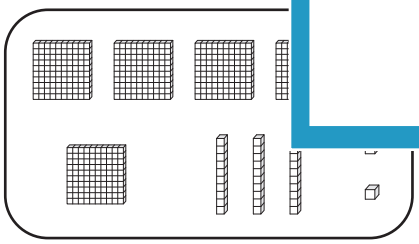 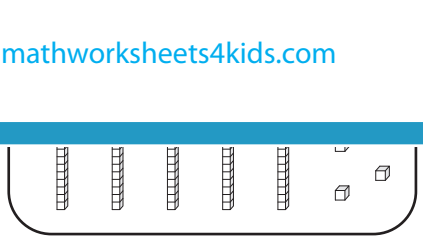 _____

5) 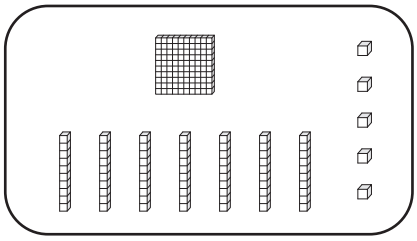 + 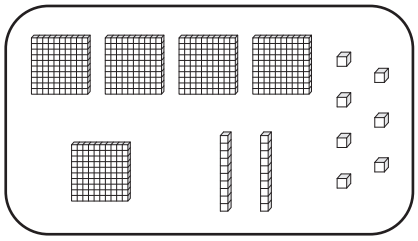 = _____

PREVIEW

Gain complete access to the largest collection of worksheets in all subjects!

Members, please log in to download this worksheet.

Not a member? Please sign up to gain complete access.

www.mathworksheets4kids.com

Name : _____

Answer key

Decimal Addition - Tenths

Regrouping: S3

Tens	Ones	Tenths

1) 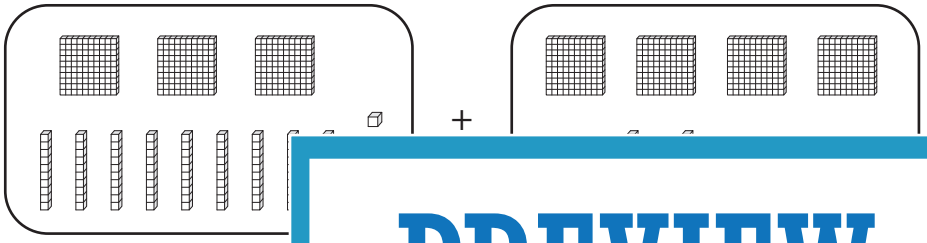 = **81.3**

2) 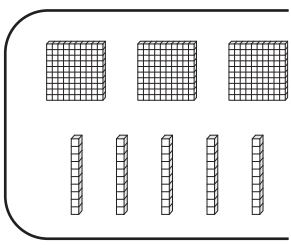 **49.2**

3) 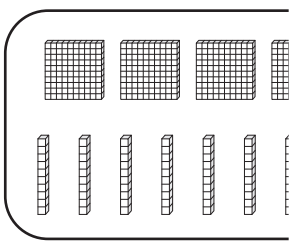 **58.4**

4) 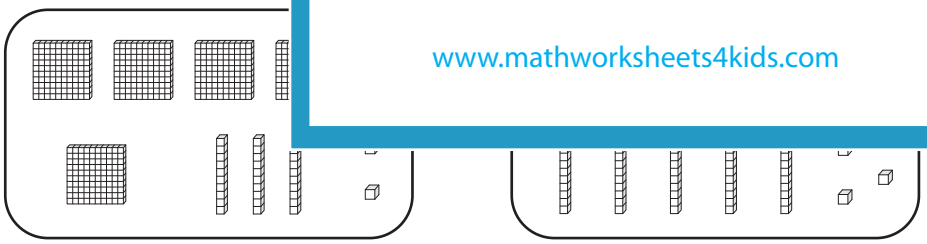 **63.1**

5) 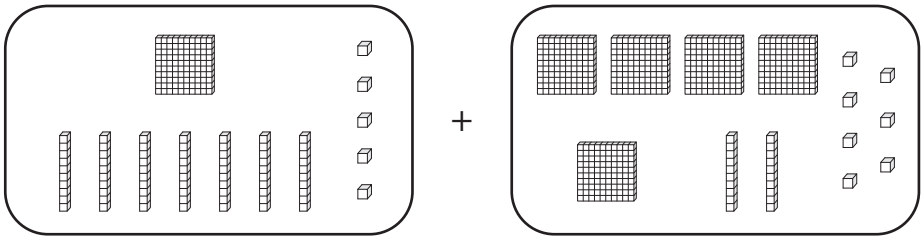 = **70.2**

PREVIEW

Gain complete access to the largest collection of worksheets in all subjects!

Members, please log in to download this worksheet.

Not a member? Please sign up to gain complete access.

www.mathworksheets4kids.com