Name : _____

Decimal Addition - Thousandths

Regrouping: S1

Ones	Tenths	Hundredths	Thousandths
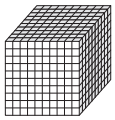	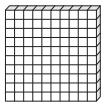	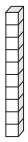	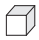

1) 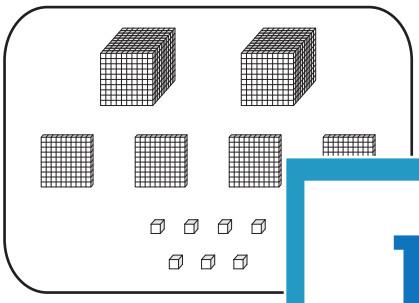 + 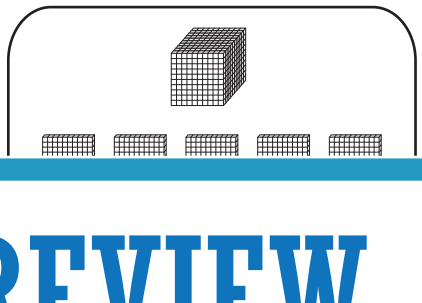 = _____

2) 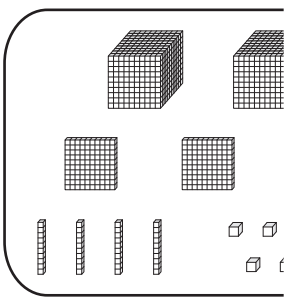 = _____

3) 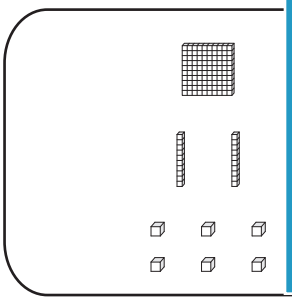 = _____

4) 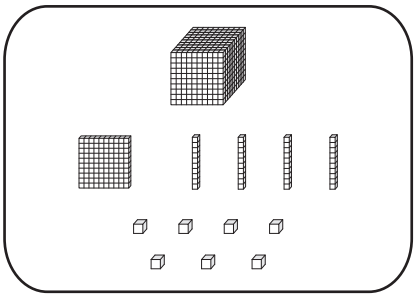 + 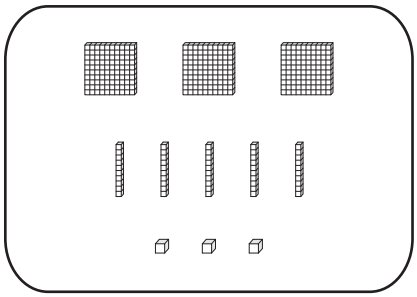 = _____

PREVIEW

Gain complete access to the largest collection of worksheets in all subjects!

Members, please log in to download this worksheet.

Not a member? Please sign up to gain complete access.

www.mathworksheets4kids.com

Name : _____

Answer key

Decimal Addition - Thousandths

Regrouping: S1

Ones	Tenths	Hundredths	Thousandths
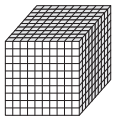	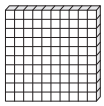	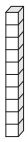	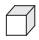

1) 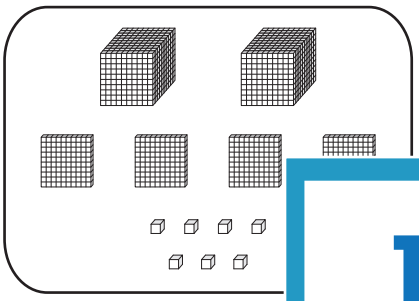 + 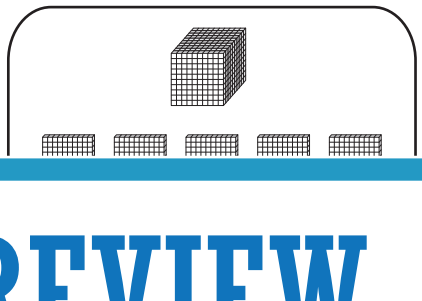 = 3.965

2) 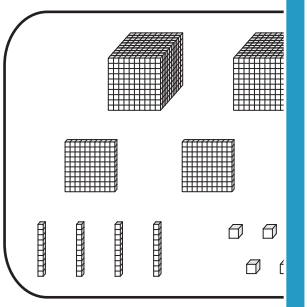 = 4.754

3) 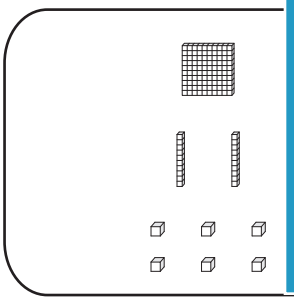 = 2.282

4) 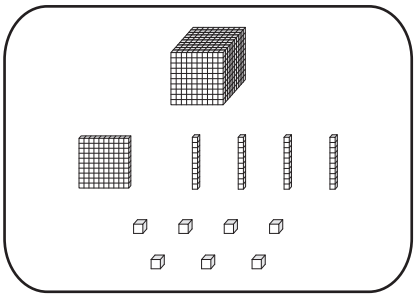 + 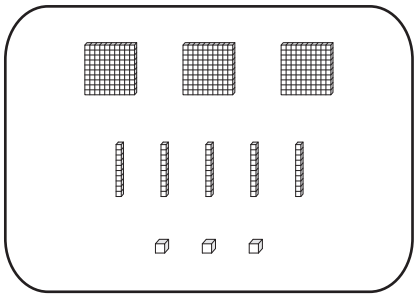 = 1.5

PREVIEW

Gain complete access to the largest collection of worksheets in all subjects!

Members, please log in to download this worksheet.

Not a member? Please sign up to gain complete access.

www.mathworksheets4kids.com