Name : _____

Multiplying Whole numbers by Decimals

Sheet 1

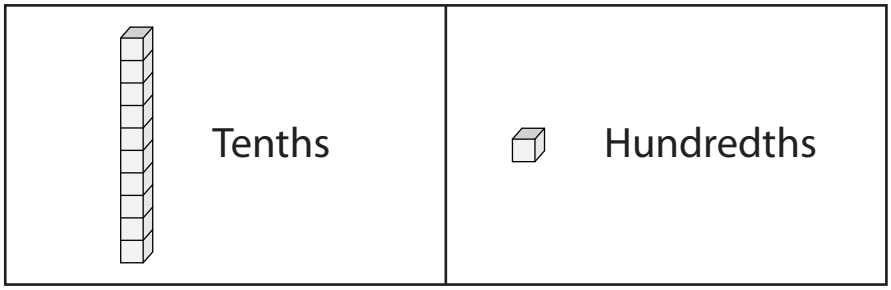

Find the product using the visual models.

1)

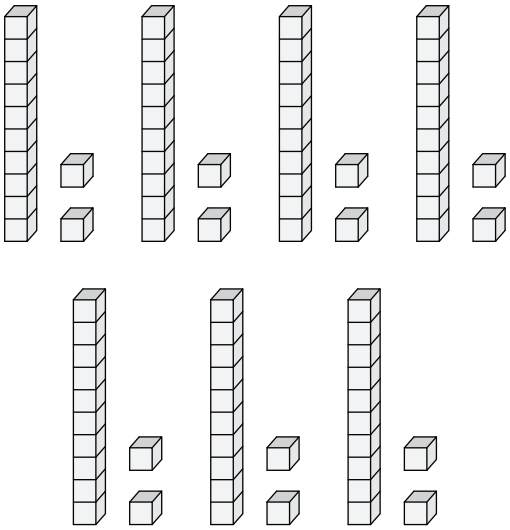

7 × 0.12 = _____

2)

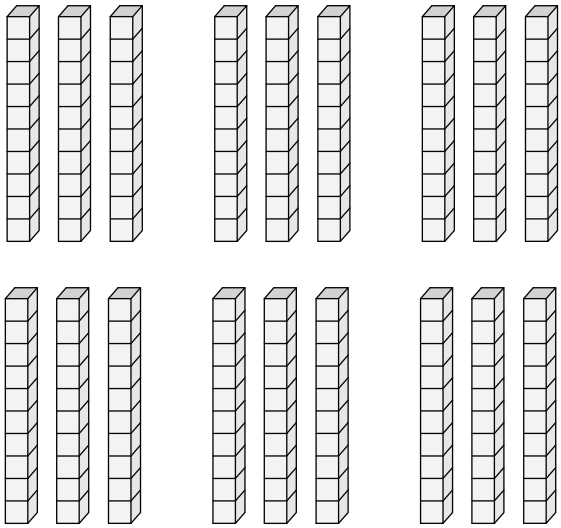

6 × 0.3 = _____

3)

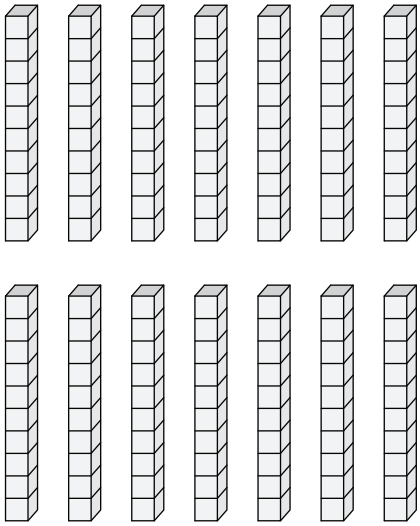

2 × 0.7 = _____

4)

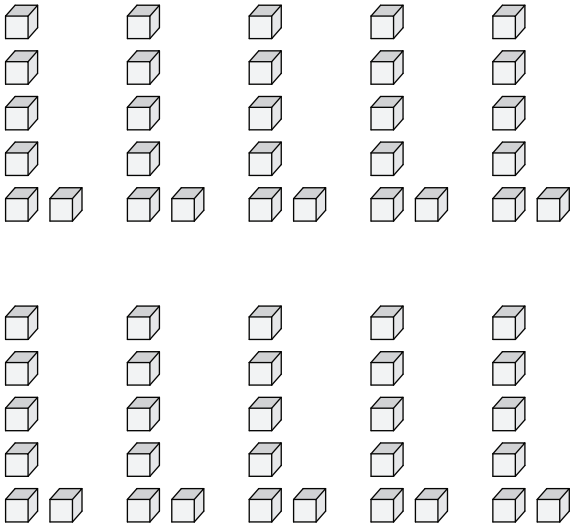

10 × 0.06 = _____

Name : _____

Answer Key

Multiplying Whole numbers by Decimals

Sheet 1

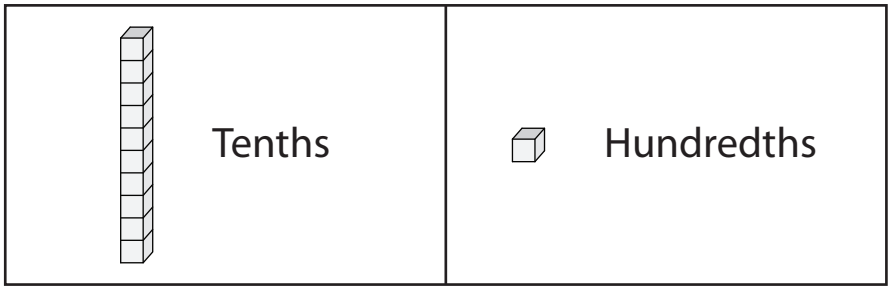

Find the product using the visual models.

1)

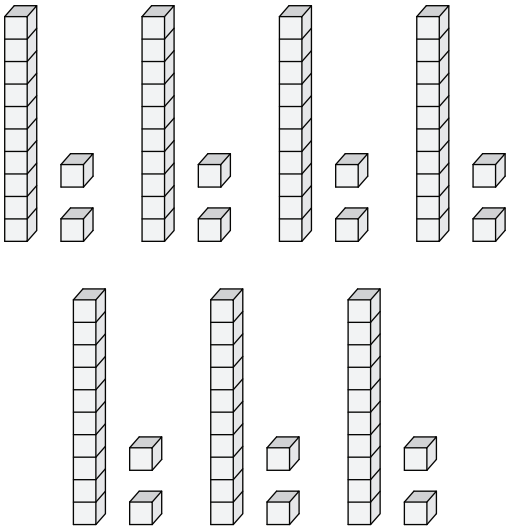

$7 \times 0.12 =$ **0.84**

2)

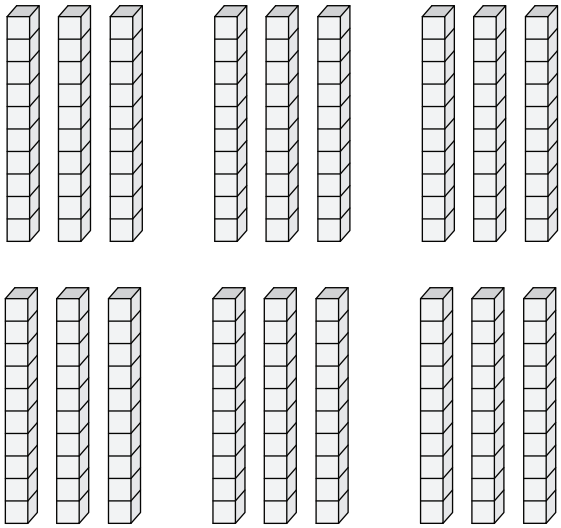

$6 \times 0.3 =$ **1.8**

3)

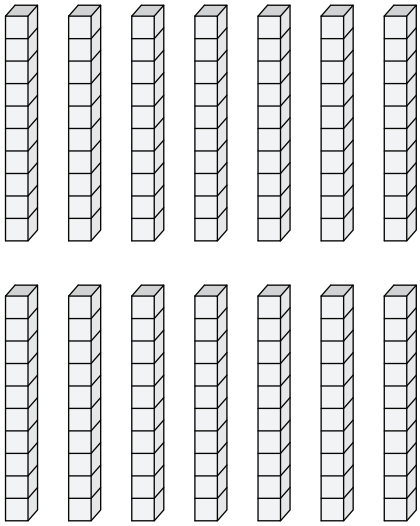

$2 \times 0.7 =$ **1.4**

4)

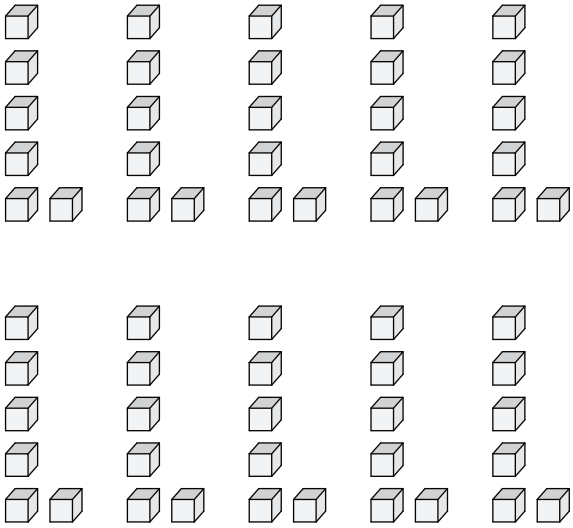

$10 \times 0.06 =$ **0.6**