Name : _____

# Decimal Subtraction - Thousandths

No regrouping: S2

| Ones | Tenths | Hundredths | Thousandths |
|---|---|---|---|
| 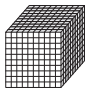 | 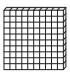 | 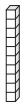 | 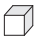 |

1) 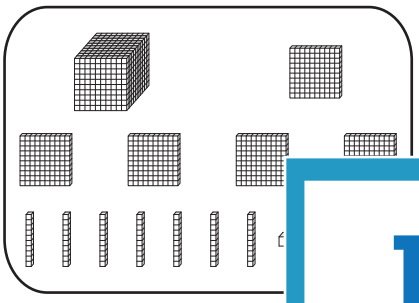 – 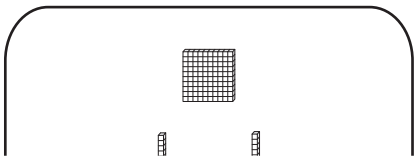 = _____

2) 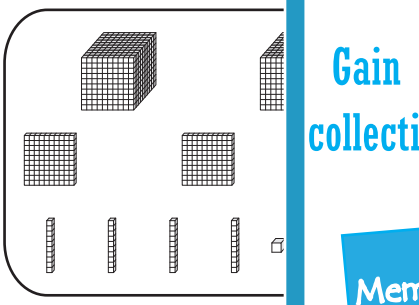 = _____

3) 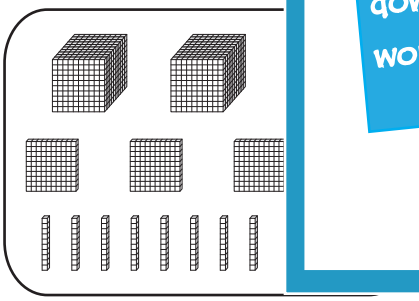 = _____

4) 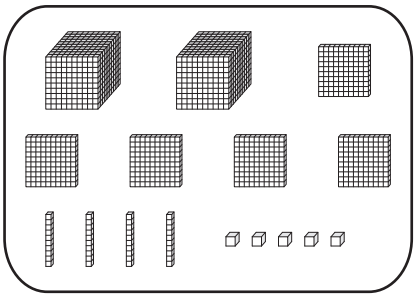 – 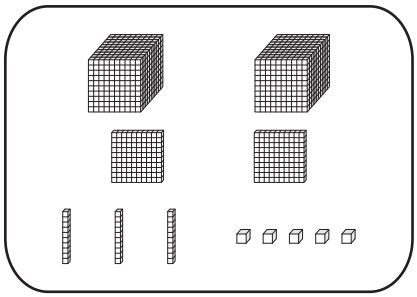 = _____

PREVIEW

Gain complete access to the largest collection of worksheets in all subjects!

Members, please log in to download this worksheet.

Not a member? Please sign up to gain complete access.

www.mathworksheets4kids.com

Name : _____

**Answer key**

# Decimal Subtraction - Thousandths

No regrouping: S2

| Ones | Tenths | Hundredths | Thousandths |
|---|---|---|---|
| 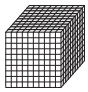 | 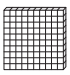 | 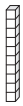 | 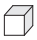 |

1) 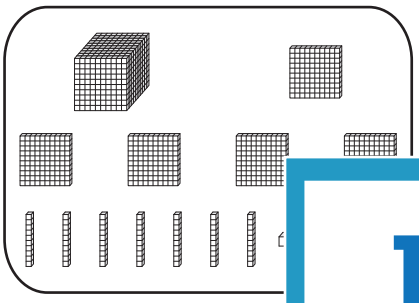 – 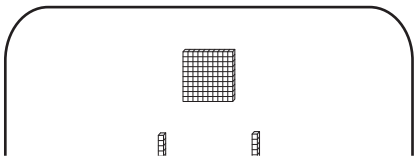 = **1.451**

2) 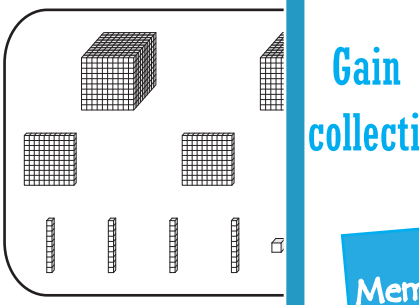 = **1.031**

3) 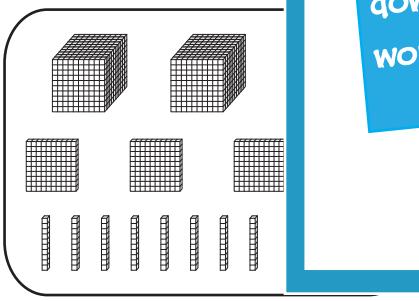 = **3.342**

4) 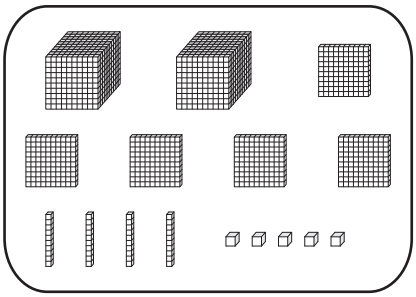 – 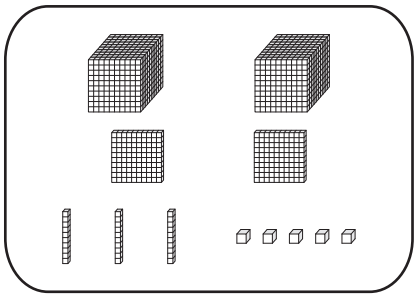 = **0.31**

PREVIEW

Gain complete access to the largest collection of worksheets in all subjects!

Members, please log in to download this worksheet.

Not a member? Please sign up to gain complete access.

www.mathworksheets4kids.com