Name : _____

Decimal Subtraction - Thousandths

Regrouping: S4

Ones	Tenths	Hundredths	Thousandths
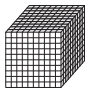	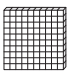	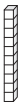	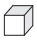

1) 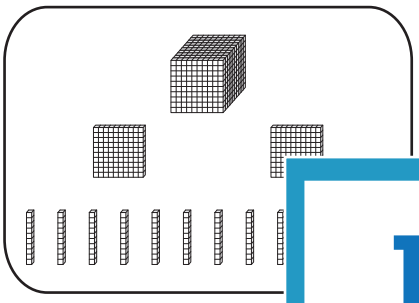 – 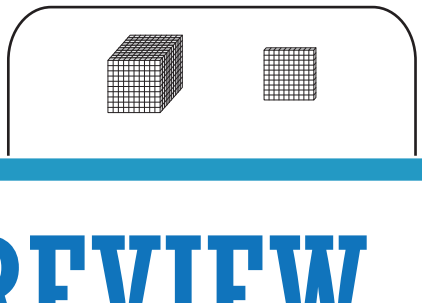 = _____

2) 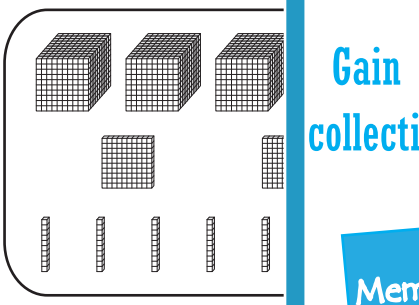 = _____

3) 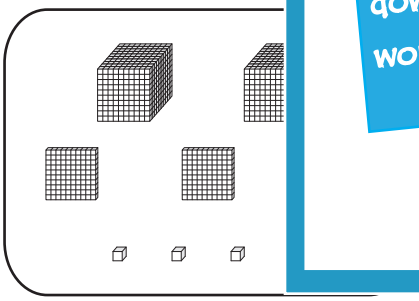 = _____

4) 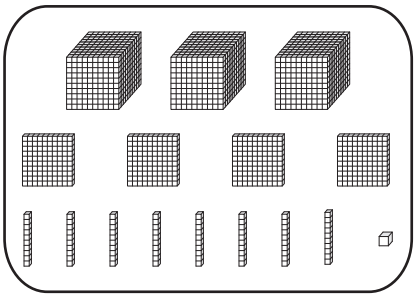 – 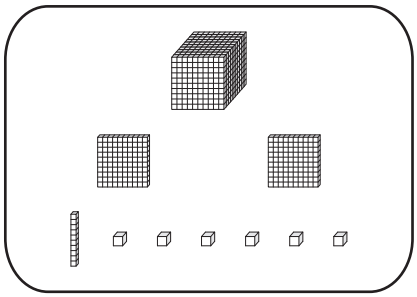 = _____

PREVIEW

Gain complete access to the largest collection of worksheets in all subjects!

Members, please log in to download this worksheet.

Not a member? Please sign up to gain complete access.

www.mathworksheets4kids.com

Name : _____

Answer key

Decimal Subtraction - Thousandths

Regrouping: S4

Ones	Tenths	Hundredths	Thousandths
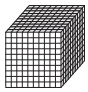	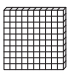	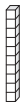	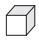

1) 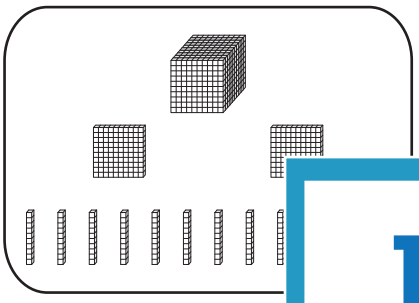 – 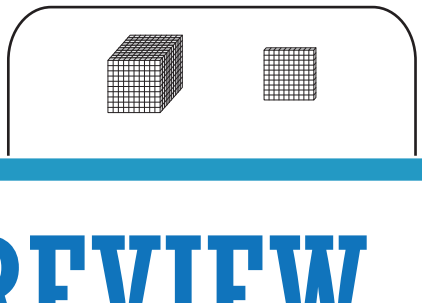 = **0.149**

2) 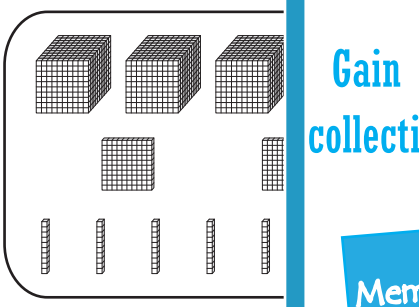 = **1.769**

3) 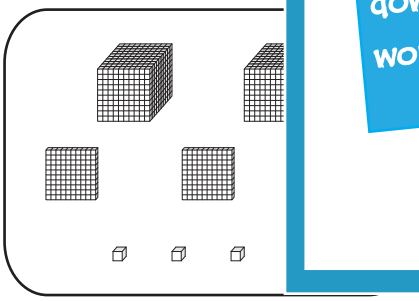 = **1.983**

4) 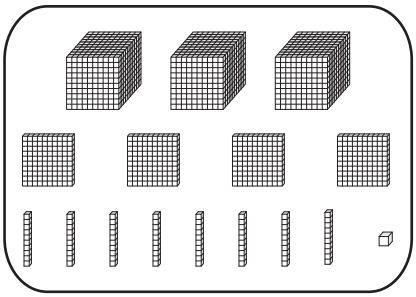 – 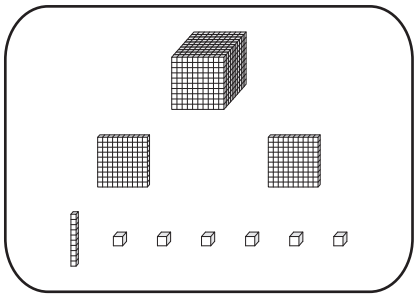 = **2.265**

PREVIEW

Gain complete access to the largest collection of worksheets in all subjects!

Members, please log in to download this worksheet.

Not a member? Please sign up to gain complete access.

www.mathworksheets4kids.com