Name : _____

Subtraction Sentence - Tenths

No regrouping: S3

Tens	Ones	Tenths
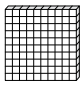	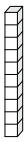	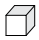

1) 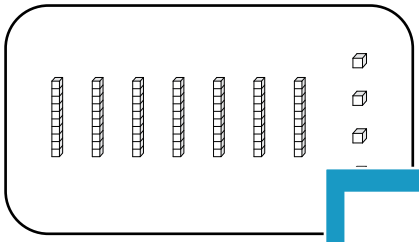 – 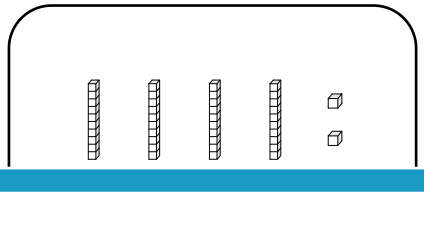 = 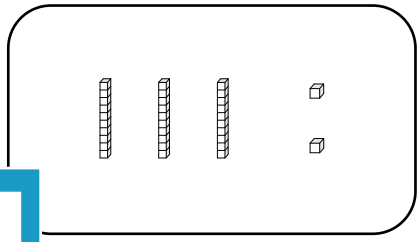

_____ _____

2) 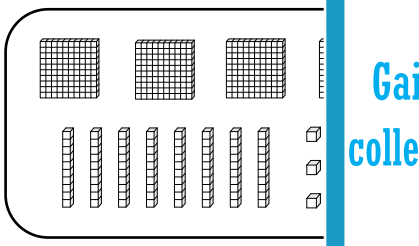 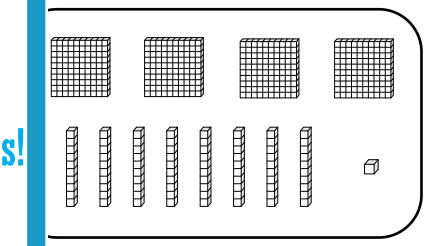

_____ _____

3) 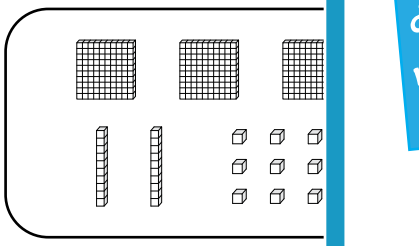 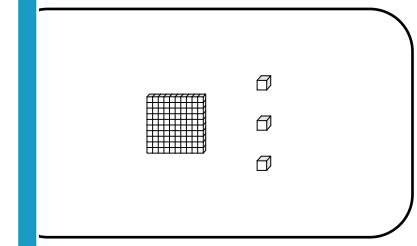

_____ _____ _____

4) 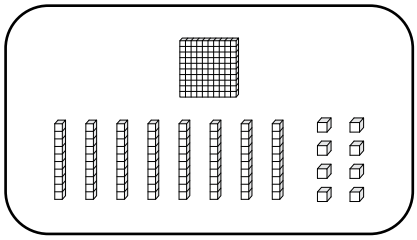 – 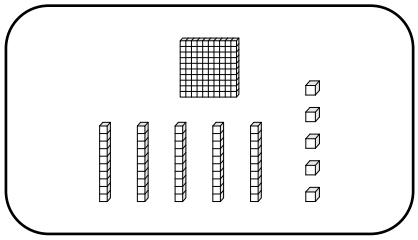 = 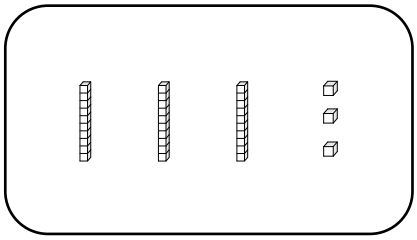

_____ – _____ = _____

PREVIEW

Gain complete access to the largest collection of worksheets in all subjects!

Members, please log in to download this worksheet.

Not a member? Please sign up to gain complete access.

www.mathworksheets4kids.com

Name : _____

Answer key

Subtraction Sentence - Tenths

No regrouping: S3

Tens	Ones	Tenths
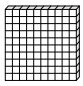	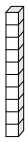	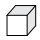

1) 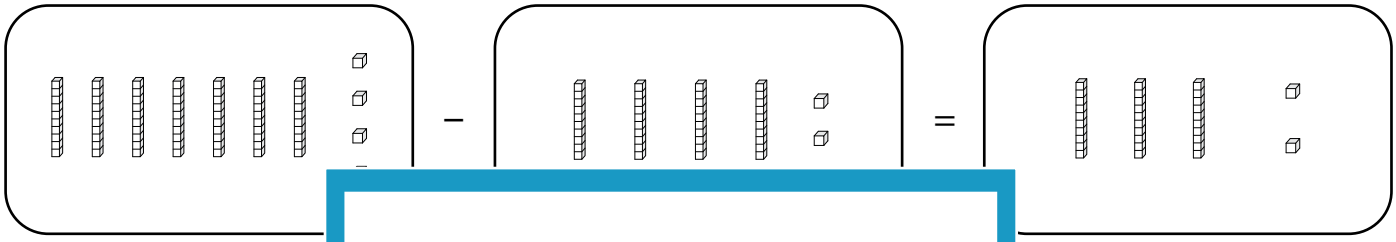 – =

7.4 _____ 3.2 _____

2) 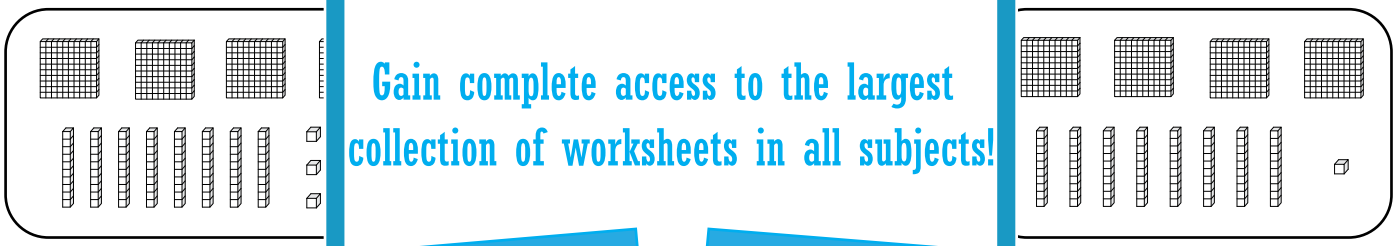

48.5 _____ 48.1 _____

3) 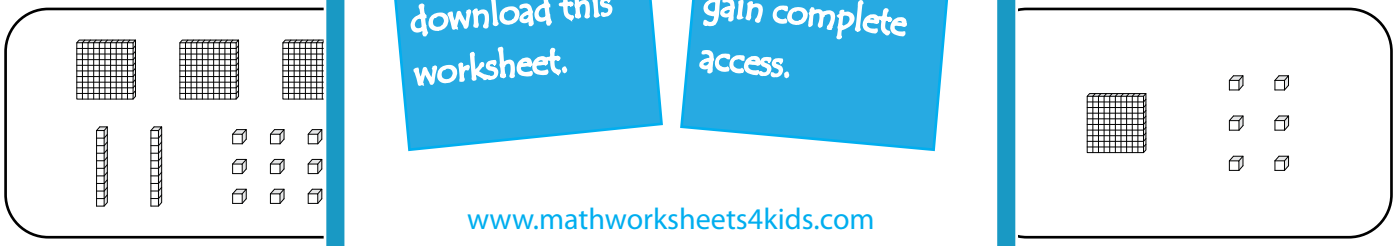

32.9 _____ _____ 10.6 _____

4) 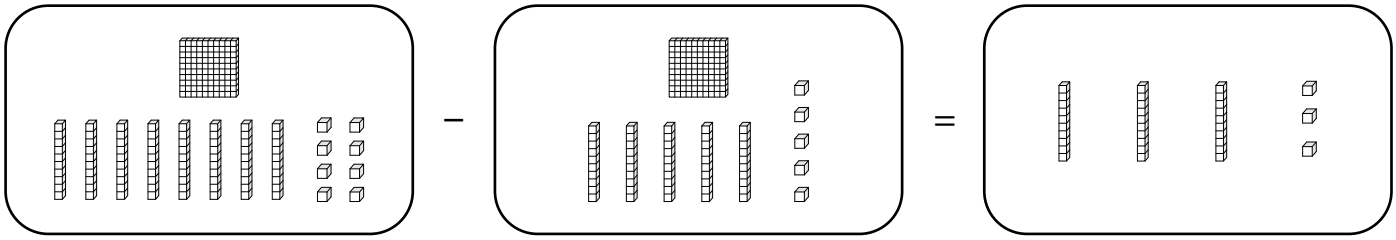

18.8 _____ – 15.5 _____ = 3.3 _____

PREVIEW

Gain complete access to the largest collection of worksheets in all subjects!

Members, please log in to download this worksheet.

Not a member? Please sign up to gain complete access.

www.mathworksheets4kids.com