Name : _____

Subtraction Sentence - Thousandths

No regrouping: S3

Ones	Tenths	Hundredths	Thousandths
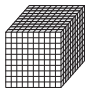	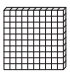	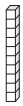	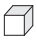

1)

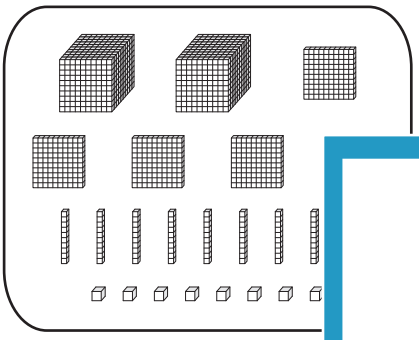

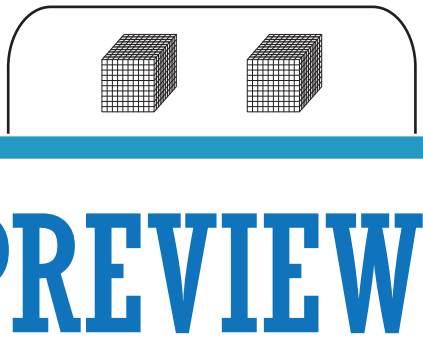

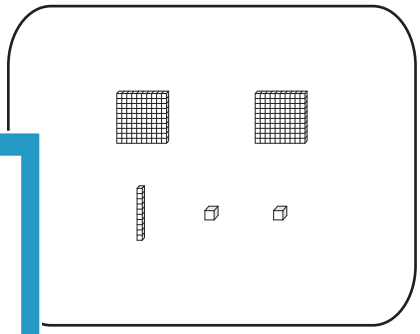

_____ _____

2)

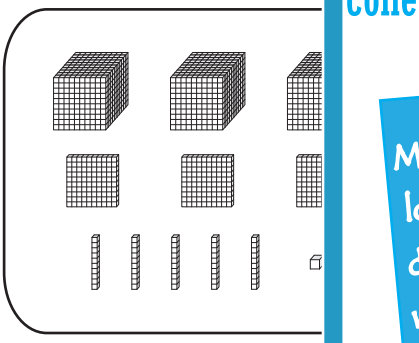

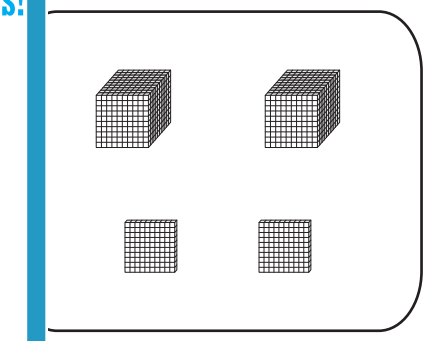

_____ _____

3)

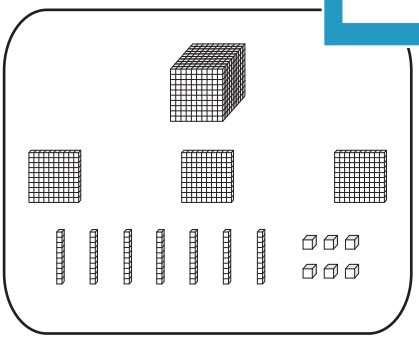

–

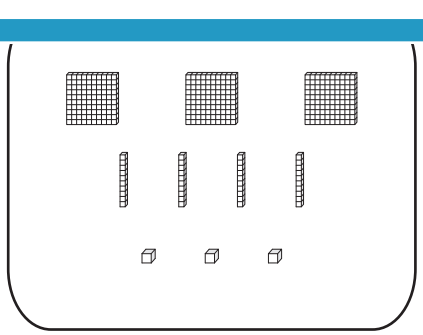

=

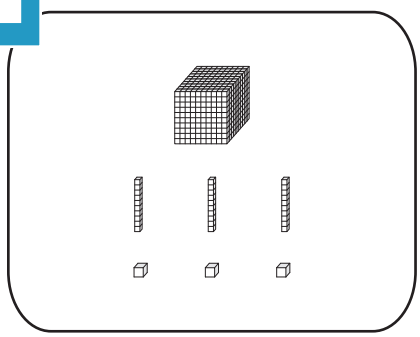

_____ – _____ = _____

PREVIEW

Gain complete access to the largest collection of worksheets in all subjects!

Members, please log in to download this worksheet.

Not a member? Please sign up to gain complete access.

www.mathworksheets4kids.com

Name : _____

Answer key

Subtraction Sentence - Thousandths

No regrouping: S3

Ones	Tenths	Hundredths	Thousandths
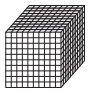	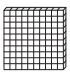	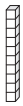	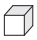

1) 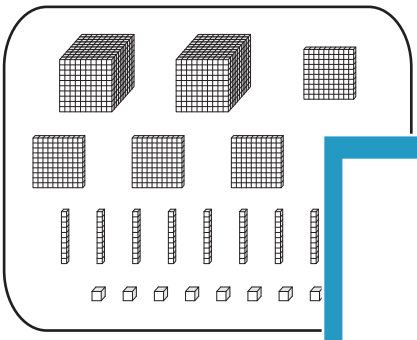 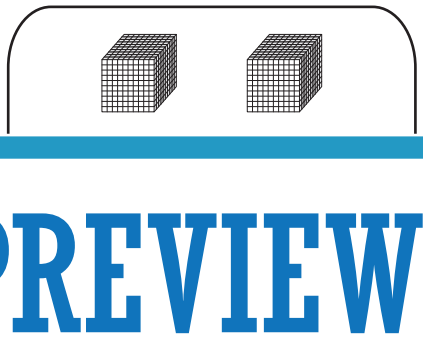 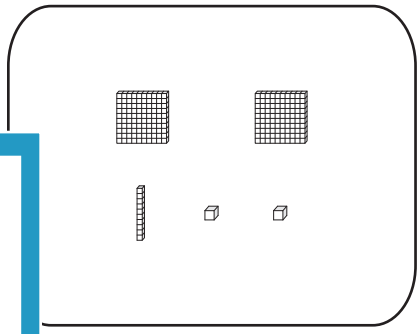

2.598 _____ _____ 0.212

2) 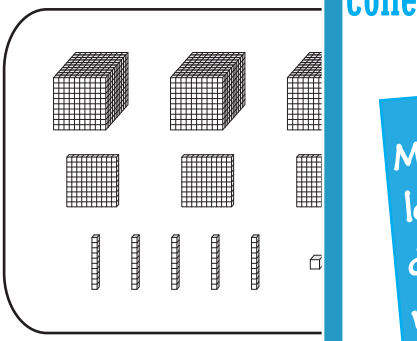 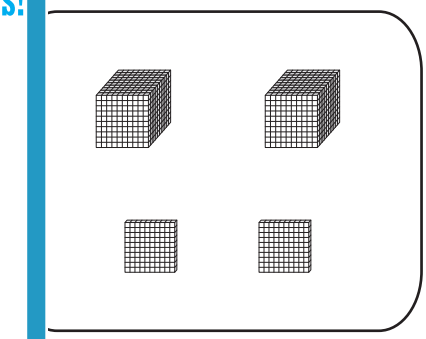

3.351 _____ _____ 2.2

3) 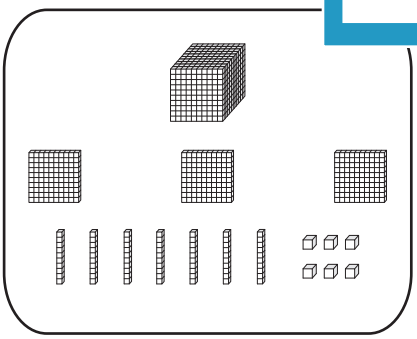 – 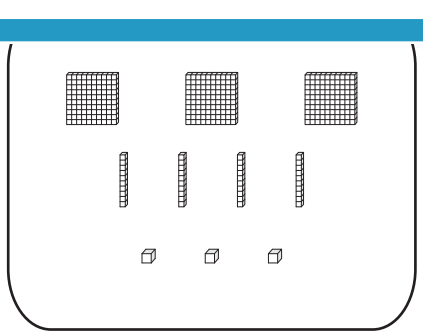 = 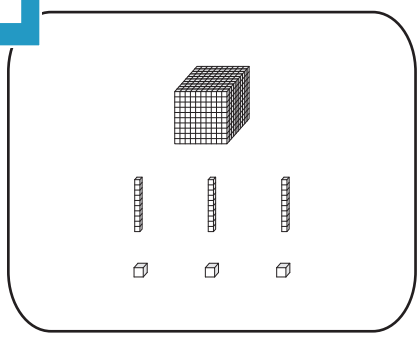

1.376 _____ – 0.343 _____ = 1.033 _____

PREVIEW

Gain complete access to the largest collection of worksheets in all subjects!

Members, please log in to download this worksheet.

Not a member? Please sign up to gain complete access.

www.mathworksheets4kids.com