Name : _____

Subtraction Sentence - Hundredths

Regrouping: S2

Tens	Ones	Tenths	Hundredths

1)

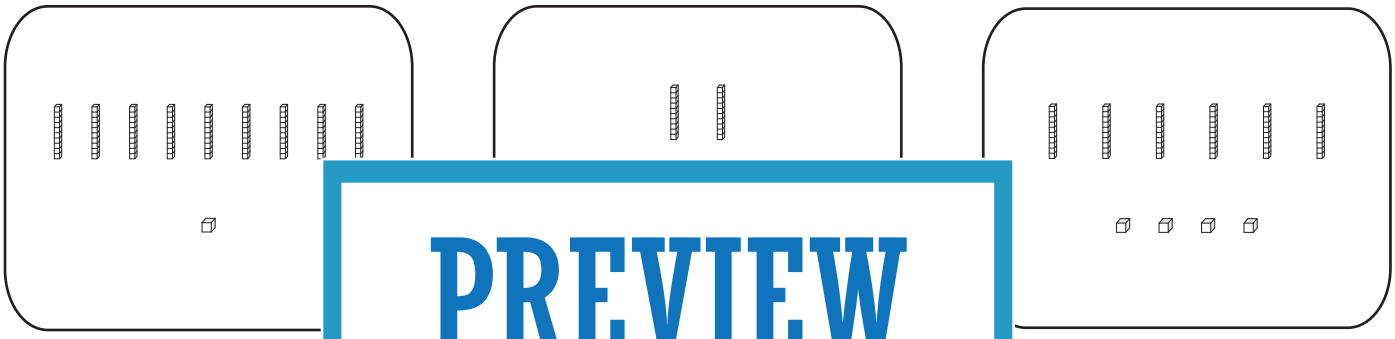

_____

2)

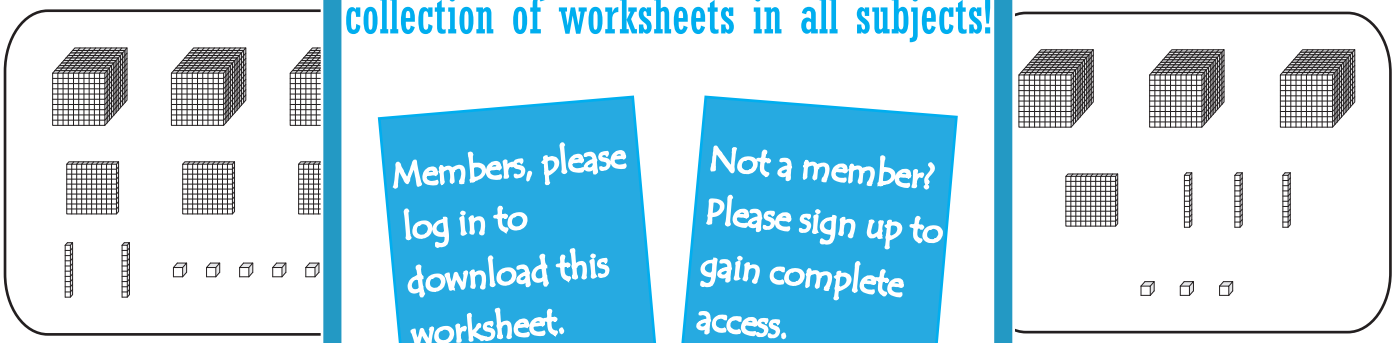

_____

3)

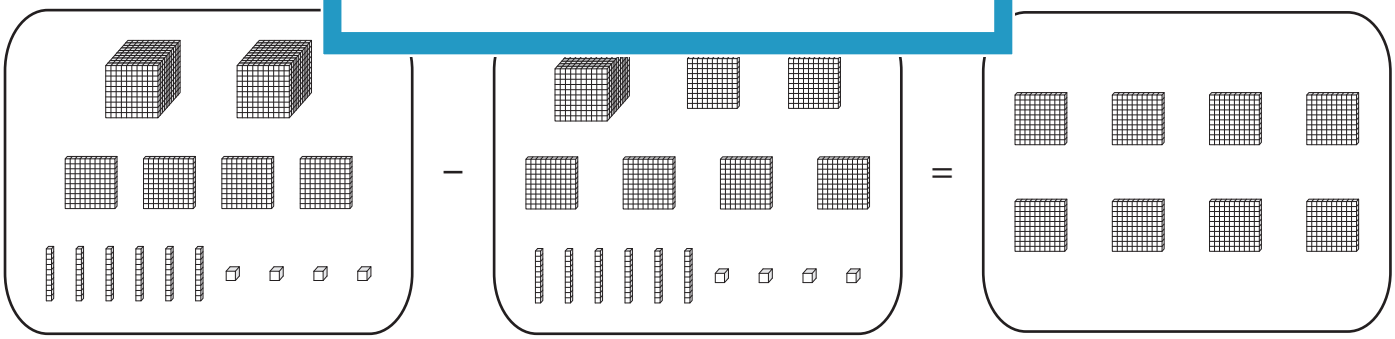

_____ – _____ = _____

PREVIEW

Gain complete access to the largest collection of worksheets in all subjects!

Members, please log in to download this worksheet.

Not a member? Please sign up to gain complete access.

www.mathworksheets4kids.com

Name : _____

Answer key

Subtraction Sentence - Hundredths

Regrouping: S2

Tens	Ones	Tenths	Hundredths

1)

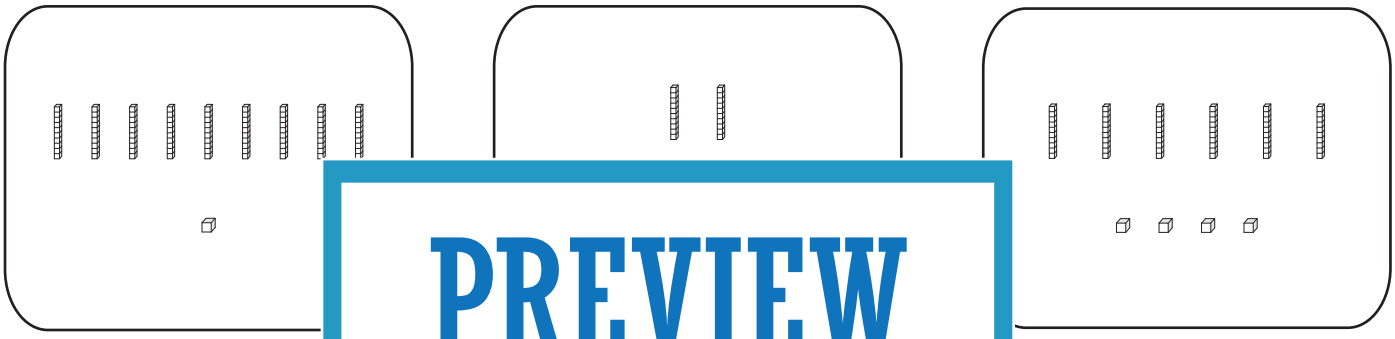

0.91 **0.64**

2)

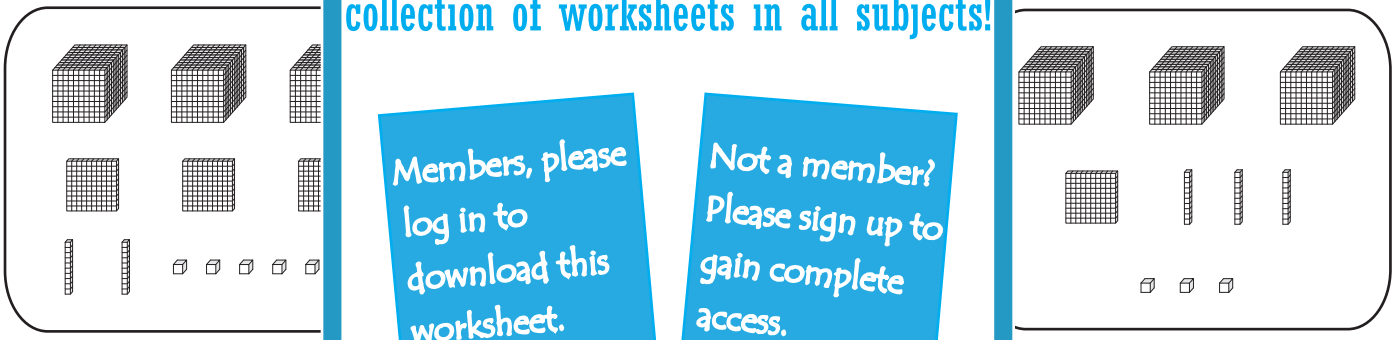

33.26 **31.33**

3)

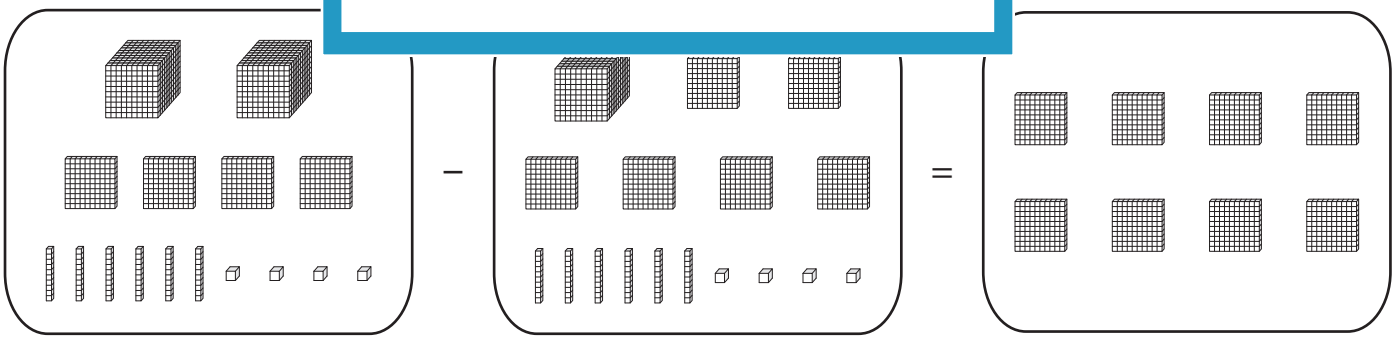

24.64 – **16.64** = **8**

PREVIEW

Gain complete access to the largest collection of worksheets in all subjects!

Members, please log in to download this worksheet.

Not a member? Please sign up to gain complete access.

www.mathworksheets4kids.com