Name : _____

Subtraction Sentence - Hundredths

Regrouping: S3

Tens	Ones	Tenths	Hundredths
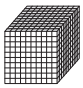	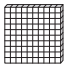	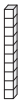	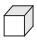

1)

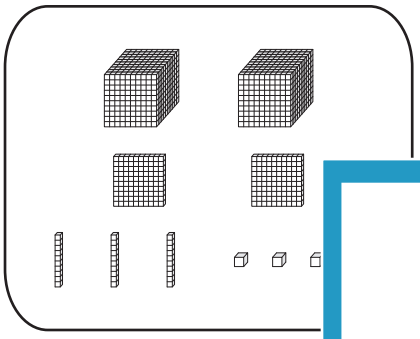

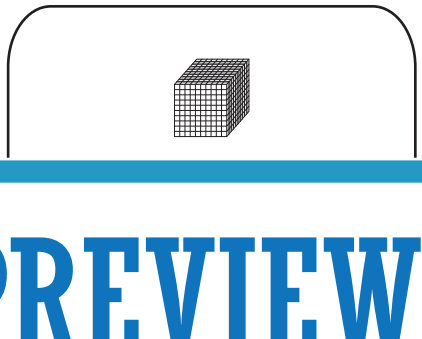

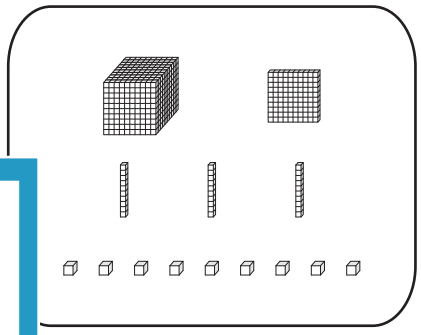

_____ _____

2)

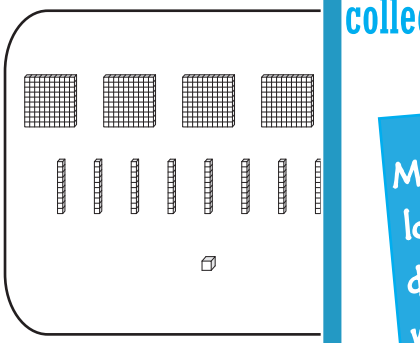

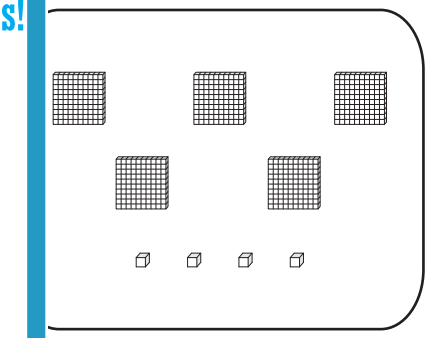

_____ _____

3)

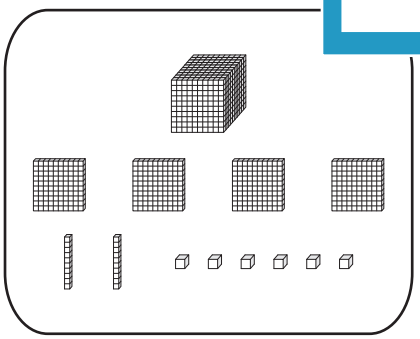

–

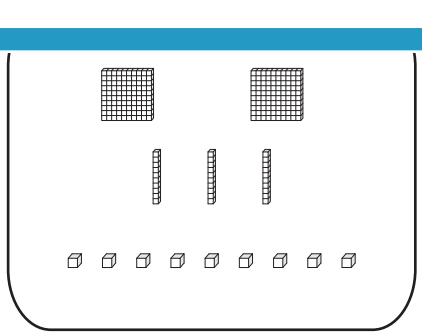

=

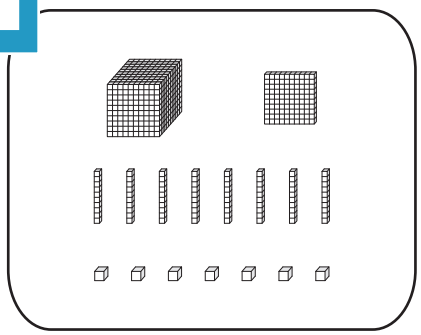

_____ – _____ = _____

PREVIEW

Gain complete access to the largest collection of worksheets in all subjects!

Members, please log in to download this worksheet.

Not a member? Please sign up to gain complete access.

www.mathworksheets4kids.com

Name : _____

Answer key

Subtraction Sentence - Hundredths

Regrouping: S3

Tens	Ones	Tenths	Hundredths
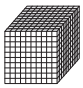	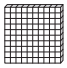	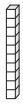	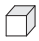

1)

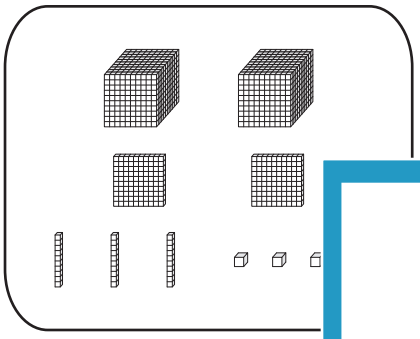

22.34

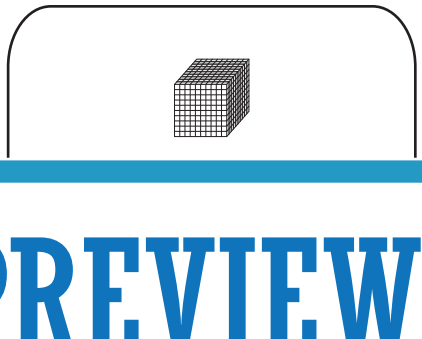

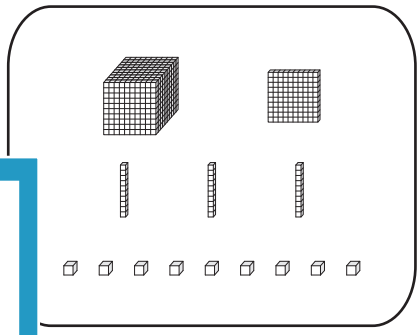

11.39

2)

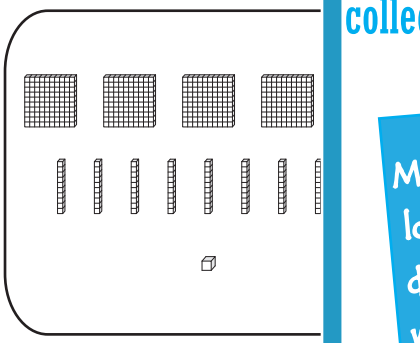

5.91

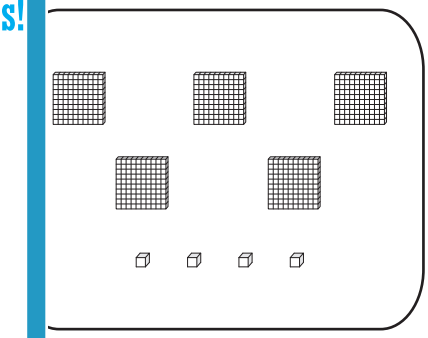

5.04

3)

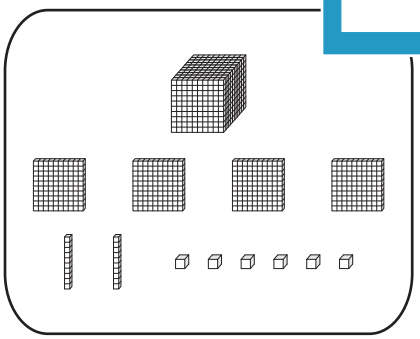

–

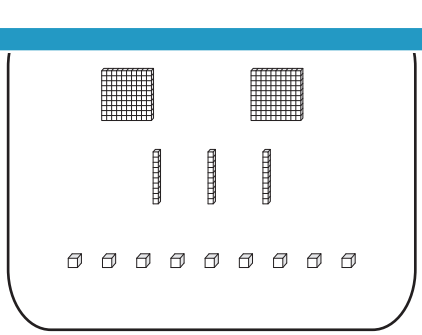

=

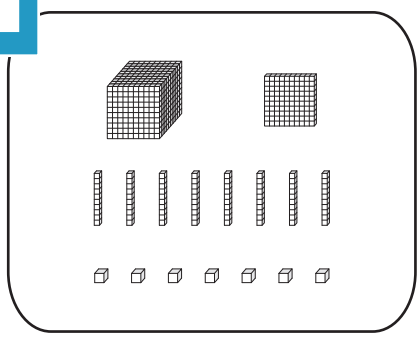

14.26 – 2.39 = 11.87

PREVIEW

Gain complete access to the largest collection of worksheets in all subjects!

Members, please log in to download this worksheet.

Not a member? Please sign up to gain complete access.

www.mathworksheets4kids.com