Name : _____

Subtraction Sentence - Tenths

Regrouping: S2

Tens	Ones	Tenths

1) _____ – _____ = _____

2) _____ – _____ = _____

3) _____ – _____ = _____

4) _____ – _____ = _____

PREVIEW

Gain complete access to the largest collection of worksheets in all subjects!

Members, please log in to download this worksheet.

Not a member? Please sign up to gain complete access.

www.mathworksheets4kids.com

Name : _____

Answer key

Subtraction Sentence - Tenths

Regrouping: S2

Tens	Ones	Tenths
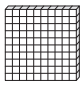	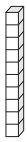	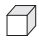

1) 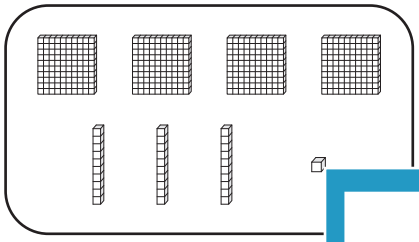 – 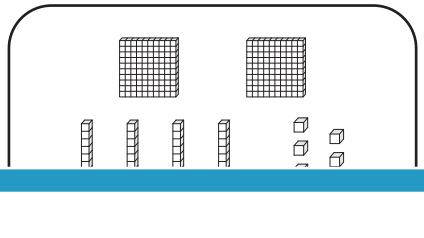 = 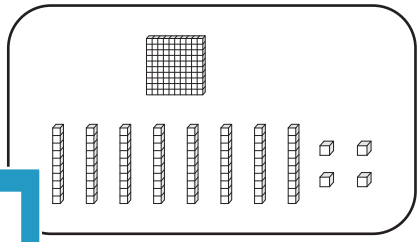

43.1 18.4

2) 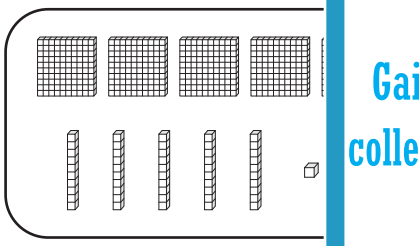 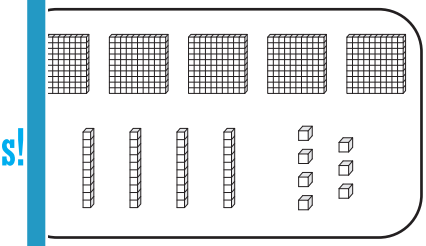

55.2 54.7

3) 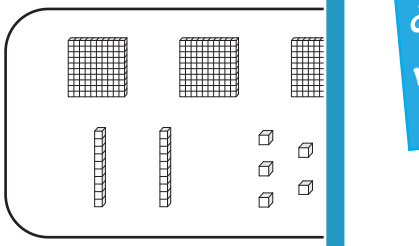 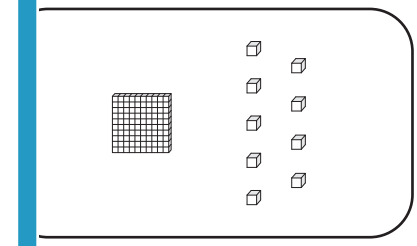

32.5 10.9

4) 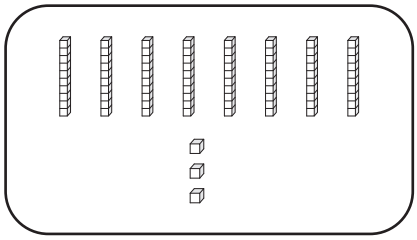 – 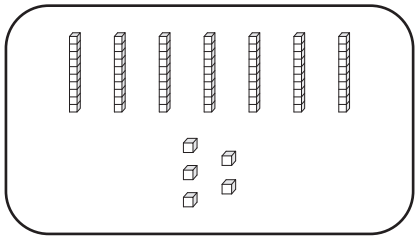 = 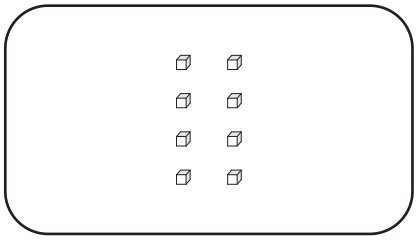

8.3 – 7.5 = 0.8

PREVIEW

Gain complete access to the largest collection of worksheets in all subjects!

Members, please log in to download this worksheet.

Not a member? Please sign up to gain complete access.

www.mathworksheets4kids.com