Name : _____

Subtraction Sentence - Thousandths

Regrouping: S1

Ones	Tenths	Hundredths	Thousandths
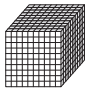	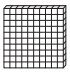	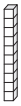	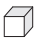

1)

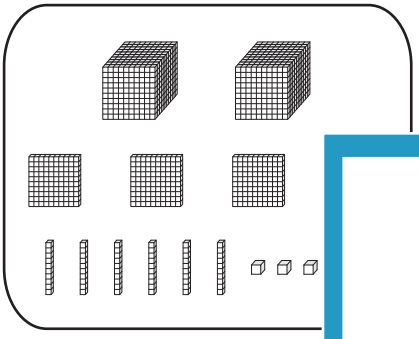

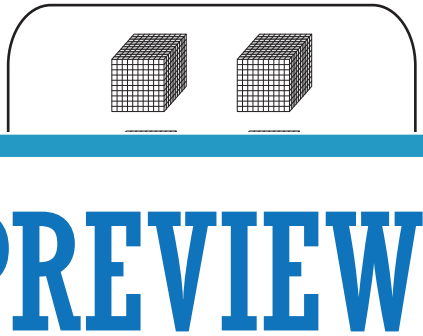

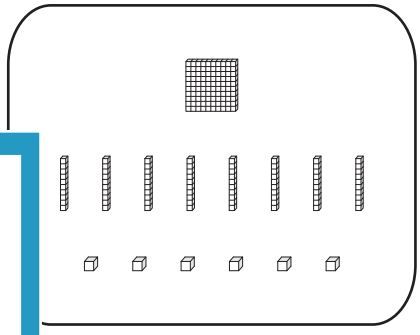

_____ _____

2)

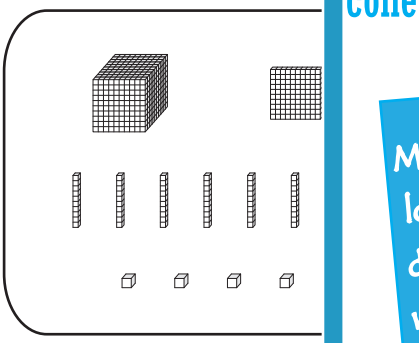

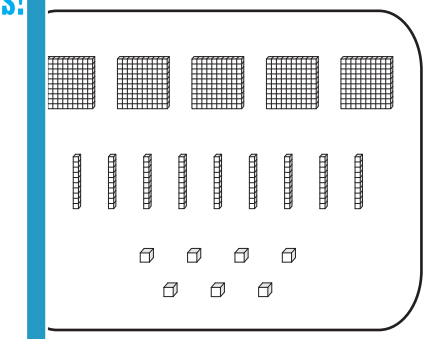

_____ _____

3)

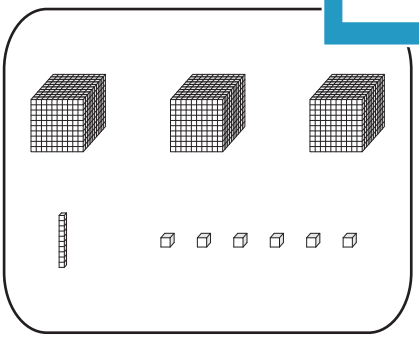

–

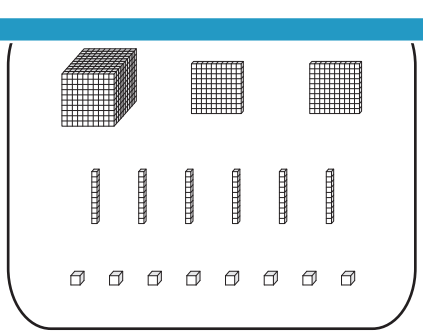

=

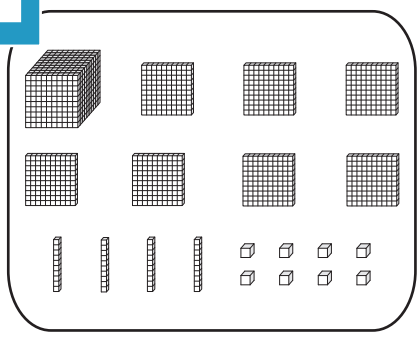

_____ – _____ = _____

PREVIEW

Gain complete access to the largest collection of worksheets in all subjects!

Members, please log in to download this worksheet.

Not a member? Please sign up to gain complete access.

www.mathworksheets4kids.com