Name : _____

Subtraction Sentence - Thousandths

Regrouping: S4

Ones	Tenths	Hundredths	Thousandths
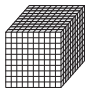	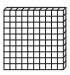	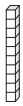	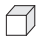

1)

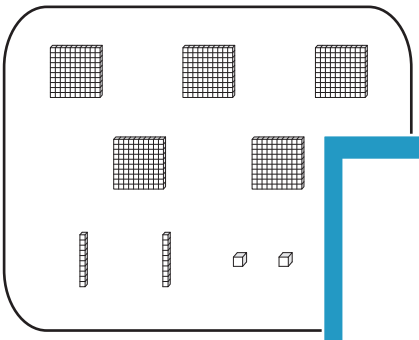

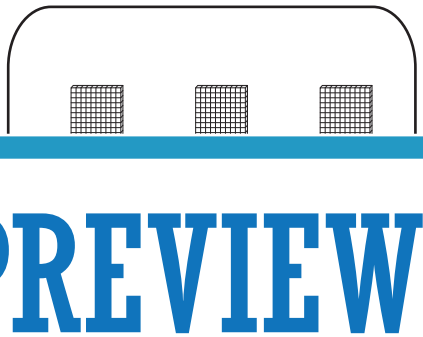

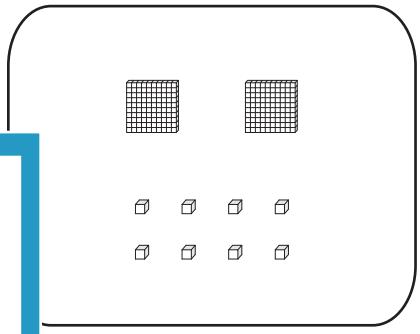

_____ _____

2)

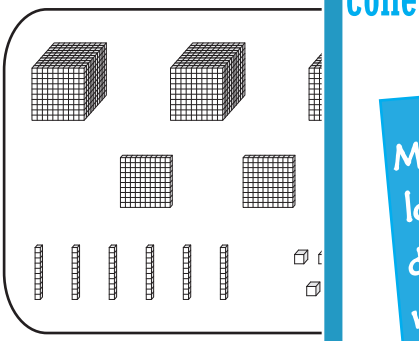

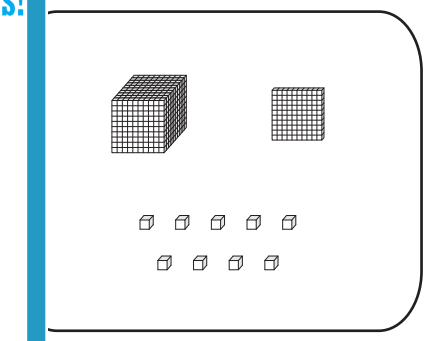

_____ _____

3)

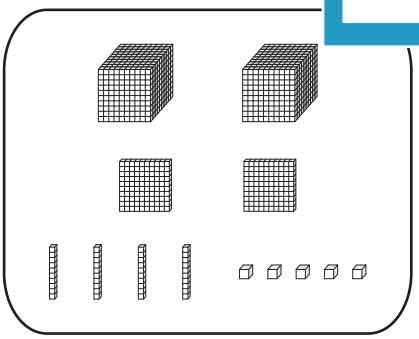

–

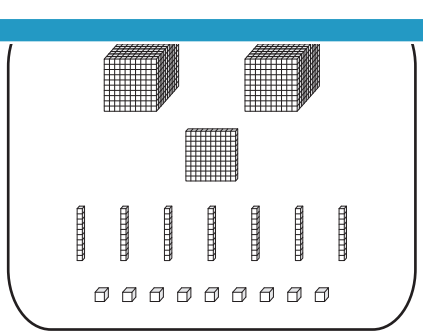

=

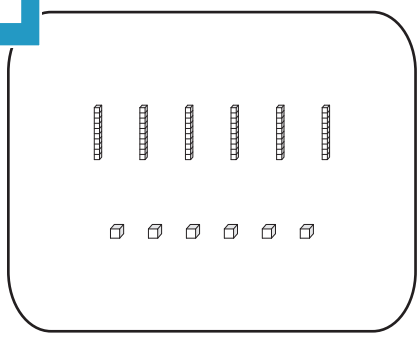

_____ – _____ = _____

PREVIEW

Gain complete access to the largest collection of worksheets in all subjects!

Members, please log in to download this worksheet.

Not a member? Please sign up to gain complete access.

www.mathworksheets4kids.com

Name : _____

Answer key

Subtraction Sentence - Thousandths

Regrouping: S4

Ones	Tenths	Hundredths	Thousandths
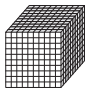	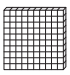	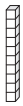	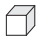

1)

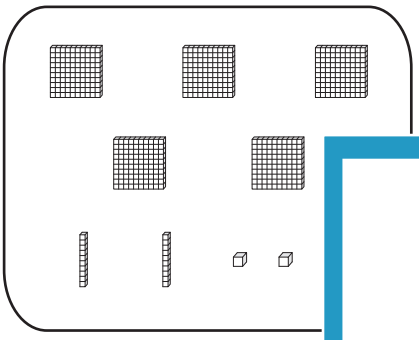

0.523

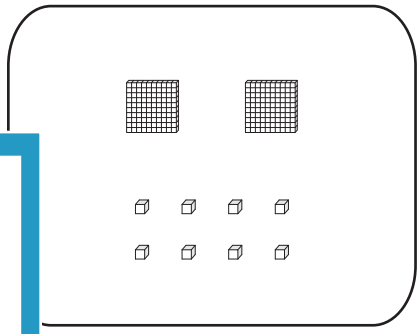

0.208

2)

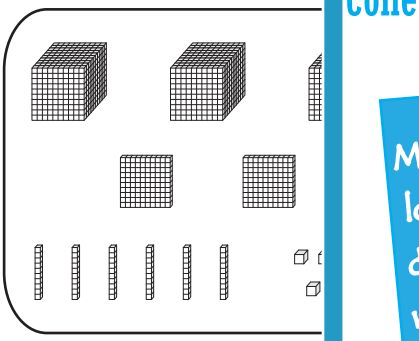

3.267

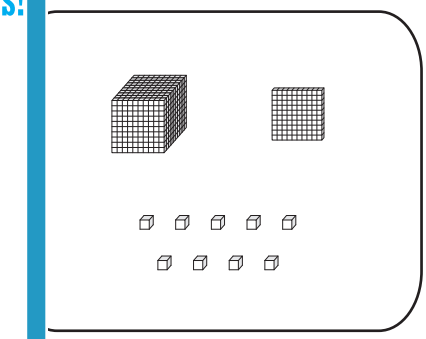

1.109

3)

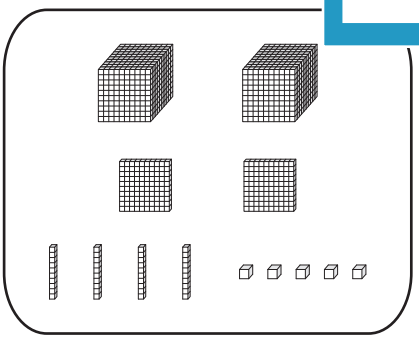

2.245 –

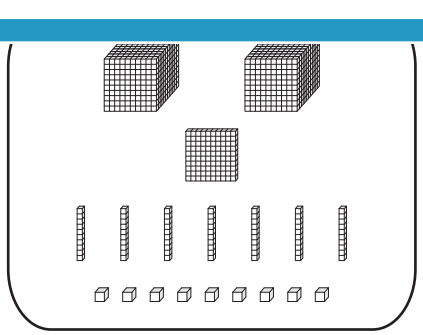

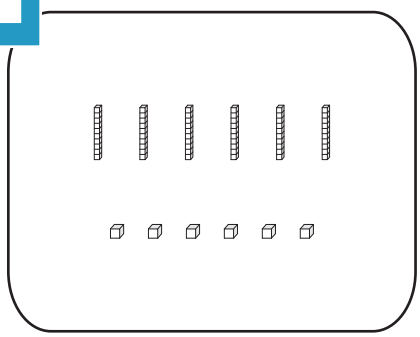

2.179 =

0.066

PREVIEW

Gain complete access to the largest collection of worksheets in all subjects!

Members, please log in to download this worksheet.

Not a member? Please sign up to gain complete access.

www.mathworksheets4kids.com