Name : _____

Division Models

Sheet 1

1)

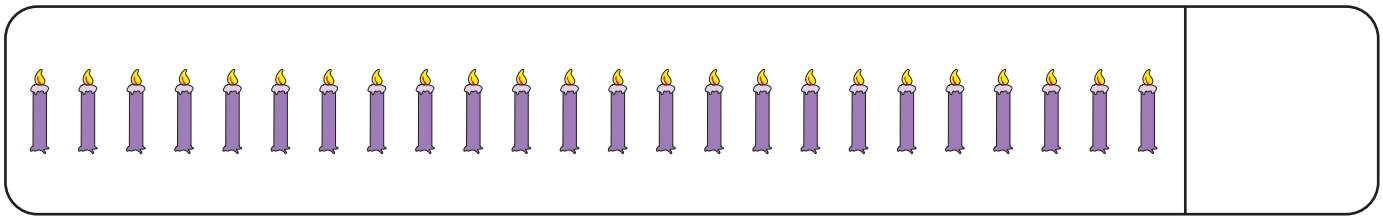

How many groups of 8?

2)

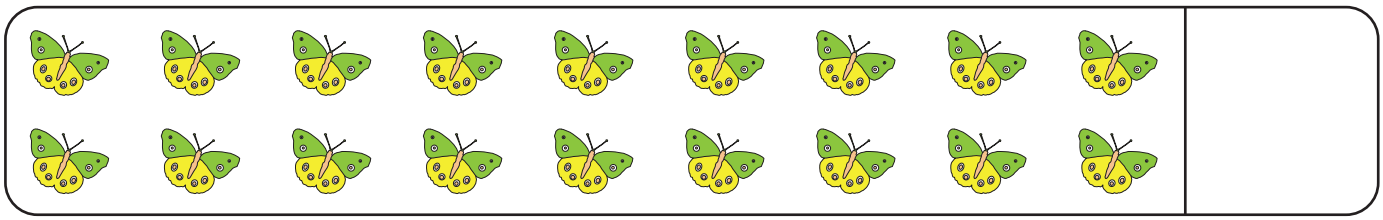

How many groups of 2?

3)

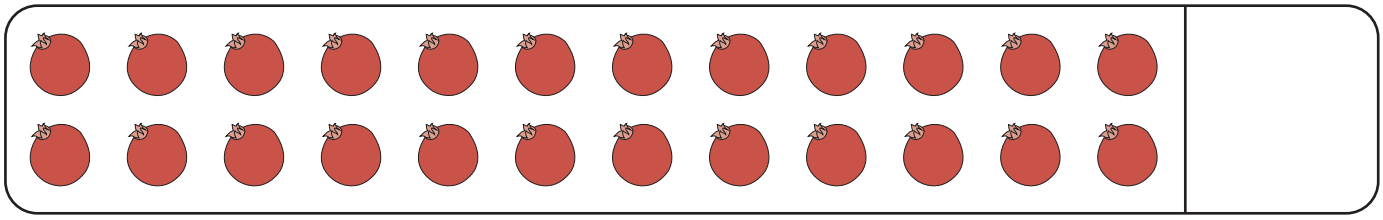

How many groups of 6?

4)

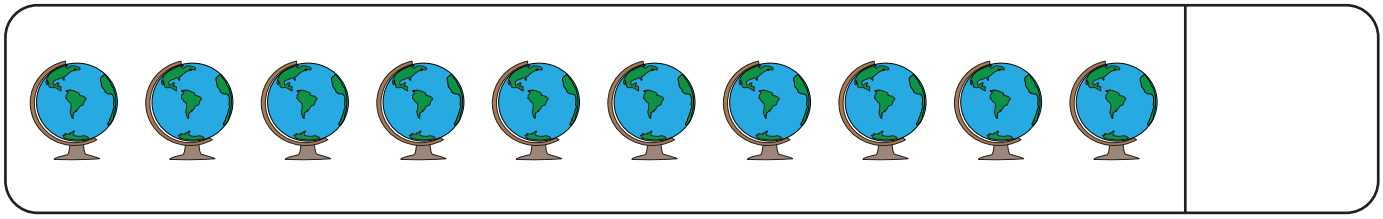

How many groups of 5?

5)

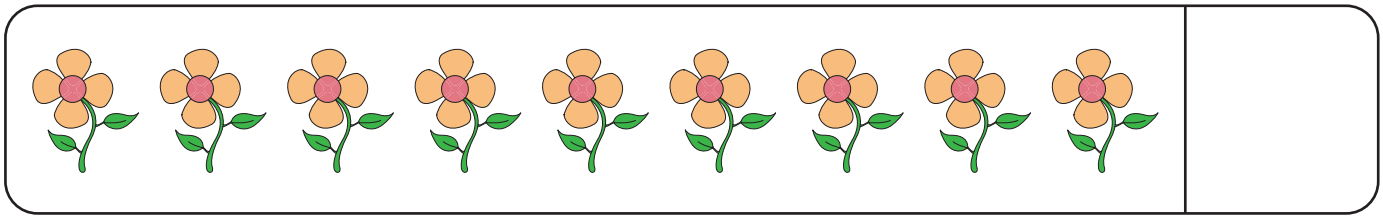

How many groups of 3?

6)

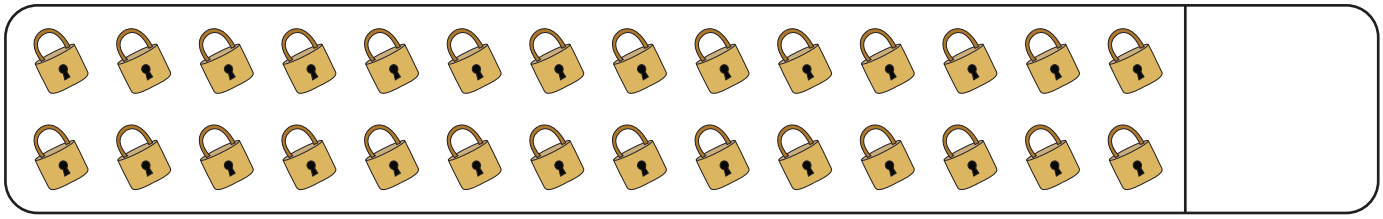

How many groups of 7?

Name : _____

Answer key

Division Models

Sheet 1

1)

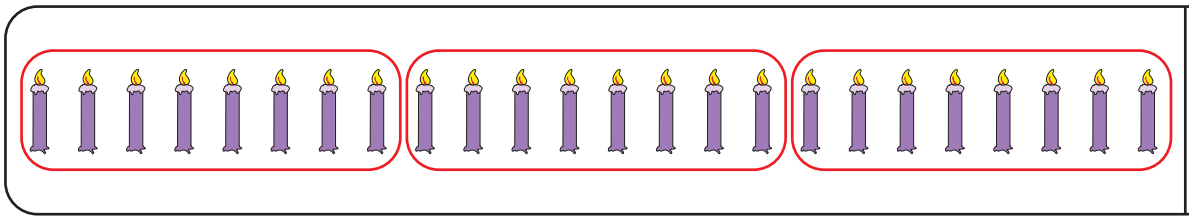

How many groups of 8?

3

2)

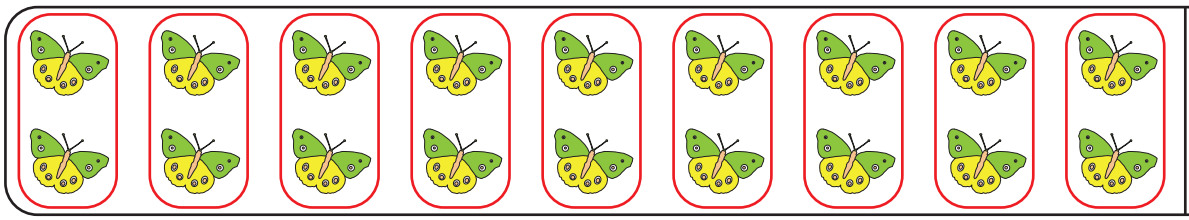

How many groups of 2?

9

3)

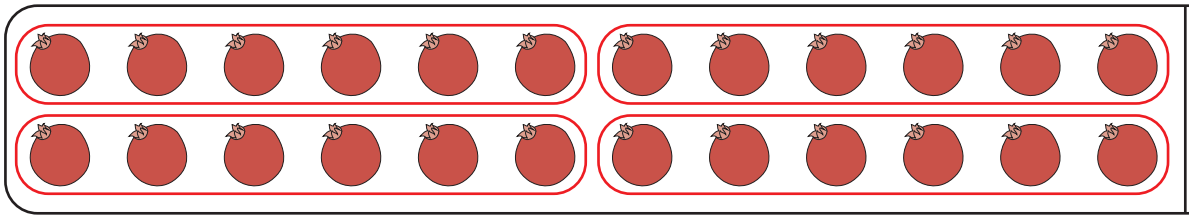

How many groups of 6?

4

4)

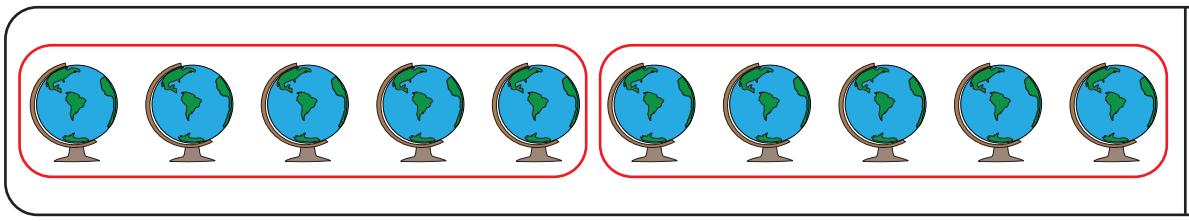

How many groups of 5?

2

5)

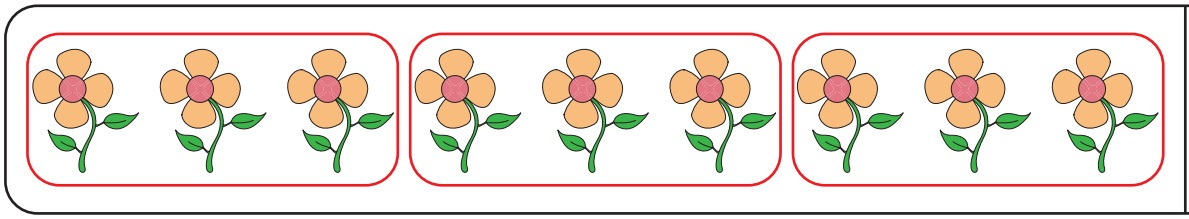

How many groups of 3?

3

6)

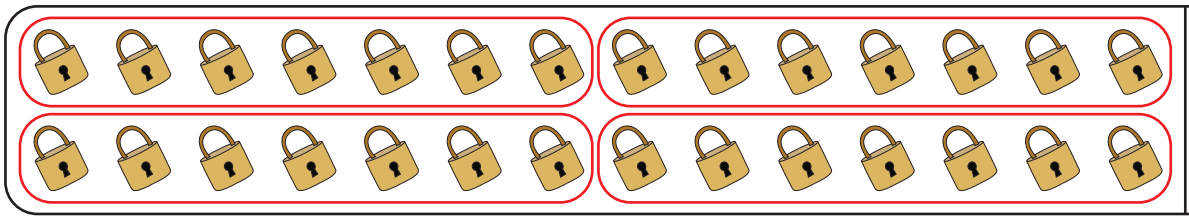

How many groups of 7?

4