Name : _____

Identifying Mixed Number

Sheet 1

Express the shaded portion in each model as a mixed number.

1)

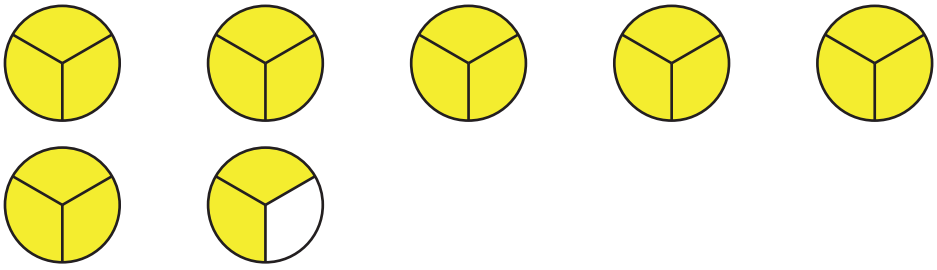

2)

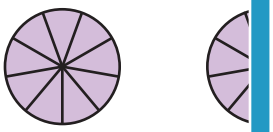

3)

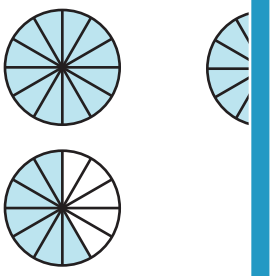

4)

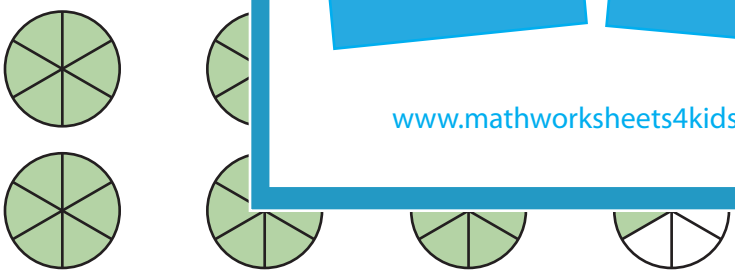

5)

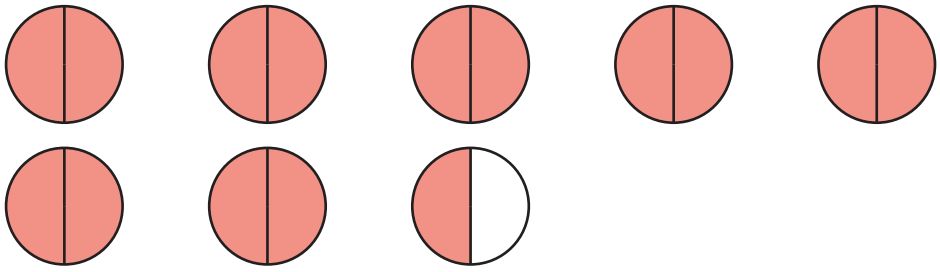

PREVIEW

Gain complete access to the largest collection of worksheets in all subjects!

Members, please log in to download this worksheet.

Not a member? Please sign up to gain complete access.

www.mathworksheets4kids.com

Name : _____

Answer Key

Identifying Mixed Number

Sheet 1

Express the shaded portion in each model as a mixed number.

1) 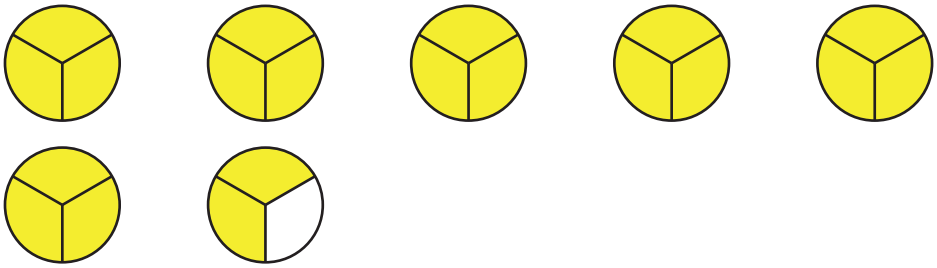

$6\frac{2}{3}$

2) 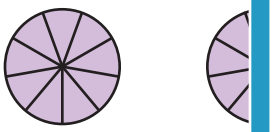

$4\frac{4}{9}$

3) 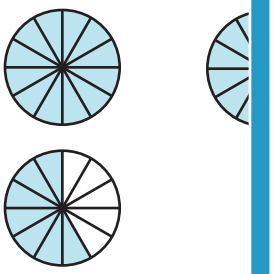

$5\frac{7}{12}$

4) 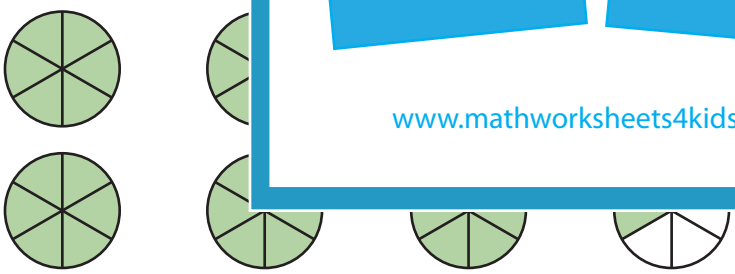

$8\frac{3}{6}$

5) 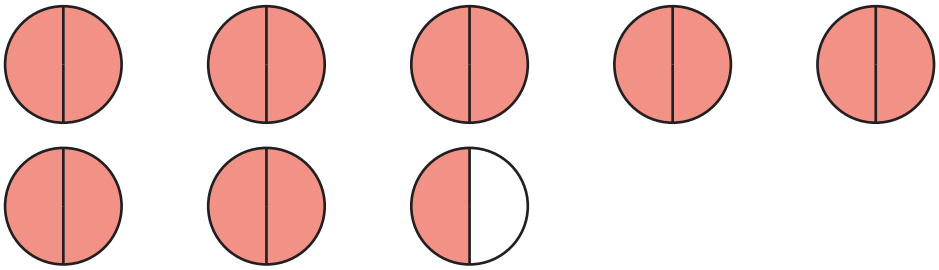

$7\frac{1}{2}$

PREVIEW

Gain complete access to the largest collection of worksheets in all subjects!

Members, please log in to download this worksheet.

Not a member? Please sign up to gain complete access.

www.mathworksheets4kids.com