Name : _____

Equivalent Fractions on a Number Line

Sheet 3

A) Check the number line that represents the fraction equivalent to the fraction indicated on the first number line.

1)

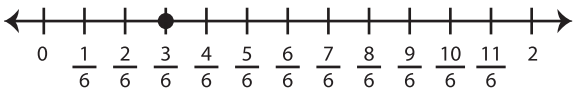

a)

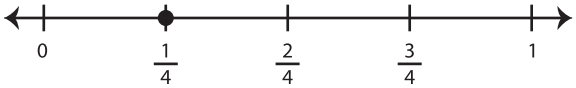

b)

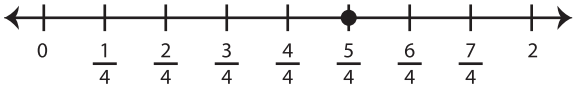

c)

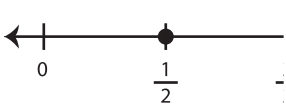

2)

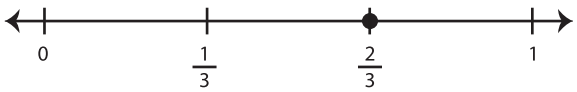

a)

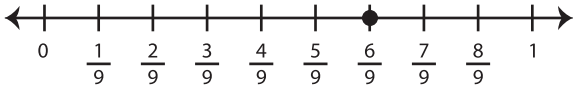

b)

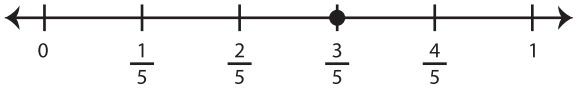

c)

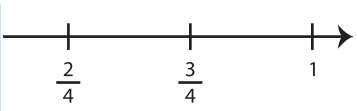

3)

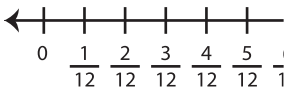

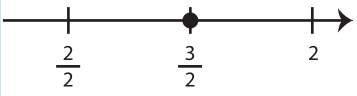

a)

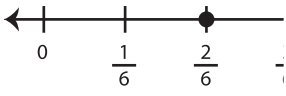

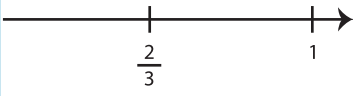

b)

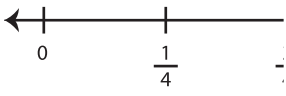

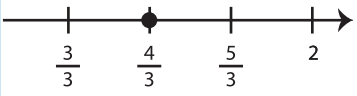

c)

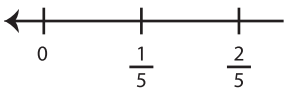

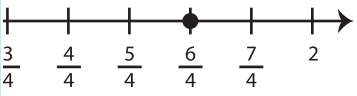

B) Identify the fractio eck the number line that represents the ne.

1)

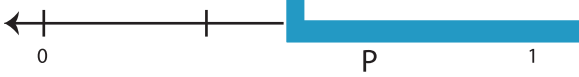

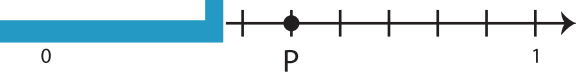

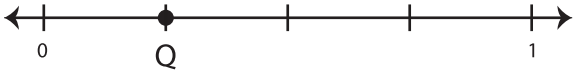

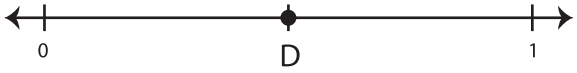

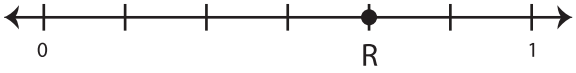

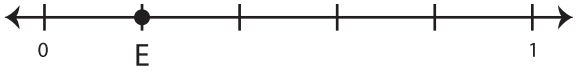

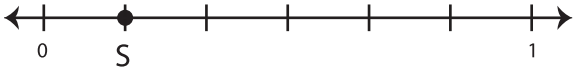

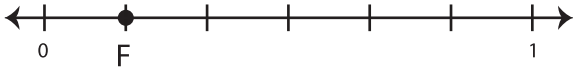

Q R S

D E F

PREVIEW

Gain complete access to the largest collection of worksheets in all subjects!

Members, please log in to download this worksheet.

Not a member? Please sign up to gain complete access.

www.mathworksheets4kids.com