Name : _____

Count and Compare

Sheet 1

Count the objects in each set. Compare using >, <, or =.

1 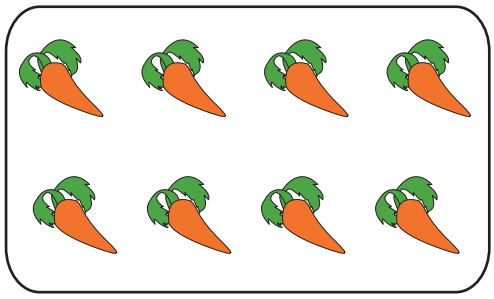 ☐ 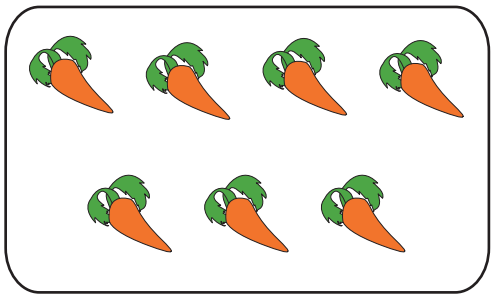

2 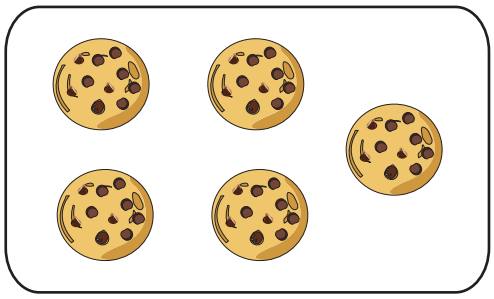 ☐ 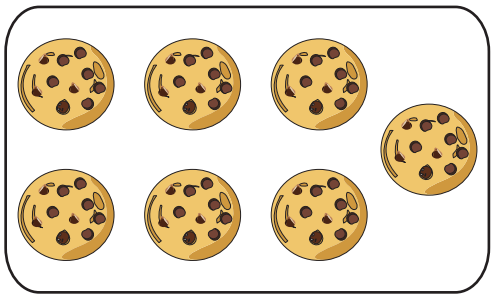

3 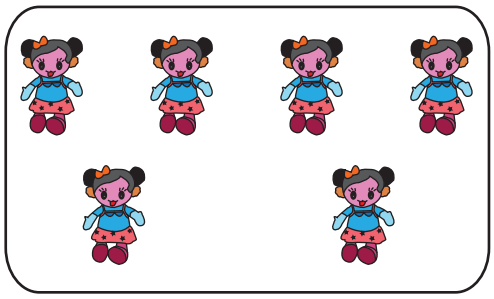 ☐ 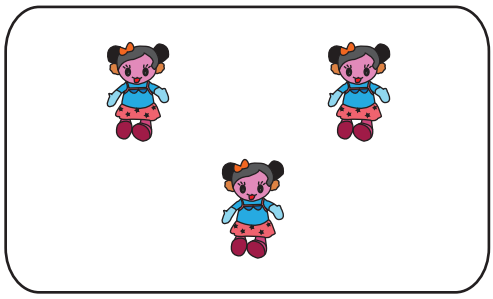

4 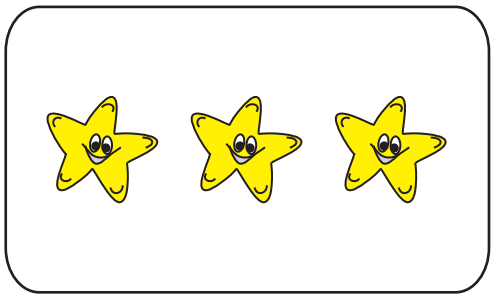 ☐ 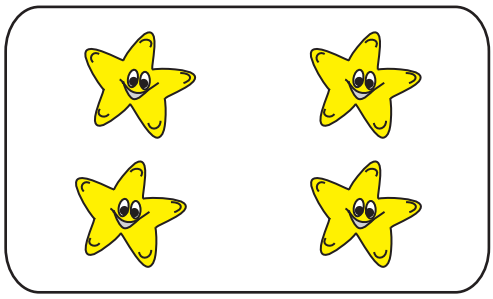

5 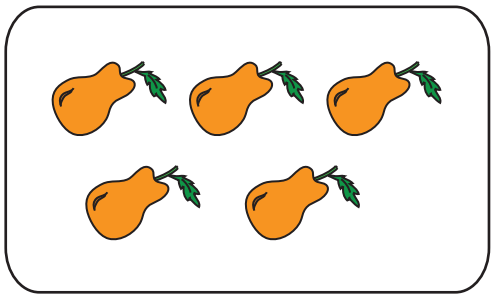 ☐ 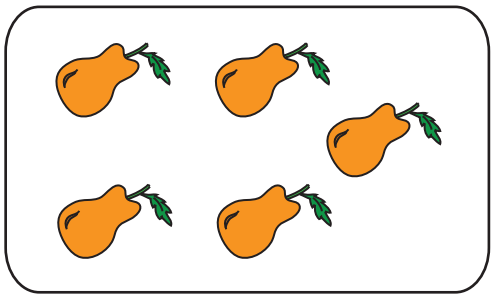

Name : _____

Answer Key

Count and Compare

Sheet 1

Count the objects in each set. Compare using >, <, or =.

1 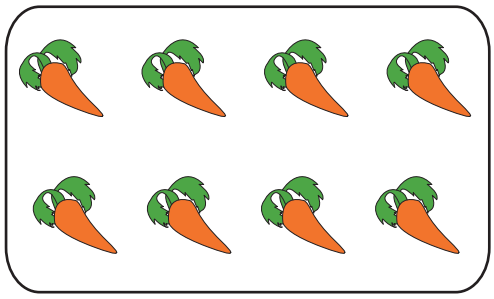 > 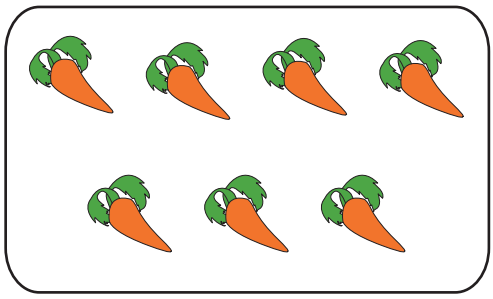

2 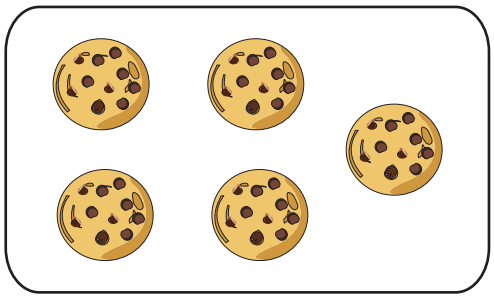 < 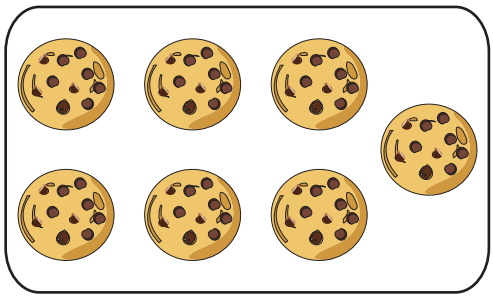

3 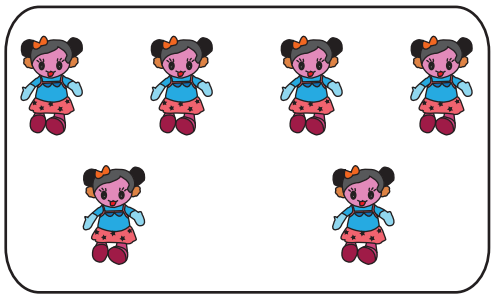 > 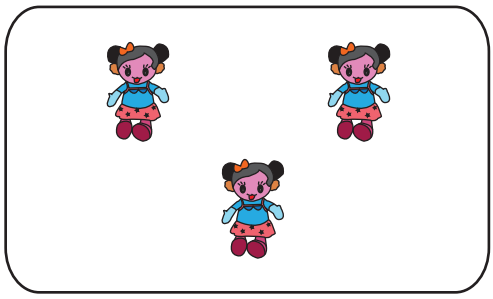

4 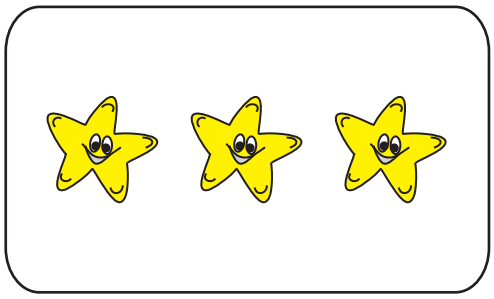 < 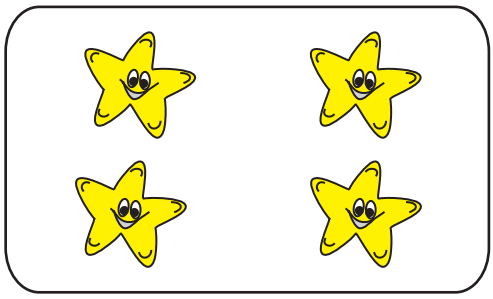

5 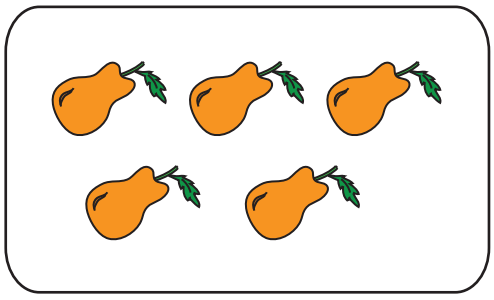 = 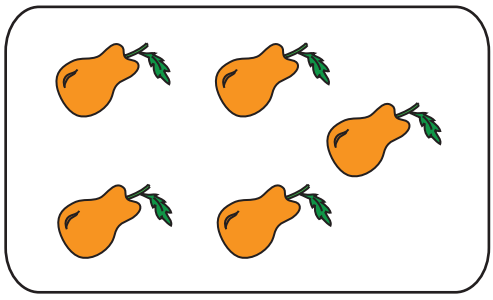