Name : _____

Count and Compare

Sheet 4

Count the objects in each set. Compare using >, <, or =.

1 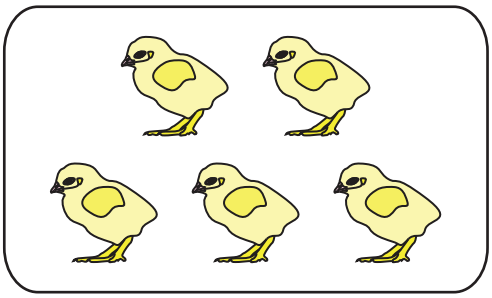 ☐ 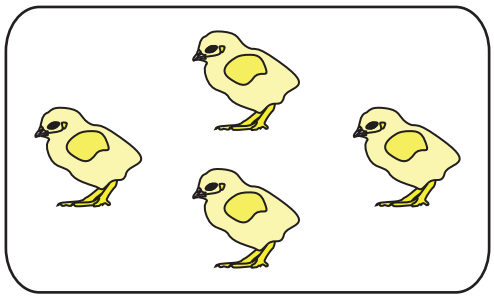

2 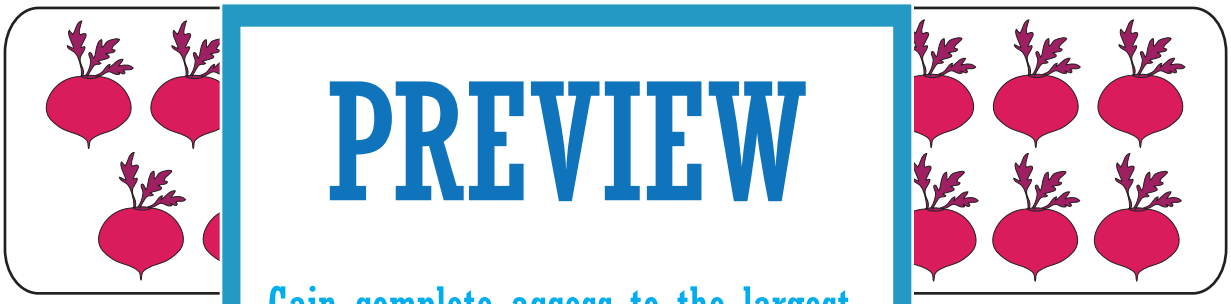

3 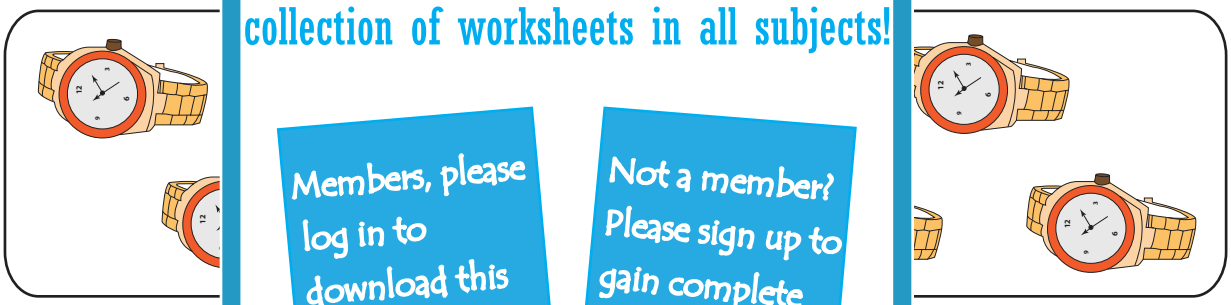

4 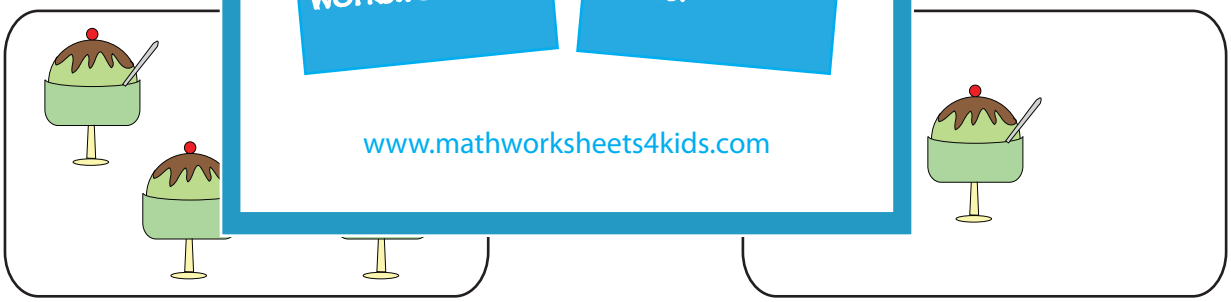

5 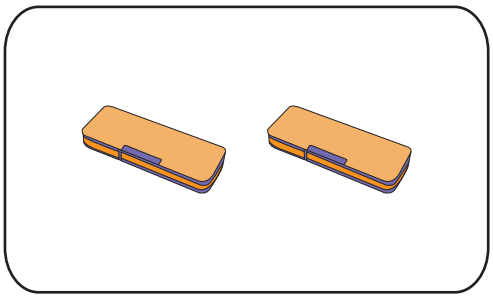 ☐ 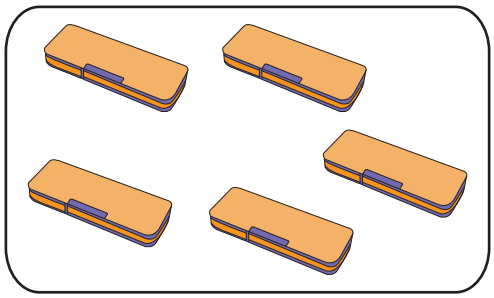

PREVIEW

Gain complete access to the largest collection of worksheets in all subjects!

Members, please log in to download this worksheet.

Not a member? Please sign up to gain complete access.

www.mathworksheets4kids.com

Name : _____

Answer Key

Count and Compare

Sheet 4

Count the objects in each set. Compare using >, <, or =.

1 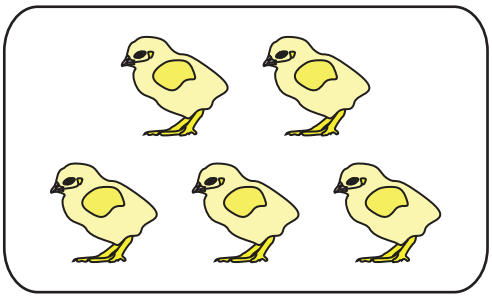 > 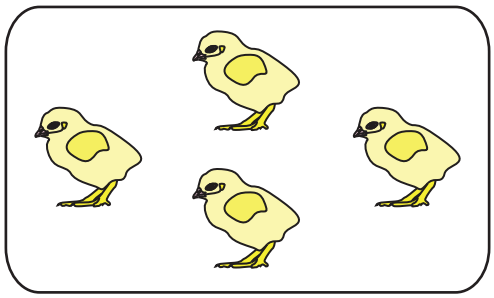

2 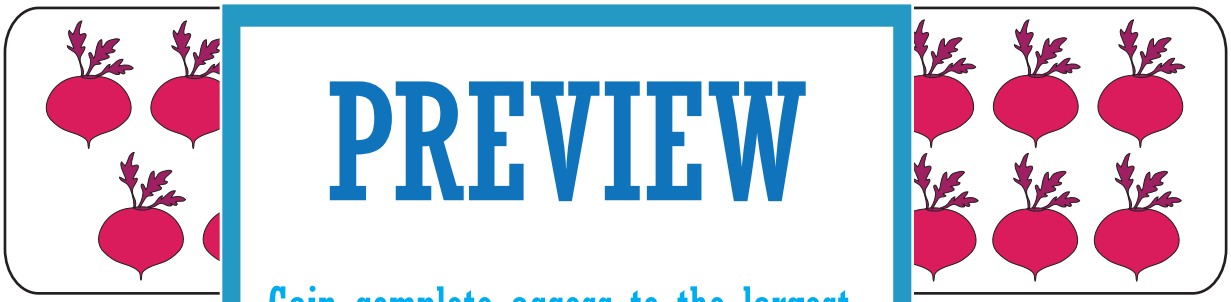

3 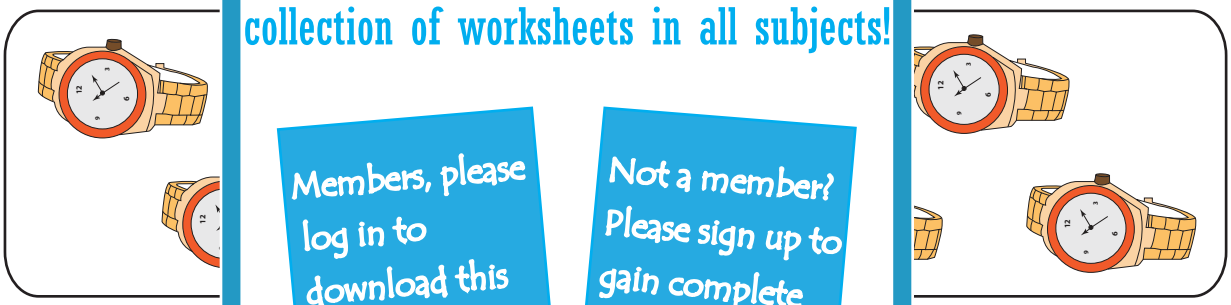

4 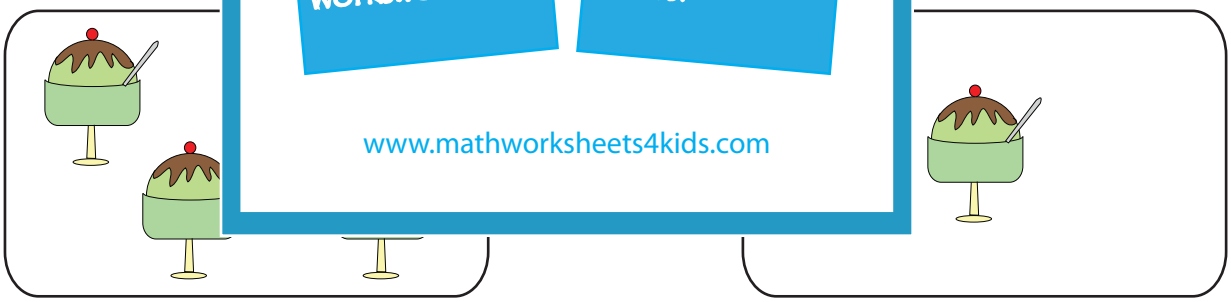

5 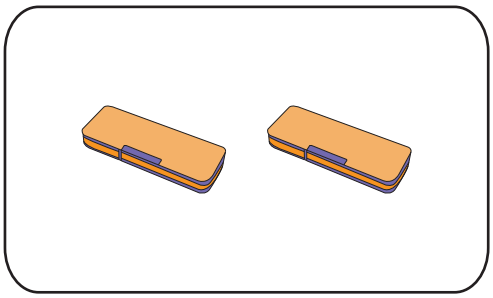 < 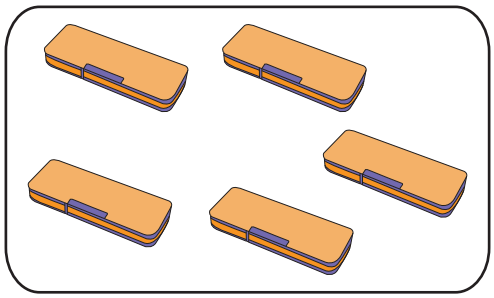

PREVIEW

Gain complete access to the largest collection of worksheets in all subjects!

Members, please log in to download this worksheet.

Not a member? Please sign up to gain complete access.

www.mathworksheets4kids.com