Name : _____

Adding & Subtracting Temperatures

Sheet 2

Find the new reading if the temperature

1)

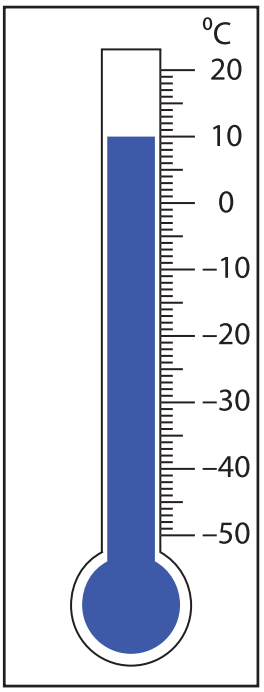

falls by 55 °C.

2)

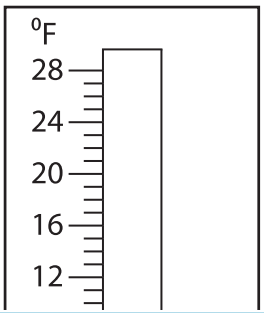

rises by 7 °F.

3)

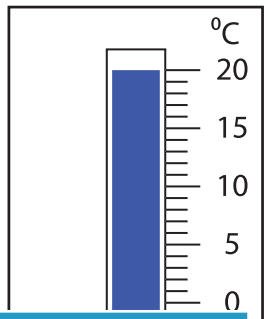

falls by 5 °C.

4)

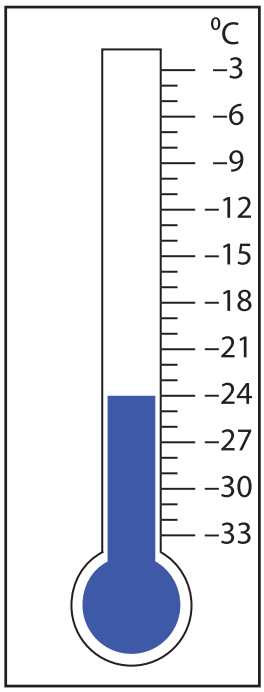

rises by 12 °C.

5)

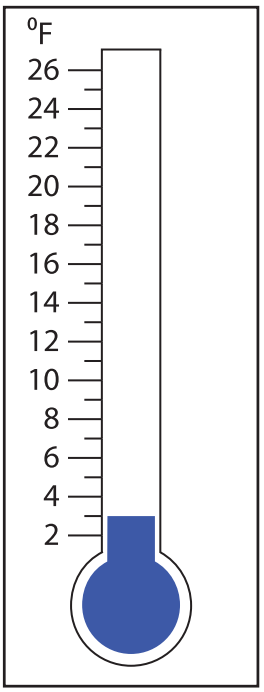

rises by 23 °F.

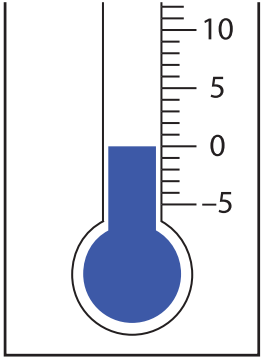

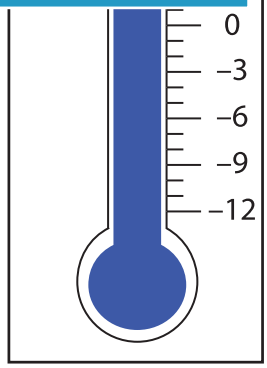

8)

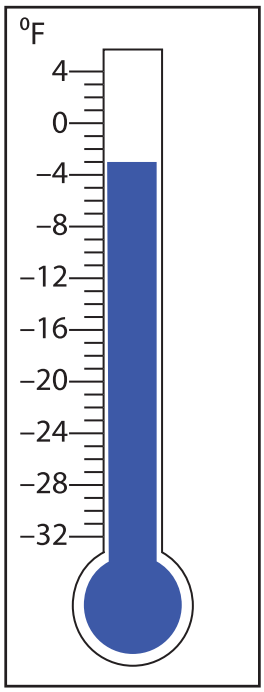

falls by 24 °F.

PREVIEW

Gain complete access to the largest collection of worksheets in all subjects!

Members, please log in to download this worksheet.

Not a member? Please sign up to gain complete access.

www.mathworksheets4kids.com