Name : _____ Score : _____

Comparing temperatures - Thermometer

Sheet 2

Compare each pair of thermometers and choose the correct answer.

1)

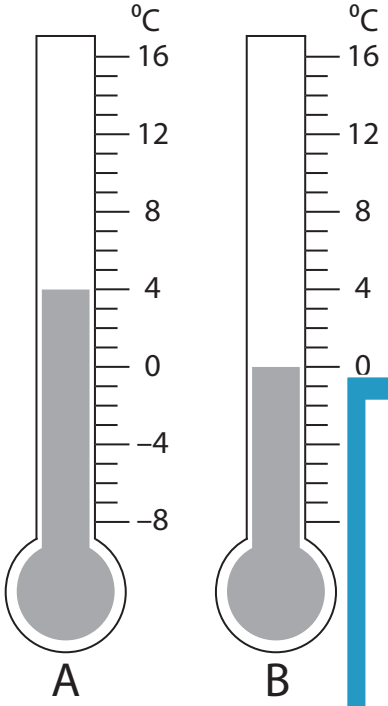

☐ B reads a lower temperature th

☐ A reads a lower temperature th

2)

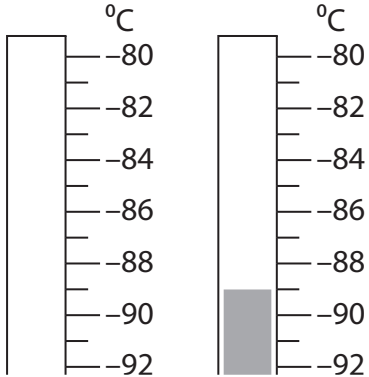

3)

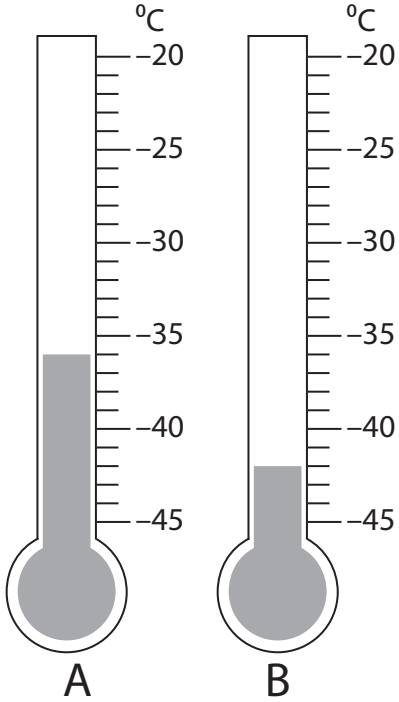

☐ B reads a higher temperature than A

☐ A reads a higher temperature than B

PREVIEW

Gain complete access to the largest collection of worksheets in all subjects!

Members, please log in to download this worksheet.

Not a member? Please sign up to gain complete access.

www.mathworksheets4kids.com

4)

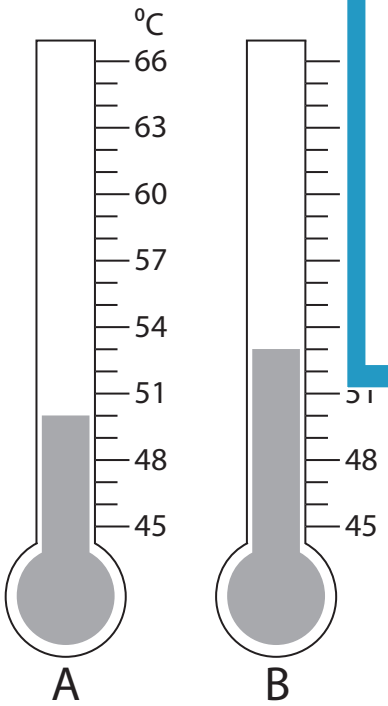

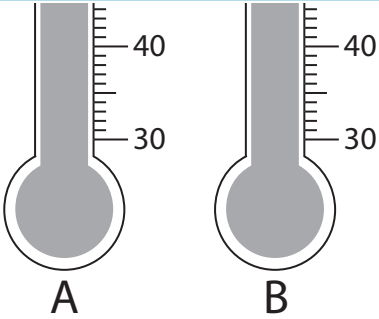

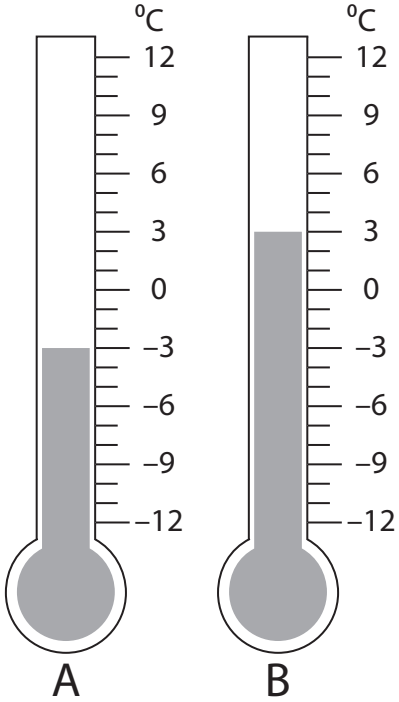

☐ B reads a lower temperature than A

☐ A reads a lower temperature than B

☐ A reads a higher temperature than B

☐ B reads a higher temperature than A

☐ A reads a lower temperature than B

☐ A reads a higher temperature than B

Name : _____ Score : _____

Answer key

Comparing temperatures - Thermometer

Sheet 2

Compare each pair of thermometers and choose the correct answer.

1)

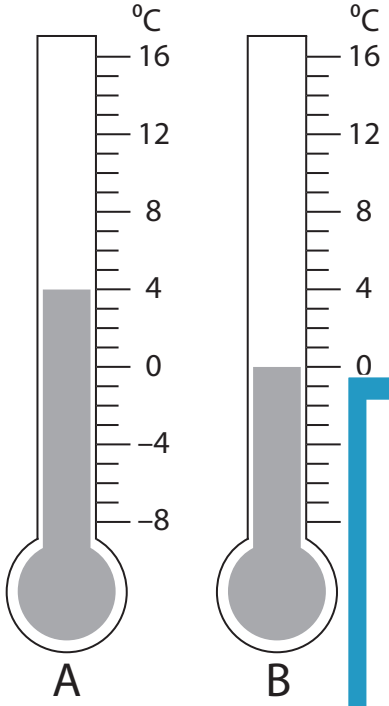

- [x] B reads a lower temperature th
- [ ] A reads a lower temperature th

2)

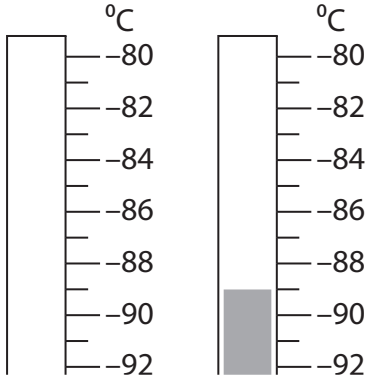

3)

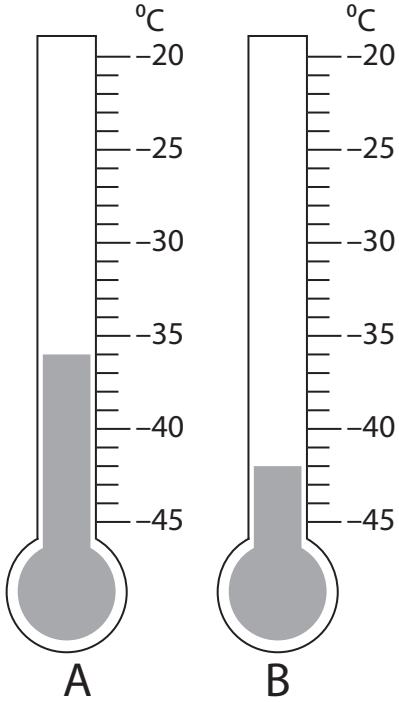

- [ ] B reads a higher temperature than A
- [x] A reads a higher temperature than B

PREVIEW

Gain complete access to the largest collection of worksheets in all subjects!

Members, please log in to download this worksheet.

Not a member? Please sign up to gain complete access.

www.mathworksheets4kids.com

4)

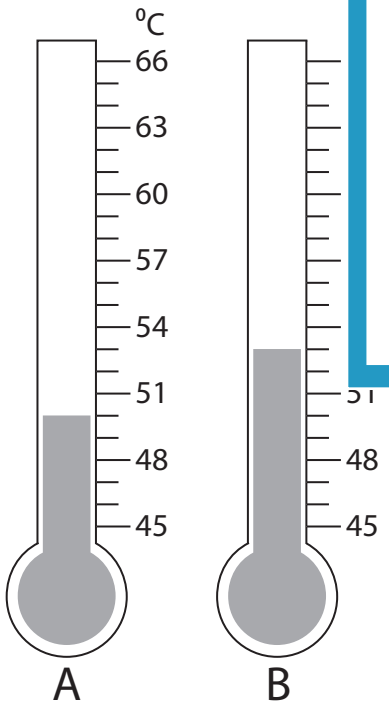

- [ ] B reads a lower temperature than A
- [x] A reads a lower temperature than B

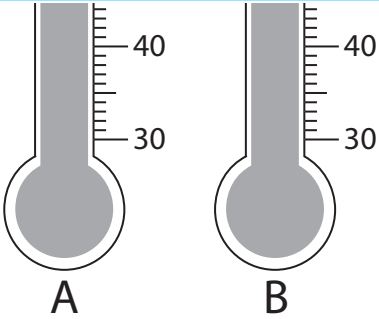

- [ ] A reads a higher temperature than B
- [x] B reads a higher temperature than A

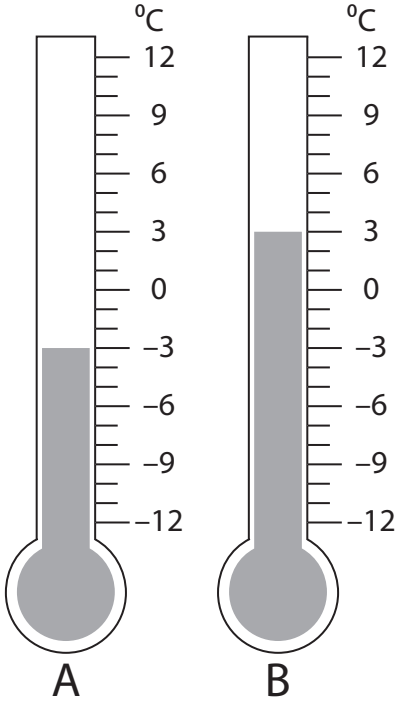

- [x] A reads a lower temperature than B
- [ ] A reads a higher temperature than B