Name : _____

Counting

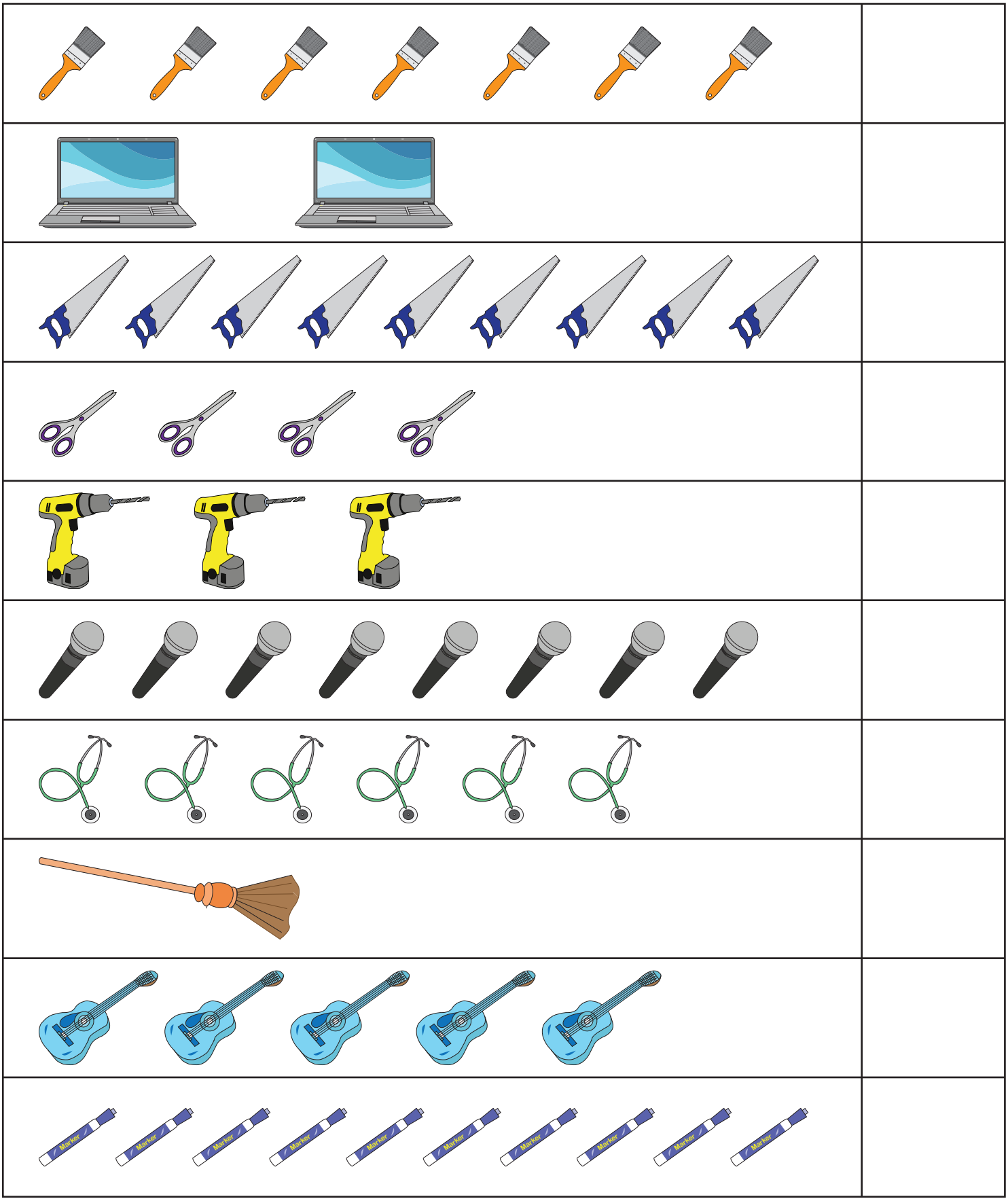

Count the objects. Write your answer in the box.

Name : _____

Answer key

Counting

Count the objects. Write your answer in the box.

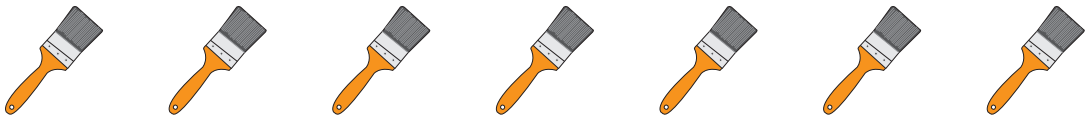	7
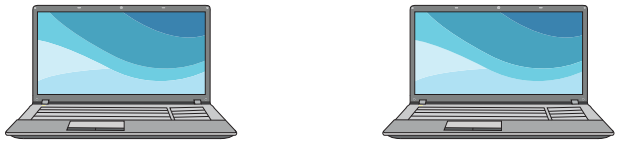	2
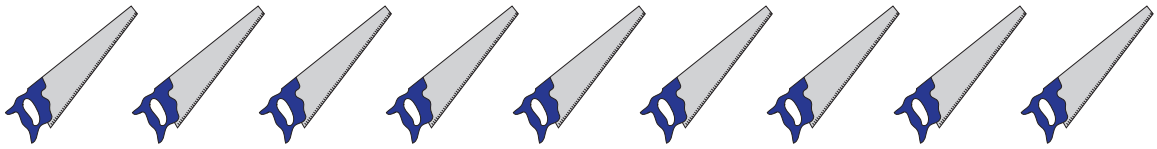	9
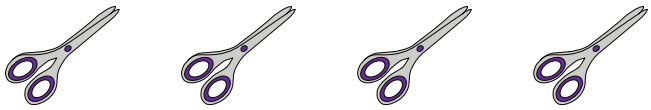	4
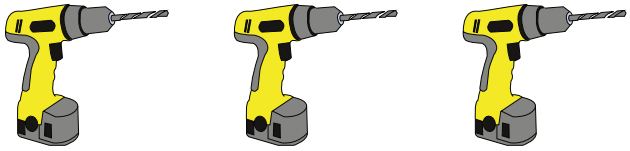	3
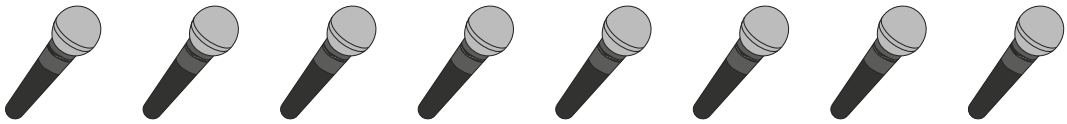	8
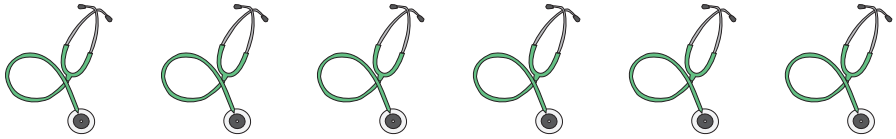	6
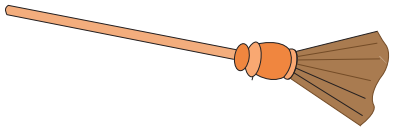	1
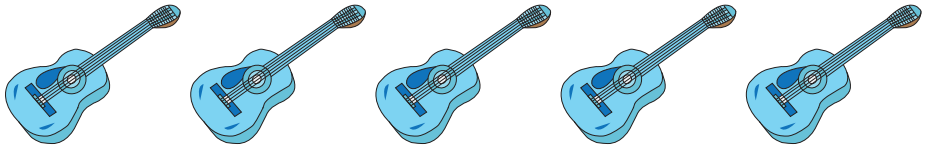	5
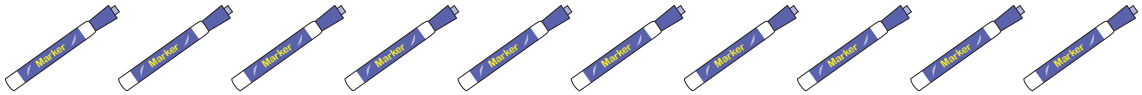	10