Name : _____

Easy: S3

Line Graph - Amy's Savings

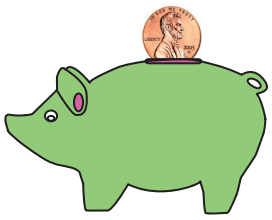

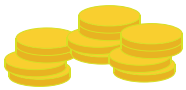

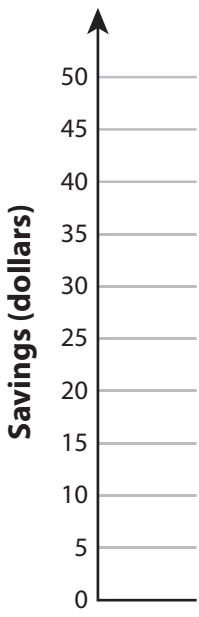

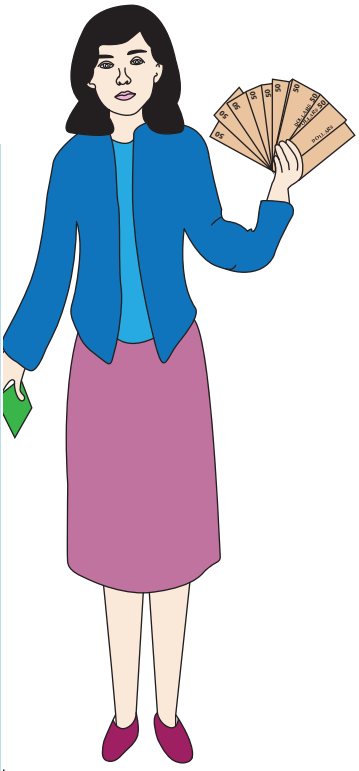

Amy saves from her weekly wages (in dollars). She tracked how much she had saved every week on a graph. Read the graph and answer the questions.

PREVIEW

Gain complete access to the largest collection of worksheets in all subjects!

Members, please log in to download this worksheet.

Not a member? Please sign up to gain complete access.

www.mathworksheets4kids.com

1) How much less m _____

2) How much more money did she save in week 3 than in week 5? _____

3) Which week had the highest savings? _____

4) How much money did she save in week 3 and week 4 altogether? _____

5) Which week did she save 20 dollars? _____

Name : _____

Answer Key

Easy: S3

Line Graph - Amy's Savings

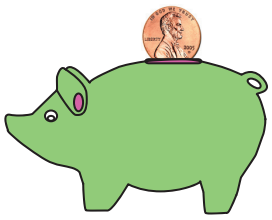

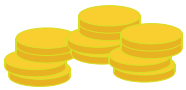

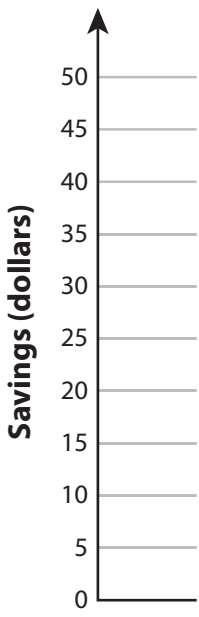

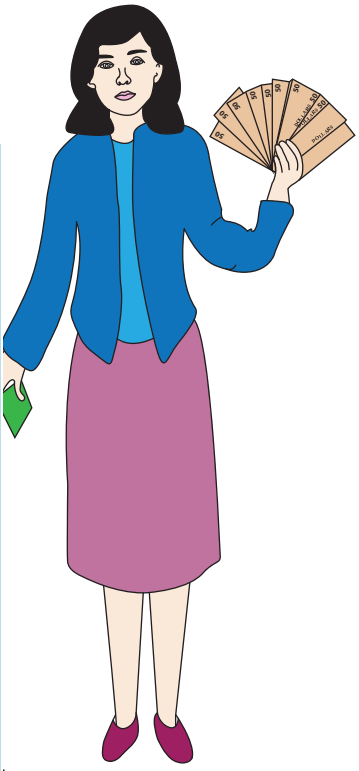

Amy saves from her weekly wages (in dollars). She tracked how much she had saved every week on a graph. Read the graph and answer the questions.

PREVIEW

Gain complete access to the largest collection of worksheets in all subjects!

Members, please log in to download this worksheet.

Not a member? Please sign up to gain complete access.

www.mathworksheets4kids.com

1) How much less m _____ $10

2) How much more money did she save in week 3 than in week 5? _____ $20

3) Which week had the highest savings? _____ Week 3

4) How much money did she save in week 3 and week 4 altogether? _____ $70

5) Which week did she save 20 dollars? _____ Week 5